**Managerial Decision Modeling with Spreadsheets 3rd Edition Balakrishnan Test Bank**
Full Download: http://testbanklive.com/download/managerial-decision-modeling-with-spreadsheets-3rd-edition-balakrishnan-test-b

***Managerial Decision Modeling w/ Spreadsheets*, 3e (Balakrishnan/Render/Stair)**

# Chapter 2 Linear Programming Models: Graphical and Computer Methods

## 2.1 Chapter Questions

1) Consider the following linear programming model:
Max $X_1^2 + X_2 + 3X_3$
Subject to:
$X_1 + X_2 \leq 3$
$X_1 + X_2 \leq 1$
$X_1, X_2 \geq 0$
This problem violates which of the following assumptions?
A) certainty
B) proportionality
C) divisibility
D) linearity
E) integrality
Answer: D
Page Ref: 22
Topic: Developing a Linear Programming Model
Difficulty: Easy

2) Consider the following linear programming model:
Min $2X_1 + 3X_2$
Subject to:
$X_1 + 2X_2 \leq 1$
$X_2 \leq 1$
$X_1 \geq 0, X_2 \leq 0$
This problem violates which of the following assumptions?
A) additivity
B) divisibility
C) non-negativity
D) proportionality
E) linearity
Answer: C
Page Ref: 21
Topic: Developing a Linear Programming Model
Difficulty: Easy


Copyright (c) 2013 Pearson Education, Inc. publishing as Prentice Hall

**Full download all chapters instantly please go to Solutions Manual, Test Bank site: testbanklive.com**

3) A redundant constraint is eliminated from a linear programming model. What effect will this have on the optimal solution?
A) feasible region will decrease in size
B) feasible region will increase in size
C) a decrease in objective function value
D) an increase in objective function value
E) no change
Answer: E
Page Ref: 36
Topic: Special Situations in Solving Linear Programming Problems
Difficulty: Moderate

4) Consider the following linear programming model:
Max $2X_1 + 3X_2$
Subject to:
$X_1 \leq 2$
$X_2 \leq 3$
$X_1 \leq 1$
$X_1, X_2 \geq 0$
This linear programming model has:
A) alternate optimal solutions
B) unbounded solution
C) redundant constraint
D) infeasible solution
E) non-negative solution
Answer: C
Page Ref: 36
Topic: Special Situations in Solving Linear Programming Problems
Difficulty: Moderate

5) A linear programming model generates an optimal solution with fractional values. This solution satisfies which basic linear programming assumption?
A) certainty
B) divisibility
C) proportionality
D) linearity
E) non-negativity
Answer: B
Page Ref: 22
Topic: Developing a Linear Programming Model
Difficulty: Moderate


Copyright (c) 2013 Pearson Education, Inc. publishing as Prentice Hall

6) Consider the following linear programming model:

Max $X_1 + X_2$

Subject to:

$X_1 + X_2 \leq 2$

$X_1 \geq 1$

$X_2 \geq 3$

$X_1, X_2 \geq 0$

This linear programming model has:

A) alternate optimal solution

B) unbounded solution

C) redundant constraint

D) infeasible solution

E) unique solution

Answer: D

Page Ref: 37

Topic: Special Situations in Solving Linear Programming Problems

Difficulty: Easy

7) Consider the following linear programming model

Max $2X_1 + 3X_2$

Subject to:

$X_1 + X_2 \geq 4$

$X_1 \geq 2$

$X_1, X_2 \geq 0$

This linear programming model has:

A) redundant constraints

B) infeasible solution

C) alternate optimal solution

D) unique solution

E) unbounded solution

Answer: E

Page Ref: 39

Topic: Special Situations in Solving Linear Programming Problems

Difficulty: Easy



Copyright (c) 2013 Pearson Education, Inc. publishing as Prentice Hall

8) Consider the following linear programming model

Min $2X_1 + 3X_2$

Subject to:

$X_1 + X_2 \geq 4$

$X_1 \geq 2$

$X_1, X_2 \geq 0$

This linear programming model has:

A) unique optimal solution

B) unbounded solution

C) infeasible solution

D) alternate optimal solution

E) redundant constraints

Answer: A

Page Ref: 38

Topic: Special Situations in Solving Linear Programming Problems

Difficulty: Easy



Copyright (c) 2013 Pearson Education, Inc. publishing as Prentice Hall

**Figure 1:**

| | A | B | C | D | E |
|---|---|---|---|---|---|
| 1 | | | | | |
| 2 | | $X_1$ | $X_2$ | | |
| 3 | Number to Make: | | | | OBJ. FN. VALUE: |
| 4 | | | | | |
| 5 | Unit profit: | $4 | $3 | | |
| 6 | | | | | |
| 7 | Constraints: | | | Used | Available |
| 8 | 1 | 3 | 5 | | 40 |
| 9 | 2 | 12 | 10 | | 120 |
| 10 | 3 | 1 | 0 | | 15 |

Figure 1 demonstrates an Excel spreadsheet that is used to model the following linear programming problem:

Max: $4 X_1 + 3 X_2$

Subject to:

$3 X_1 + 5 X_2 \leq 40$

$12 X_1 + 10 X_2 \leq 120$

$X_1 \geq 15$

$X_1, X_2 \geq 0$

Note: Cells B3 and C3 are the designated cells for the optimal values of $X_1$ and $X_2$, respectively, while cell E4 is the designated cell for the objective function value. Cells D8:D10 designate the left-hand side of the constraints.

9) Refer to Figure 1. What formula should be entered in cell E4 to compute total profitability?
A) =SUMPRODUCT(B5:C5,B2:C2)
B) =SUM(B3:C3)
C) =B2*B5 + C2*C5
D) =SUMPRODUCT(B5:C5,E8:E10)
E) =B3*B5 + C3*C5
Answer: E
Page Ref: 42
Topic: Setting Up and Solving Linear Programming Problems Using Excel's Solver
Difficulty: Easy

10) Refer to Figure 1. What formula should be entered in cell D9 to compute the amount of resource 2 that is consumed?
A) =B9*D9 + C9*D9
B) =SUMPRODUCT(B2:C2,B9:C9)
C) =SUM(B9:C9)
D) =SUMPRODUCT(B3:C3,B9:C9)
E) =SUMPRODUCT(B9:C9,B5:C5)
Answer: D
Page Ref: 42
Topic: Setting Up and Solving Linear Programming Problems Using Excel's Solver
Difficulty: Easy


Copyright (c) 2013 Pearson Education, Inc. publishing as Prentice Hall

11) Refer to Figure 1. Which cell(s) are the *Changing Cells* as designated by "Solver"?
A) E4
B) B2:C2
C) B3:C3
D) D8:D10
E) B5:C5
Answer: C
Page Ref: 42
Topic: Setting Up and Solving Linear Programming Problems Using Excel's Solver
Difficulty: Easy

12) Refer to Figure 1. What cell reference designates the *Target Cell* in "Solver"?
A) E4
B) B3
C) C3
D) D8:D10
E) E8:E10
Answer: A
Page Ref: 42
Topic: Setting Up and Solving Linear Programming Problems Using Excel's Solver
Difficulty: Easy

13) The constraint for a given resource is given by the following equation:

$$2X_1 + 3X_2 \leq 20$$

If $X_1 = 5$ and $X_2 = 3$, how many units of this resource are unused?
A) 20
B) 19
C) 1
D) 0
E) 17
Answer: C
Page Ref: 49
Topic: Setting Up and Solving Linear Programming Problems Using Excel's Solver
Difficulty: Easy

14) The constraint for a given resource is given by the following equation:

$$2X_1 + 3X_2 \geq 20$$

If $X_1 = 5$ and $X_2 = 4$ how many units of this resource are unused?
A) 20
B) 2
C) 22
D) 0
E) 9
Answer: B
Page Ref: 49
Topic: Setting Up and Solving Linear Programming Problems Using Excel's Solver
Difficulty: Easy


Copyright (c) 2013 Pearson Education, Inc. publishing as Prentice Hall

15) "Solver" typically generates which of the following report(s)?
A) answer report
B) sensitivity analysis report
C) limits report
D) A and B only
E) A, B, and C
Answer: E
Page Ref: 48
Topic: Setting Up and Solving Linear Programming Problems Using Excel's Solver
Difficulty: Easy

16) _____ systematically examines corner points, using algebraic steps, until an optimal solution is found.
A) The graphical approach
B) The simplex method
C) Karmarkar's method
D) Trial-and-error
E) none of the above
Answer: B
Page Ref: 52
Topic: Algebraic Solution Procedures for Linear Programming Problems
Difficulty: Moderate

17) _____ follows a path of points inside the feasible region to find an optimal solution.
A) The graphical approach
B) The simplex method
C) Karmarkar's method
D) Trial-and-error
E) none of the above
Answer: C
Page Ref: 52
Topic: Algebraic Solution Procedures for Linear Programming Problems
Difficulty: Moderate

18) If a linear programming problem has alternate optimal solutions, then the objective function value will vary according to each alternate optimal point.
Answer: FALSE
Page Ref: 38
Topic: Special Situations in Solving Linear Programming Problems
Difficulty: Moderate

19) Unbounded linear programming problems typically arise as a result of misformulation.
Answer: TRUE
Page Ref: 39
Topic: Special Situations in Solving Linear Programming Problems
Difficulty: Moderate


Copyright (c) 2013 Pearson Education, Inc. publishing as Prentice Hall

20) If an isoprofit line can be moved outward such that the objective function value can be made to reach infinity, then this problem has an unbounded solution.
Answer: TRUE
Page Ref: 39
Topic: Special Situations in Solving Linear Programming Problems
Difficulty: Easy

21) If a redundant constraint is eliminated from a linear programming model, this will have an impact on the optimal solution.
Answer: FALSE
Page Ref: 36
Topic: Special Situations in Solving Linear Programming Problems
Difficulty: Moderate

22) A linear programming model has the following two constraints: $X_1 \geq 3$ and $X_1 \geq 4$. This model has a redundant constraint.
Answer: TRUE
Page Ref: 36
Topic: Special Situations in Solving Linear Programming Problems
Difficulty: Easy

23) A linear programming problem has the following two constraints: $X_1 \leq 20$ and $X_1 \geq 25$. This problem is infeasible.
Answer: TRUE
Page Ref: 37
Topic: Special Situations in Solving Linear Programming Problems
Difficulty: Easy

24) It is possible to solve graphically a linear programming model with 4 decision variables.
Answer: FALSE
Page Ref: 26
Topic: Graphical Solution to a Linear Programming Model
Difficulty: Moderate

25) An isoprofit line represents a line whereby all profits are the same along the line.
Answer: TRUE
Page Ref: 29
Topic: Graphical Solution to a Linear Programming Model
Difficulty: Easy

26) Linear programming models typically do not have coefficients (i.e., objective function or constraint coefficients) that assume random values.
Answer: TRUE
Page Ref: 22
Topic: Developing a Linear Programming Model
Difficulty: Moderate


Copyright (c) 2013 Pearson Education, Inc. publishing as Prentice Hall

27) It is possible for a linear programming model to yield an optimal solution that has fractional values.
Answer: TRUE
Page Ref: 22
Topic: Developing a Linear Programming Model
Difficulty: Easy

28) A linear programming model has the following objective function:
Max: $X_1^2 + 3X_2 + 4X_3$. This model violates a key linear programming model assumption.
Answer: TRUE
Page Ref: 22
Topic: Developing a Linear Programming Model
Difficulty: Easy

29) In a product mix problem, a decision maker has limited availability of weekly labor hours. Labor hours would most likely constitute a decision variable rather than a constraint.
Answer: FALSE
Page Ref: 24
Topic: Formulating a Linear Programming Model
Difficulty: Easy

30) When using Solver, the parameter *Changing Cells* is typically associated with the objective function.
Answer: FALSE
Page Ref: 45
Topic: Setting Up and Solving Linear Programming Problems Using Excel's Solver
Difficulty: Easy

31) The simplex method is an algebraic solution procedure for a linear programming problem.
Answer: TRUE
Page Ref: 52
Topic: Algebraic Solution Procedures for Linear Programming Problems
Difficulty: Easy

32) Karmarkar's method is synonymous with the corner point method.
Answer: FALSE
Page Ref: 52
Topic: Algebraic Solution Procedures for Linear Programming Problems
Difficulty: Moderate


Copyright (c) 2013 Pearson Education, Inc. publishing as Prentice Hall

## 2.2 Excel Problems

1) Consider the following linear programming problem.

Maximize $6X_1 + 4X_2$

Subject to:

$$X_1 + 2X_2 \leq 16$$
$$3X_1 + 2X_2 \leq 24$$
$$X_1 \geq 2$$
$$X_1, X_2 \geq 0$$

Use Solver to find the optimal values of $X_1$ and $X_2$.

Answer:

| | A | B | C | D | E | F |
|---|---|---|---|---|---|---|
| 1 | | | | | | |
| 2 | | X1 | X2 | | | |
| 3 | Profit Coefficients: | 6 | 4 | | | |
| 4 | Optimal Values: | 10 | 0 | | | |
| 5 | | | | | | |
| 6 | Constraint Coefficients: | | | L.H.S. | | R.H.S. |
| 7 | Constraint 1 | 1 | 2 | 10 | ≤ | 16 |
| 8 | Constraint 2 | 3 | 2 | 30 | ≤ | 30 |
| 9 | Constraint 3 | 1 | 0 | 10 | ≥ | 2 |
| 10 | | | | | | |
| 11 | Objective function value: | 60 | | | | |
| 12 | | | | | | |
| 13 | | | | | | |
| 14 | | | | | | |

Decision variables

optimal objective function value


Copyright (c) 2013 Pearson Education, Inc. publishing as Prentice Hall

2) Consider the following linear programming problem.

Maximize $5X_1 + 3X_2$

Subject to: $X_1 + X_2 \leq 20$

$X_1 \geq 5$

$X_2 \leq 10$

$X_1, X_2 \geq 0$

Use Solver to find the optimal values of $X_1$ and $X_2$.

Answer:

| | A | B | C | D | E | F |
|---|---|---|---|---|---|---|
| 1 | | | | | | |
| 2 | | X1 | X2 | | | |
| 3 | Profit Coefficients: | 5 | 3 | | | |
| 4 | Optimal Values: | 20 | 0 | | | |
| 5 | | | | | | |
| 6 | Constraint Coefficients: | | | L.H.S. | | R.H.S. |
| 7 | Constraint 1 | 1 | 1 | 20 | ≤ | 20 |
| 8 | Constraint 2 | 1 | 0 | 20 | ≥ | 5 |
| 9 | Constraint 3 | 0 | 1 | 0 | ≤ | 10 |
| 10 | | | | | | |
| 11 | Objective function value: | 100 | | | | |
| 12 | | | | | | |
| 13 | | | | | | |
| 14 | | | | | | |

Decision variables

optimal objective function value



Copyright (c) 2013 Pearson Education, Inc. publishing as Prentice Hall

3) Consider the following linear programming problem.

Minimize $3X_1 + 2X_2$

Subject to: $X_1 + X_2 \geq 10$

$X_1 + X_2 \leq 20$

$X_2 \leq 10$

$X_1 \leq 18$

$X_1, X_2 \geq 0$

Use Solver to find the optimal values of $X_1$ and $X_2$.

Answer:

| | A | B | C | D | E | F |
|---|---|---|---|---|---|---|
| 1 | | | | | | |
| 2 | | X1 | X2 | | | |
| 3 | Cost Coefficients: | 3 | 2 | | | |
| 4 | Optimal Values: | 0 | 10 | | | |
| 5 | | | | | | |
| 6 | Constraint Coefficients: | | | L.H.S. | | R.H.S. |
| 7 | Constraint 1 | 1 | 1 | 10 | ≥ | 10 |
| 8 | Constraint 2 | 1 | 1 | 10 | ≤ | 20 |
| 9 | Constraint 3 | 0 | 1 | 10 | ≤ | 10 |
| 10 | Constraint 4 | 1 | 0 | 0 | ≤ | 18 |
| 11 | | | | | | |
| 12 | | | | | | |
| 13 | Objective function value: | 20 | | | | |
| 14 | | | | | | |
| 15 | | | | | | |
| 16 | | | | | | |

Decision variables

optimal objective function value



Copyright (c) 2013 Pearson Education, Inc. publishing as Prentice Hall

4) Consider the following linear programming problem.

Minimize $6^{X_1} + 3^{X_2}{}_2$

Subject to:

$2^{X_1} + 4^{X_2} \geq 16 \qquad 4^{X_1} + 3^{X_2} \geq 24$

$X_1, X_2 \geq 0$

Use Solver to find the optimal values of $X_1$ and $X_2$.

Answer:

| | A | B | C | D | E | F |
|---|---|---|---|---|---|---|
| 1 | | | | | | |
| 2 | | X1 | X2 | | | |
| 3 | Cost Coefficients: | 6 | 3 | | | |
| 4 | Optimal Values: | 0 | 8 | | | |
| 5 | | | | | | |
| 6 | Constraint Coefficients: | | | L.H.S. | | R.H.S. |
| 7 | Constraint 1 | 2 | 4 | 32 | ≥ | 16 |
| 8 | Constraint 2 | 4 | 3 | 24 | ≥ | 24 |
| 9 | | | | | | |
| 10 | Objective function value: | 24 | | | | |
| 11 | | | | | | |
| 12 | | | | | | |
| 13 | | | | | | |

Decision variables

optimal objective function value


Copyright (c) 2013 Pearson Education, Inc. publishing as Prentice Hall

5) A computer retail store sells two types of flat screen monitors: 17 inches and 19 inches, with a profit contribution of $300 and $250, respectively. The monitors are ordered each week from an outside supplier. As an added feature, the retail store installs on each monitor a privacy filter that narrows the viewing angle so that only persons sitting directly in front of the monitor are able to see on-screen data. Each 19" monitor consumes about 30 minutes of installation time, while each 17" monitor requires about 10 minutes of installation time. The retail store has approximately 40 hours of labor time available each week. The total combined demand for both monitors is at least 40 monitors each week. How many units of each monitor should the retail store order each week to maximize its weekly profits and meet its weekly demand?

Answer:

| | A | B | C | D | E | F | G | H |
|---|---|---|---|---|---|---|---|---|
| 1 | | | | | | | | |
| 2 | | X1 | X2 | | | | | |
| 3 | Profit Coefficients: | 300 | 250 | | | | | |
| 4 | Optimal Values: | 0 | 240 | | | | | |
| 5 | | | | | | | | |
| 6 | Constraint Coefficients: | | | L.H.S. | | R.H.S. | | |
| 7 | Constraint 1 | 30 | 10 | 2400 | ≤ | 2400 | | |
| 8 | Constraint 2 | 1 | 1 | 240 | ≥ | 40 | | |
| 9 | | | | | | | | |
| 10 | Objective function value: | 60000 | | | | | | |
| 11 | | | | | | | | |
| 12 | | | | | | | | |
| 13 | **Formulation** | | | | | | | |
| 14 | | | | | | | | |
| 15 | | | | | | | | |
| 16 | | | | | | | | |
| 17 | | | | | | | | |
| 18 | | | | | | | | |
| 19 | | | | | | | | |
| 20 | | | | | | | | |

Decision variables

Units are in minutes

optimal objective function value

**Max: 300 X1 + 250X2**
**Subject to:**
**30X1 + 10X2 ≤ 2400**
**X1 + X2 ≥ 40**
**X1, X2 ≥ 0**


Copyright (c) 2013 Pearson Education, Inc. publishing as Prentice Hall

6) Creatine and protein are common supplements in most bodybuilding products. Bodyworks, a nutrition health store, makes a powder supplement that combines creatine and protein from two ingredients ($X_1$ and $X_2$). Ingredient $X_1$ provides 20 grams of protein and 5 grams of creatine per pound. Ingredient $X_2$ provides 15 grams of protein and 3 grams of creatine per pound. Ingredients $X_1$ and $X_2$ cost Bodyworks \$5 and \$7 per pound, respectively. Bodyworks wants its supplement to contain at least 30 grams of protein and 10 grams of creatine per pound and be produced at the least cost.

Determine what combination will maximize profits.

Answer:

| | A | B | C | D | E | F |
|---|---|---|---|---|---|---|
| 1 | | | | | | |
| 2 | | X1 | X2 | | | |
| 3 | Cost Coefficients: | 5 | 7 | | | |
| 4 | Optimal Values: | 2 | 0 | | | |
| 5 | | | | | | |
| 6 | Constraint Coefficients: | | | L.H.S. | | R.H.S. |
| 7 | Constraint 1 | 20 | 15 | 40 | ≥ | 30 |
| 8 | Constraint 2 | 5 | 3 | 10 | ≥ | 10 |
| 9 | | | | | | |
| 10 | Objective function value: | 10 | | | | |
| 11 | | | | | | |
| 12 | | | | | | |
| 13 | **Formulation** | | | | | |
| 14 | **Min 5X1 + 7X2** | | | | | |
| 15 | **Subject to:** | | | | | |
| 16 | **20X1 + 15X2 ≥ 30** | | | | | |
| 17 | **5X1 + 3X2 ≥ 10** | | | | | |
| 18 | **X1, X2 ≥ 0** | | | | | |
| 19 | | | | | | |
| 20 | | | | | | |

**Decision variables**

**optimal objective function value**


Copyright (c) 2013 Pearson Education, Inc. publishing as Prentice Hall

7) A furniture store produces beds and desks for college students. The production process requires assembly and painting. Each bed requires 6 hours of assembly and 4 hours of painting. Each desk requires 4 hours of assembly and 8 hours of painting. There are 40 hours of assembly time and 45 hours of painting time available each week. Each bed generates $35 of profit and each desk generates $45 of profit. As a result of a labor strike, the furniture store is limited to producing at most 8 beds each week. Determine how many beds and desks should be produced each week to maximize weekly profits.

Answer:

| | A | B | C | D | E | F |
|---|---|---|---|---|---|---|
| 1 | | | | | | |
| 2 | | Beds | Desks | | | |
| 3 | Profit Coefficients: | $ 35.00 | $ 45.00 | | | |
| 4 | Optimal Values: | 4.375 | 3.4375 | | | |
| 5 | | | | | | |
| 6 | Constraint Coefficients: | | | L.H.S. | | R.H.S. |
| 7 | Constraint 1 | 6 | 4 | 40 | ≤ | 40 |
| 8 | Constraint 2 | 4 | 8 | 45 | ≤ | 45 |
| 9 | Constraint 3 | 1 | 0 | 4.375 | ≤ | 8 |
| 10 | | | | | | |
| 11 | | | | | | |
| 12 | Objective function value: | $ 307.81 | | | | |
| 13 | | | | | | |
| 14 | | | | | | |
| 15 | **Formulation** | | | | | |
| 16 | **Min 35 Beds + 45 Chairs** | | | | | |
| 17 | **Subject to:** | | | | | |
| 18 | **6 Beds + 4 Chairs ≤ 40 (1)** | | | | | |
| 19 | **4 Beds + 8 Chairs ≤ 45 (2)** | | | | | |
| 20 | **Beds ≤ 8 (3)** | | | | | |
| 21 | **Beds, Chairs ≥ 0** | | | | | |
| 22 | | | | | | |

**Decision variables**

**optimal objective function value**


Copyright (c) 2013 Pearson Education, Inc. publishing as Prentice Hall

8) An ice cream shop sells single scoop ice cream cones that come in three flavors: chocolate only, vanilla only, and chocolate-vanilla twist. The cones are prepackaged and sold to a supermarket daily. The ingredients used along with the minimum demand of each flavor are shown as follows:

| | Ice Cream Flavor | | |
|---|---|---|---|
| | Chocolate | Vanilla | Chocolate-Vanilla |
| Ingredient: | | | |
| Chocolate | 4 oz. | 0 oz. | 3 oz. |
| Vanilla | 0 oz. | 4 oz. | 2 oz. |
| | | | |
| Min daily demand: | 20 scoops | 15 scoops | 10 scoops |

Each day, 40 pounds of chocolate and 38 pounds of vanilla are supplied to the ice cream shop from an outside vendor. The chocolate, vanilla, and chocolate-vanilla twist each yield a profit of $2.00, $2.50, and $3.00 per cone, respectively. How many chocolate, vanilla, and chocolate-vanilla twist cones must prepackage daily to maximize daily profits?

Answer:

| | A | B | C | D | E | F | G |
|---|---|---|---|---|---|---|---|
| 1 | | | | | | | |
| 2 | | Chocolate | Vanilla | Chocolate_Vanilla | | | |
| 3 | | X1 | X2 | X3 | | | |
| 4 | Profit Coefficients: | 2 | 2.5 | 3 | | | |
| 5 | Optimal Values: | 20 | 58.66667 | 186.6666667 | | | |
| 6 | | | | | | | |
| 7 | Constraint Coefficients: | | | | L.H.S. | | R.H.S. |
| 8 | Constraint 1 | 4 | 0 | 3 | 640 | ≤ | 640 |
| 9 | Constraint 2 | 0 | 4 | 2 | 608 | ≤ | 608 |
| 10 | Constraint 3 | 1 | 0 | 0 | 20 | ≥ | 20 |
| 11 | Constraint 4 | 0 | 1 | 0 | 58.66667 | ≥ | 15 |
| 12 | Constraint 5 | 0 | 0 | 1 | 186.6667 | ≥ | 10 |
| 13 | | | | | | | |
| 14 | Objective function value: | 746.6667 | | | | | |
| 15 | | | | | | | |
| 16 | | | | | | | |
| 17 | **Formulation** | | | | | | |
| 18 | Max 2X1 + 2.50X2 + 3X3 | | | | | | |
| 19 | Subject to: | | | | | | |
| 20 | 4X1 + 3X3 ≤ 640 | | | | | | |
| 21 | 4X2 + 2X3 ≤ 608 | | | | | | |
| 22 | X1 ≥ 20 | | | | | | |
| 23 | X2 ≥ 15 | | | | | | |
| 24 | X3 ≥ 10 | | | | | | |
| 25 | X1, X2, X3 ≥ 0 | | | | | | |
| 26 | | | | | | | |

Decision variables

optimal objective function value


Copyright (c) 2013 Pearson Education, Inc. publishing as Prentice Hall

9) A company manufactures four products A, B, C, and D that must go through assembly, polishing, and packing before being shipped to a wholesaler. For each product, the time required for these operations is shown below (in minutes) as is the profit per unit sold.

| Product | Assembly | Polish | Pack | Profit ($) |
|---|---|---|---|---|
| A | 2 | 3 | 2 | 1.50 |
| B | 4 | 2 | 3 | 2.50 |
| C | 3 | 3 | 2 | 3.00 |
| D | 7 | 4 | 5 | 4.50 |

The company estimates that each year they have 1667 hours of assembly time, 833 hours of polishing time and 1000 hours of packing time available. How many of each product should the company make per year to maximize its yearly profit?

Answer:

| | A | B | C | D | E | F | G | H | I | J |
|---|---|---|---|---|---|---|---|---|---|---|
| 1 | | | | | | | | | | |
| 2 | | A | B | C | D | | | | | |
| 3 | Profit Coefficients | 1.5 | 2.5 | 3 | 4.5 | | | | | |
| 4 | Optima Values: | 0 | 16008 | 5988 | 0 | | | | | |
| 5 | | | | | | | | | | |
| 6 | Constraint Coefficients: | | | | | L.H.S. | | R.H.S. | | |
| 7 | Constraint 1 | 2 | 4 | 3 | 7 | 81996 | ≤ | 100020 | | |
| 8 | Constraint 2 | 3 | 2 | 3 | 4 | 49980 | ≤ | 49980 | | |
| 9 | Constraint 3 | 2 | 3 | 2 | 5 | 60000 | ≤ | 60000 | | |
| 10 | | | | | | | | | | |
| 11 | Objective function value: | 57984 | | | | | | | | |
| 12 | | | | | | | | | | |
| 13 | | | | | | | | | | |
| 14 | **Formulation** | | | | | | | | | |
| 15 | | | | | | | | | | |
| 16 | Max 1.50A + 2.50B + 3C + 4.50D | | | | | | | | | |
| 17 | Subject to: | | | | | | | | | |
| 18 | 2A + 4B + 3C + 7D ≤ 100020 | | | | | | | | | |
| 19 | 3A + 2B + 3C + 4D ≤ 49980 | | | | | | | | | |
| 20 | 2A + 3B + 2C + 5D ≤ 60000 | | | | | | | | | |
| 21 | A, B, C, D ≥ 0 | | | | | | | | | |
| 22 | | | | | | | | | | |

**Decision variables**

**Units are in minutes**

**optimal objective function value**


Copyright (c) 2013 Pearson Education, Inc. publishing as Prentice Hall

10) Suppose that a farmer has 5 acres of land that can be planted with either wheat, corn, or a combination of the two. To ensure a healthy crop, a fertilizer and an insecticide must be applied at the beginning of the season before harvesting. The farmer currently has 100 pounds of the fertilizer and 150 pounds of the insecticide at the beginning of the season. Each acre of wheat planted requires 10 pounds of the fertilizer and 12 pounds of the insecticide. Each acre of corn planted requires 13 pounds of the fertilizer and 11 pounds of the insecticide. Each acre of wheat harvested yields a profit of $600, while each acre of corn harvested yields $750 in profit. What is the optimal allocation for the crops that maximizes the farmer's profit?

Answer:

| | A | B | C | D | E | F |
|---|---|---|---|---|---|---|
| 1 | | | | | | |
| 2 | | Wheat (W) | Corn(C) | | | |
| 3 | Profit Coefficients: | 600 | 750 | | | |
| 4 | Optimal Values: | 0 | 5 | | | |
| 5 | | | | | | |
| 6 | Constraint Coefficients: | | | L.H.S. | | R.H.S. |
| 7 | Constraint 1 | 1 | 1 | 5 | ≤ | 5 |
| 8 | Constraint 2 | 10 | 13 | 65 | ≤ | 100 |
| 9 | Constraint 3 | 12 | 11 | 55 | ≤ | 150 |
| 10 | | | | | | |
| 11 | Objective function value: | 3750 | | | | |
| 12 | | | | | | |
| 13 | | | | | | |
| 14 | **Formulation** | | | | | |
| 15 | Max 600W + 750C | | | | | |
| 16 | Subject to: | | | | | |
| 17 | W + C ≤ 5 | | | | | |
| 18 | 10W + 13C ≤ 100 | | | | | |
| 19 | 12W + 11C ≤ 150 | | | | | |
| 20 | W, C ≥ 0 | | | | | |
| 21 | | | | | | |

Decision variables

optimal objective function value


Copyright (c) 2013 Pearson Education, Inc. publishing as Prentice Hall

11) A carpenter makes tables and chairs. Each table can be sold for a profit of $50 and each chair for a profit of $30. The carpenter works a maximum of 40 hours per week and spends 5 hours to make a table and 2 hours to make a chair. Customer demand requires that he makes at least twice as many chairs as tables. The carpenter stores the finished products in his garage, and there is room for a maximum of 6 furniture pieces each week. Determine the carpenter's optimal production mix.

Answer:

| | A | B | C | D | E | F |
|---|---|---|---|---|---|---|
| 1 | | | | | | |
| 2 | | Tables (T) | Chairs (C) | | | |
| 3 | Profit Coefficients: | $ 50.00 | $ 30.00 | | | |
| 4 | Optimal Values: | 6 | 0 | | | |
| 5 | | | | | | |
| 6 | Constraint Coefficients: | | | L.H.S. | | R.H.S. |
| 7 | Constraint 1 | 5 | 2 | 30 | ≤ | 40 |
| 8 | Constraint 2 | 2 | -1 | 12 | ≥ | 0 |
| 9 | Constraint 3 | 1 | 1 | 6 | ≤ | 6 |
| 10 | | | | | | |
| 11 | Objective function value: | $ 300.00 | | | | |
| 12 | | | | | | |
| 13 | | | | | | |
| 14 | **Formulation** | | | | | |
| 15 | Max 50T + 30C | | | | | |
| 16 | Subject to: | | | | | |
| 17 | 5T + 2C ≤ 40 (1) | | | | | |
| 18 | 2T - C ≥ 0 (2) | | | | | |
| 19 | T + C ≤ 6 (3) | | | | | |
| 20 | T, C ≥ 0 | | | | | |
| 21 | | | | | | |
| 22 | | | | | | |

Decision variables

optimal objective function value


Copyright (c) 2013 Pearson Education, Inc. publishing as Prentice Hall

12) A bank is attempting to determine where its assets should be allocated in order to maximize its annual return. At present, $750,000 is available for investment in three types of mutual funds: A, B, and C. The annual rate of return on each type of fund is as follows: fund A, 15%; fund B, 12%; fund C; 13%. The bank's manager has placed the following restrictions on the bank's portfolio:

- No more than 20% of the total amount invested may be in fund A.
- The amount invested in fund B cannot exceed the amount invested in fund C.

Determine the optimal allocation that maximizes the bank's annual return.

Answer:

| | A | B | C | D | E | F | G | H |
|---|---|---|---|---|---|---|---|---|
| 1 | | | | | | | | |
| 2 | | Fund A | Fund B | Fund C | | | | |
| 3 | Profit Coefficients | 1.15 | 1.12 | 1.13 | | | | |
| 4 | Optimal Values: | 150000 | 300000 | 300000 | | | | |
| 5 | | | | | | | | |
| 6 | Constraint Coefficients | | | | L.H.S. | | R.H.S | |
| 7 | Constraint 1 | 1 | 0 | 0 | 150000 | ≤ | 150000 | |
| 8 | Constraint 2 | 0 | 1 | -1 | 0 | ≥ | 0 | |
| 9 | Constraint 3 | 1 | 1 | 1 | 750000 | ≤ | 750000 | |
| 10 | | | | | | | | |
| 11 | Objective function value | 847500 | | | | | | |
| 12 | Rate of return | 0.13 | | | | | | |
| 13 | | | | | | | | |
| 14 | | | | | | | | |
| 15 | | | | | | | | |
| 16 | | | | | | | | |
| 17 | | | | | | | | |
| 18 | | | | | | | | |
| 19 | | | | | | | | |
| 20 | | | | | | | | |
| 21 | | | | | | | | |
| 22 | | | | | | | | |
| 23 | | | | | | | | |
| 24 | | | | | | | | |

Decision Variables

Objective function value

Max 1.15A + 1.12B + 1.13C
Subject to:
A ≤ 150,000
B - C ≥ 0
A + B + C ≤ 750,000
A,B,C ≥ 0


Copyright (c) 2013 Pearson Education, Inc. publishing as Prentice Hall

13) A warehouse stocks five different products, A, B, C, and D. The warehouse has a total of 100,000 square feet of floor space available to accommodate all the products that it inventories. The monthly profit per square foot for each product is as follows:

| Product | Profit per square foot |
|---|---|
| A | $4.50 |
| B | $3.00 |
| C | $2.75 |
| D | $3.75 |

Each product must have at least 10,000 $ft^2$, and no single product can have more than 25% of the total warehouse space. The warehouse manager wants to know the floor space that should be allocated to each product to maximize profit.

Answer:

| | A | B | C | D | E | F | G | H |
|---|---|---|---|---|---|---|---|---|
| 1 | | | | | | | | |
| 2 | | A | B | C | D | | | |
| 3 | Profit Coefficients: | $ 4.50 | $ 3.00 | $ 2.75 | $ 3.75 | | | |
| 4 | Optimal Values: | 10000 | 10000 | 10000 | 10000 | | | |
| 5 | | | | | | | | |
| 6 | Constraint Coefficients: | | | | | L.H.S. | | R.H.S. |
| 7 | Constraint 1 | 1 | 1 | 1 | 1 | 40000 | ≤ | 100000 |
| 8 | Constraint 2 | 1 | 0 | 0 | 0 | 10000 | ≤ | 25000 |
| 9 | Constraint 3 | 0 | 1 | 0 | 0 | 10000 | ≤ | 25000 |
| 10 | Constraint 4 | 0 | 0 | 1 | 0 | 10000 | ≤ | 25000 |
| 11 | Constraint 5 | 0 | 0 | 0 | 1 | 10000 | ≤ | 25000 |
| 12 | Constraint 6 | 1 | 0 | 0 | 0 | 10000 | ≥ | 10000 |
| 13 | Constraint 7 | 0 | 1 | 0 | 0 | 10000 | ≥ | 10000 |
| 14 | Constraint 8 | 0 | 0 | 1 | 0 | 10000 | ≥ | 10000 |
| 15 | Constraint 9 | 0 | 0 | 0 | 1 | 10000 | ≥ | 10000 |
| 16 | | | | | | | | |
| 17 | Objective function value | $140,000.00 | | | | | | |
| 18 | | | | | | | | |
| 19 | | | | | | | | |
| 20 | Formulation | | | | | | | |
| 21 | Max 4.50A + 3B + 2.75C + 3.75D | | | | | | | |
| 22 | Subject to: | | | | | | | |
| 23 | A + B + C + D ≤ 100,000 (1) | | | | | | | |
| 24 | A ≤ 25000 (2) | | | | | | | |
| 25 | B ≤ 25000 (3) | | | | | | | |
| 26 | C ≤ 25000 (4) | | | | | | | |
| 27 | D ≤ 25000 (5) | | | | | | | |
| 28 | A ≥ 10000 (6) | | | | | | | |
| 29 | B ≥ 10000 (7) | | | | | | | |
| 30 | C ≥ 10000 (8) | | | | | | | |
| 31 | D ≥ 10000 (9) | | | | | | | |
| 32 | A, B, C, D ≥ 0 | | | | | | | |
| 33 | | | | | | | | |
| 34 | | | | | | | | |

Decision variables

optimal objective function value


Copyright (c) 2013 Pearson Education, Inc. publishing as Prentice Hall

14) A company that is introducing a new product would like to generate maximum market exposure. The marketing department currently has $100,000 of advertising budget for the year and is considering placing ads in three media: radio, television, and newspapers. The cost per ad and the exposure rating are as follows:

| | Cost/ad | Exposure/ad |
|---|---|---|
| Radio | $10,000 | 30,000 individuals |
| Television | $25,000 | 50,000 individuals |
| Newspaper | $5000 | 20,000 individuals |

The marketing department would like to place twice as many radio ads as television ads. They also would like to place at least 4 ads in each advertising media. What is the optimal allocation to each advertising medium to maximize audience exposure?

Answer:

| | A | B | Formula Bar | D | E | F | G |
|---|---|---|---|---|---|---|---|
| 1 | | | | | | | |
| 2 | | | | | | | |
| 3 | | Radio (R) | Television (T) | Newspaper (N) | | | |
| 4 | Exposure/ad | 30,000.00 | 50,000.00 | 20,000.00 | | | |
| 5 | Optimal Values: | 4 | 2 | 2 | | | |
| 6 | | | | | | | |
| 7 | Constraint Coefficients: | | | | L.H.S. | | R.H.S. |
| 8 | Constraint 1 | 10000 | 25000 | 5000 | 100000 | ≤ | 100,000 |
| 9 | Constraint 2 | 1 | 0 | 0 | 4 | ≥ | 2 |
| 10 | Constraint 3 | 0 | 1 | 0 | 2 | ≥ | 2 |
| 11 | Constraint 4 | 0 | 0 | 1 | 2 | ≥ | 2 |
| 12 | Constraint 5 | 1 | -2 | 0 | 0 | ≥ | 0 |
| 13 | | | | | | | |
| 14 | Objective function value: | 260000 | | | | | |
| 15 | | | | | | | |
| 16 | | | | | | | |
| 17 | **Formulation** | | | | | | |
| 18 | Max 30,000R + 50,000T + 20,000N | | | | | | |
| 19 | Subject to: | | | | | | |
| 20 | 10,000R + 25,000T + 5000N ≤ 750,000 | | | | | | |
| 21 | R ≥ 2 | | | | | | |
| 22 | T ≥ 2 | | | | | | |
| 23 | N ≥ 2 | | | | | | |
| 24 | R - 2T ≥ 0 | | | | | | |
| 25 | A, B, C ≥ 0 | | | | | | |
| 26 | | | | | | | |
| 27 | | | | | | | |

**Decision variables**

**optimal objective function value**


Copyright (c) 2013 Pearson Education, Inc. publishing as Prentice Hall

15) A meat packing store produces a dog food mixture that is sold to pet retail outlets in bags of 10 pounds each. The food mixture contains the ingredients turkey and beef. The cost per pound of each of these ingredients is as follows:

| Ingredient | Cost/pound |
|---|---|
| Turkey | $2.00 |
| Beef | $5.50 |

Each bag must contain at least 5 pounds of turkey. Moreover, the ratio of turkey to beef must be at least 2 to 1. What is the optimal mixture of the ingredients that will minimize total cost?

Answer:

| | A | B | C | D | E | F |
|---|---|---|---|---|---|---|
| 1 | | | | | | |
| 2 | | Turkey (T) | Beef (B) | | | |
| 3 | CostCoefficients: | 2 | 5.5 | | | |
| 4 | Optimal Values: | 10 | 0 | | | |
| 5 | | | | | | |
| 6 | Constraint Coefficients: | | | L.H.S. | | R.H.S. |
| 7 | Constraint 1 | 1 | 1 | 10 | = | 10 |
| 8 | Constraint 2 | 1 | -2 | 10 | ≥ | 0 |
| 9 | Constraint 3 | 1 | 0 | 10 | ≥ | 5 |
| 10 | | | | | | |
| 11 | Objective function value: | 20 | | | | |
| 12 | | | | | | |
| 13 | | | | | | |
| 14 | **Formulation** | | | | | |
| 15 | Min 2.00T + 5.50B | | | | | |
| 16 | Subject to: | | | | | |
| 17 | T + B = 10 | | | | | |
| 18 | T - 2B ≥ 0 | | | | | |
| 19 | T ≥ 5 | | | | | |
| 20 | W, C ≥ 0 | | | | | |
| 21 | | | | | | |

Decision variables

optimal objective function value


Copyright (c) 2013 Pearson Education, Inc. publishing as Prentice Hall

16) A company can decide how many additional labor hours to acquire for a given week. Subcontractors will only work a maximum of 20 hours a week. The company must produce at least 200 units of product A, 300 units of product B, and 400 units of product C. In 1 hour of work, worker 1 can produce 15 units of product A, 10 units of product B, and 30 units of product C. Worker 2 can produce 5 units of product B, 20 units of product B, and 35 units of product C. Worker 3 can produce 20 units of product A, 15 units of product B, and 25 units of product C. Worker 1 demands a salary of $50/hr, worker 2 demands a salary of $40/hr, and worker 3 demands a salary of $45/hr. The company must choose how many hours they should hire from each worker to meet their production requirements and minimize labor cost.

Answer:

| | Product A (A) | Product B (B) | Product C ( C ) | | | |
|---|---|---|---|---|---|---|
| Cost Coefficients | 50 | 40 | 45 | | | |
| Optimal Values | 0 | 9.230769231 | 7.692307692 | | | |
| Constraint Coefficients | | | | L.H.S. | | R.H.S. |
| Constraint 1 | 15 | 5 | 20 | 200 | ≥ | 200 |
| Constraint 2 | 10 | 20 | 15 | 300 | ≥ | 300 |
| Constraint 3 | 30 | 35 | 25 | 515.3846 | ≥ | 400 |
| Constraint 4 | 1 | 0 | 0 | 0 | ≤ | 20 |
| Constraint 5 | 0 | 1 | 0 | 9.230769 | ≤ | 20 |
| Constraint 6 | 0 | 0 | 1 | 7.692308 | ≤ | 20 |
| Objective function value | 715.3846154 | | | | | |
| Formulation | | | | | | |

**Decision Variables**

**Optimal objective function value**

Min 50A + 40B + 45C
Subject to:
15A + 5B + 20C ≥ 200
10A + 20B + 15C ≥ 300
30A + 35B + 25C ≥ 400
A,B,C ≤ 20
A,B,C ≥ 0


Copyright (c) 2013 Pearson Education, Inc. publishing as Prentice Hall

**Full download all chapters instantly please go to Solutions Manual, Test Bank site: testbanklive.com**