Economics Today The Macro View 18th Edition Miller Solutions Manual
Full Download: http://testbanklive.com/download/economics-today-the-macro-view-18th-edition-miller-solutions-manual/

1-1. Define economics. Explain briefly how the economic way of thinking—in terms of rational, self-interested people responding to incentives—relates to each of the following situations. (See pages 2, 6–7.)

a. A student deciding whether to purchase a text- book for a particular class
b. Government officials seeking more funding for mass transit through higher taxes
c. A municipality taxing hotel guests to obtain funding for a new sports stadium

Economics is the study of how individuals allocate limited resources to satisfy unlimited wants.

a. Among the factors that a rational, self-interested student will take into account are her income, the price of the textbook, her anticipation of how much she is likely to study the textbook, and how much studying the book is likely to affect her grade.
b. A rational, self-interested government official will, for example, recognize that higher taxes will raise more funds for mass transit while making more voters, who have limited resources, willing to elect other officials.
c. A municipality's rational, self-interested government will, for instance, take into account that higher hotel taxes will produce more funds if as many visitors continue staying at hotels, but that the higher taxes will also discourage some visitors from spending nights at hotels.

1-3. Does the phrase "unlimited wants and limited resources" apply to both a low-income household and a middle-income household? Can the same phrase be applied to a very high-income household? (See page 2.)

Because wants are unlimited, the phrase applies to very high-income households as well as low- and middle-income households. Consider, for instance, a household with a low income and unlimited wants at the beginning of the year. The household's wants will still remain unlimited if it becomes a high-income household later in the year.

1-5. One of your classmates, Sally, is a hardworking student, serious about her classes, and conscientious about her grades. Sally is also involved, however, in volunteer activities and an extracurricular sport. Is Sally displaying rational behavior? Based on what you read in this chapter, construct an argument supporting the conclusion that she is. (See pages 6–8.)

Sally is displaying rational behavior if all of these activities are in her self-interest. For example, Sally likely derives intrinsic benefit from volunteer and extracurricular activities and may believe that these activities, along with good grades, improve her prospects of finding a job after she completes her studies. Hence, these activities are in her self-interest even though they reduce some available study time.

1-7. Explain, in your own words, the rationality assumption, and contrast it with the assumption of bounded rationality proposed by adherents of behavioral economics. (See pages 6–7, 10–11.)

The rationality assumption states that people do not intentionally make choices that leave them worse off. The bounded rationality hypothesis suggests that people are *almost*, but not completely, rational.

1-9. Why does the assumption of bounded rationality suggest that people might use rules of thumb to guide their decision making instead of considering every possible choice available to them? (See page 10.)

Full download all chapters instantly please go to Solutions Manual, Test Bank site: testbanklive.com

Suppose that there is a change in the environment that a person faces, and the person adjusts to this change as predicted by the rationality assumption. If the new environment becomes predictable, then the individual who actually behaves as predicted by the traditional rationality assumption may settle into behavior that *appears* to involve repetitive applications of a rule of thumb.

1-11. For each of the following approaches that an economist might follow in examining a decision-making process, identify whether the approach relies on the rationality assumption or on the assumption of bounded rationality. (See page 10.)

a. An economic study of the number of online searches that individuals conduct before selecting a particular item to purchase online presumes that people are interested only in their own satisfaction, pursue their ultimate objectives, and consider every relevant option.

b. An economist seeking to predict the effect that an increase in a state's sales tax rate will have on consumers' purchases of goods and services presumes that people are limited in their ability to process information about how the tax-rate increase will influence the after-tax prices those consumers will pay.

c. To evaluate the impact of an increase in the range of choices that an individual confronts when deciding among devices for accessing the Internet, an economic researcher makes the assumption that the individual is unable to take into account every new Internet-access option available to her.

a. Rationality assumption
b. Bounded rationality
c. Bounded rationality

1-13. Consider two models for estimating, in advance of an election, the shares of votes that will go to rival candidates. According to one model, pollsters' surveys of a randomly chosen set of registered voters before an election can be used to forecast the percentage of votes that each candidate will receive. The above model relies on the assumption that unpaid survey respondents will give truthful responses about how they will vote and that they will actually cast a ballot in the election. The other model uses prices of financial assets (legally binding IOUs) issued by the Iowa Electronic Markets, operated by the University of Iowa, to predict electoral outcomes. The final payments received by owners of these assets, which can be bought or sold during the weeks and days preceding an election, depend on the shares of votes the candidates actually end up receiving. This second model assumes that owners of these assets wish to earn the highest possible returns, and it predicts that the market prices of these assets provide an indication of the percentage of votes that each candidate will actually receive on the day of the election. (See pages 8–9.)

a. Which of these two models for forecasting electoral results is more firmly based on the rationality assumption of economics?

b. How would an economist evaluate which is the better model for forecasting electoral outcomes?

a. The model using prices from the Iowa Electronic Market is based more firmly on the rationality assumption because people who trade assets on this exchange based on poor forecasts actually experience losses. This gives them a strong incentive to make the best possible forecasts. Unpaid respondents to opinion polls have less incentive to give truthful answers about whether and how they will vote.
b. An economist would develop a means of evaluating whether prices in the Iowa Electronic Market or results of opinion polls did a better job of matching actual electoral outcomes.

1-15. Based on your answer to Problem 1–14, categorize each of the following conclusions as resulting from positive analysis or normative analysis. (See pages 11–12.)

a. A higher minimum wage will reduce employment opportunities for minimum wage workers.

b. Increasing the earnings of minimum wage employees is desirable, and raising the minimum wage is the best way to accomplish this.

c. Everyone should enjoy open access to health care at no explicit charge.

d. Heath-care subsidies will increase the consumption of health care.

a. Positive
b. Normative
c. Normative
d. Positive

2-1. Define opportunity cost. What is your opportunity cost of attending a class at 11:00 A.M.? How does it differ from your opportunity cost of attending a class at 8:00 A.M.? (See pages 31–32.)

The opportunity cost of attending a class at 11:00 A.M. is the next-highest-valued use of that hour of the day. Likewise, the opportunity cost of attending an 8:00 A.M. class is the next-highest-valued use of that particular hour of the day. If you are an early riser, it is arguable that the opportunity cost of the 8:00 A.M. hour is lower because you will already be up at that time, but you will have fewer choices compared with the 11:00 A.M. hour when shops, recreation centers, and the like are open. If you are a late riser, it may be that the opportunity cost of the 8:00 A.M. hour is higher because you place a relatively high value on an additional hour of sleep in the morning.

2-3. You and a friend decide to spend $100 each on concert tickets. Each of you alternatively could have spent the $100 to purchase a textbook, a meal at a highly rated local restaurant, or several Internet movie downloads. As you are on the way to the concert, your friend tells you that if she had not bought the concert ticket, she would have opted for a restaurant meal, and you reply that you otherwise would have downloaded several movies. Identify the relevant opportunity costs for you and your friend of the concert tickets that you purchased. Explain briefly. (See pages 31–32.)

The opportunity cost is the cost of the single, next-highest-valued foregone alternative to the $100 spent on the concert ticket, which for your friend was a restaurant meal she otherwise could have purchased and which for you was movie downloads that you otherwise could have bought.

2-5. Recently, a woman named Mary Krawiec attended an auction in Troy, New York. At the auction, a bank was seeking to sell a foreclosed property: a large Victorian house suffering from years of neglect in a neighborhood in which many properties had been on the market for years yet remained unsold. Her $10 offer was the highest bid in the auction, and she handed over a $10 bill for a title to ownership. Once she acquired the house, however, she became responsible for all taxes on the property and for an overdue water bill of $2,000. In addition, to make the house habitable, she and her husband devoted months of time and unpaid labor to renovating the property. In the process, they incurred explicit expenses totaling $65,000. Why do you suppose that the bank was willing to sell the house to Ms. Krawiec for only $10? (Hint: Contemplate the bank's expected gain, net of all explicit and opportunity costs, if it had attempted to make the house habitable. (See pages 31–32.)

The bank apparently determined that the net gain that it anticipated receiving from trying to sell the house to someone else, taking into account the opportunity cost of resources that the bank would have had to devote to renovating the house, was less than $10.

2-7. Based on the information provided in Problem 2-6, what is the opportunity cost to this student of allocating enough additional study time on economics to move her grade up from a 90 to a 100? (See page 33.)

If the student allocates additional study time to economics in order to increase her score from 90 to 100, her biology score declines from 50 to 40, so the opportunity cost of earning 10 additional points in economics is 10 fewer points in biology.

2-9.

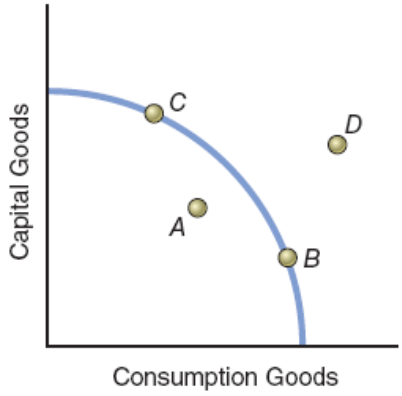

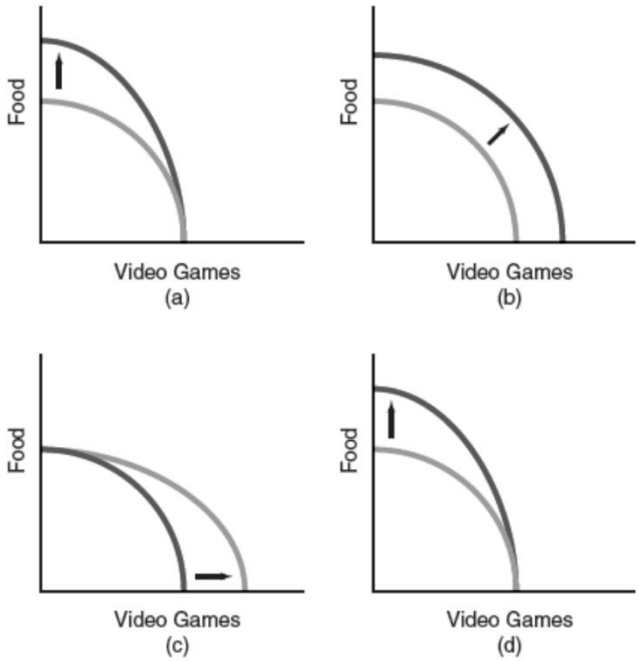

Construct a production possibilities curve for a nation facing increasing opportunity costs for producing food and video games. Show how the PPC changes given the following events. (See page 35.)

a. A new and better fertilizer is invented.

b. Immigration occurs, and immigrants' labor can be employed in both the agricultural sector and the video game sector.

c. People invent a new programming language that is much less costly to code and is more memory-efficient.

d. A heat wave and drought result in a 10 percent decrease in usable farmland.

2-11. In response to Senator Creighton's statement reported in Problem 2-10, Senator Long replies, "We must remain at our current production combination if we want to be able to produce more consumption goods in the future." Of the labeled points on the diagram, which one could depict the future production combination Senator Long has in mind? (See page 35.)

Point D

2-13. A nation's residents can allocate their scarce resources either to producing consumption goods or to producing human capital—that is, providing themselves with training and education. (See pages 36–37.) The table at the top of next column displays the production possibilities for this nation:

a. Suppose that the nation's residents currently produce combination A. What is the opportunity cost of increasing production of consumption goods by 10 units? By 60 units?

b. Does the law of increasing additional cost hold true for this nation? Why or why not?

Production Combination	Units of Consumption Goods	Units of Human Capital
A	0	100
B	10	97
C	20	90
D	30	75
E	40	55
F	50	30
G	60	0

a. If the nation's residents increase production of consumption goods from 0 units to 10 units, the opportunity cost is 3 units of human capital forgone. If the nation's residents increase

production of consumption goods from 0 units to 60 units, the opportunity cost is 100 units of human capital.

b. Yes, because successive 10-unit increases in production of consumption goods generate larger sacrifices of human capital, equal to 3, 7, 15, 20, 25, and 30.

2-15. You can wash, fold, and iron a basket of laundry in two hours and prepare a meal in one hour. Your roommate can wash, fold, and iron a basket of laundry in three hours and prepare a meal in one hour. Who has the absolute advantage in laundry, and who has an absolute advantage in meal preparation? Who has the comparative advantage in laundry, and who has a comparative advantage in meal preparation? (See page 41.)

Because it takes you less time to do laundry, you have an absolute advantage in laundry. Neither you nor your roommate has an absolute advantage in meal preparation. You require 2 hours to fold a basket of laundry, so your opportunity cost of folding a basket of laundry is 2 meals. Your roommate's opportunity cost of folding a basket of laundry is 3 meals. Hence, you have a comparative advantage in laundry, and your roommate has a comparative advantage in meal preparation.

2-17. Using only the concept of comparative advantage, evaluate this statement: "A professor with a Ph.D. in physics should never mow his or her own lawn, because this would fail to take into account the professor's comparative advantage." (See page 41.)

It may be that the professor is very proficient at doing yard work relative to teaching and research activities, so in fact the professor may have a comparative advantage in doing yard work.

3-1. Suppose that in a recent market period, the following relationship existed between the price of tablet devices and the quantity supplied and quantity demanded.

Price	Quantity Demanded	Quantity Supplied
$330	100 million	40 million
$340	90 million	60 million
$350	80 million	80 million
$360	70 million	100 million
$370	60 million	120 million

Graph the supply and demand curves for tablet devices using the information in the table. What are the equilibrium price and quantity? If the industry price is $340, is there a shortage or surplus of tablet devices? How much is the shortage or surplus? (See pages 68–70.)

The equilibrium price is $350 per tablet device, and the equilibrium quantity is 80 million tablet devices. At a price of $340 per tablet device, the quantity of tablet devices demanded is 90 million, and the quantity of tablet devices supplied is 60 million. Hence, there is a shortage of 30 million tablet devices at a price of $340 per tablet device.

Chapter 2
Scarcity and the World of Trade-Offs

■ Overview

This chapter introduces the central concept of economics, scarcity. It is the existence of scarcity that requires people to make choices, both individually and collectively. Along with the concept of scarcity, the chapter introduces the tools that economists use to analyze choice. These are the concepts of opportunity costs, trade-offs, and the production possibilities model. The production possibilities model is used not only to analyze trade-offs but also to illustrate economic growth and the implications of an inefficient use of resources. Specialization is introduced along with a discussion of the basis for trade, comparative advantage.

■ Learning Objectives

After studying this chapter students should be able to

- 2.1 Evaluate why everyone, whether poor or affluent, faces the problem of scarcity
- 2.2 Explain why the scarcity problem causes people to consider opportunity costs and trade-offs among choices
- 2.3 Discuss why obtaining increasing increments of any particular good typically entails giving up more and more units of other goods
- 2.4 Explain why the economy faces a trade-off between consumption goods and capital goods
- 2.5 Distinguish between absolute and comparative advantage

■ Outline

I. **Scarcity:** Scarcity is a situation in which the ingredients for producing the things that people desire are insufficient to satisfy all wants at a zero price. It exists in all societies and at all income levels because human wants exceed what can be produced with the limited resources and time that nature makes available.

- **A.** **What Scarcity Is Not:** Scarcity is not a shortage. It is also not poverty. High incomes do not reduce scarcity.
- **B.** **Scarcity and Resources:** Resources or factors of production are inputs used in the production of things that people want. Production is any activity that results in the conversion of resources into products that can be used in consumption.
  1. **Land:** Land is often called the natural resource and consists of all the gifts of nature.
  2. **Labor:** Labor is the human resource that includes all productive contributions made by individuals who work and involves both mental and physical activities.

©2016 Pearson Education, Inc.

3. **Physical Capital:** Capital is all manufactured resources that are used for production. It also includes improvements to natural resources, such as irrigation ditches.
4. **Human Capital:** The accumulated training and education workers receive that increases their productivity.
5. **Entrepreneurship:** Human resources that perform the functions of organizing, managing, and assembling the other factors of production to create and operate business ventures and that take the risks associated with introducing new methods and other types of new thinking that could lead to more monetary income.

C. **Goods versus Economic Goods:** All things from which individuals derive satisfaction or happiness.

1. **Economic Goods:** Goods that are scarce. The quantity of such goods desired exceeds the quantity that is available at a zero price.
2. **Services:** Mental or physical labor or help purchased by consumers. They can be viewed as intangible goods.

D. **Wants and Needs:** Needs are not objectively definable. Perhaps the best way to view a need is as an absolute necessity to stay alive. Wants refer to desired goods and are unlimited.

II. **Opportunity Cost, Trade-Offs, and Choices:** Scarcity requires choices be made. When one choice is made, then another is given up.

A. **Valuing Forgone Alternatives:** Only the individual can determine the value of each choice that is available.

B. **Opportunity Cost:** The highest valued, next-best alternative that must be sacrificed for the choice that was made. *In economics, cost is always a forgone opportunity.*

C. **The World of Trade-Offs:** Whenever you engage in any activity using any resource you are trading off the use of that resource for one or more alternative uses. For example, the more time that is devoted to studying economics, the less time that can be devoted to studying mathematics. Thus, a higher grade in economics has a "cost" of a lower mathematics grade. **(See Figure 2-1.)**

D. **Graphical Analysis:** How Figure 2-1 is set up is explained.

E. **The Production Possibilities Curve (PPC):** A curve representing the maximum possible combinations of total output that could be produced assuming a fixed amount of resources of a given quality.

1. **Production Possibilities for Course Grades:** A straight-line production possibilities curve can show the opportunity cost of studying one more hour in one subject in terms of a change in the grade of another subject. **(See Figure 2-1.)**
2. **Measuring Trade-Offs Along a Production Possibilities Curve:** A movement from one point to another on the PPC shows that some of one good must be given up to have more of another. **(See Figure 2-1.)**

III. **The Economic Choices a Nation's People Face:** The production possibilities curve does not in practice have constant trade-offs of one good for another and is typically a curve that is bowed outward. **(See Figure 2-2.)**

A. **A Two-Good Example**

B. **Production Trade-Offs (See Figure 2-2.)**

C. **Assumptions Underlying the Production Possibilities Curve:**

1. Resources are fully employed.

©2016 Pearson Education, Inc.

2. Production takes place over a specific time period—for example, one year.
3. Resources are fixed in both quantity and quality.
4. Technology does not change over this period of time.
   a. Technology is defined as society's pool of applied knowledge concerning how goods and services can be produced.

D. **Being off the Production Possibilities Curve:** Any point outside the PPC cannot be reached for the time period assumed. Any point inside the PPC is attainable, but resources are not being fully utilized. **(See Figure 2-2.)**

E. **Efficiency:** The case in which a given level of inputs is used to produce the maximum output possible. It is also a situation in which a given output is produced at a minimum cost. An economy is efficient when it is on its PPC. An inefficient point is any point below the production possibilities curve.

F. **The Law of Increasing Additional Cost:** The fact that the opportunity cost of additional units of a good generally increases as society attempts to produce more of that good. This accounts for the bowed-out shape of the production possibilities curve. **(See Figure 2-3.)**
   1. **Increasing Additional Costs:** As society takes more and more resources and applies them to the production of any one item, the opportunity cost increases for each additional unit produced. This law is illustrated by the PPC being bowed outward.
   2. **Explaining the Law of Increasing Additional Cost:** The more highly specialized resources are, the more bowed outward the PPC will be.

IV. Economic Growth, Production Possibilities, and the Trade-Off Between Present and Future

A. **Economic Growth and the Production Possibilities Curve:** Economic growth is illustrated by an outward shift of the production possibilities curve. **(See Figure 2-4.)**

B. **The Trade-Off between the Present and the Future**
   1. **Why We Make Capital Goods:** Capital goods are one of society's resources. Producing more of them allows a society to produce more of all types of goods.
   2. **Forgoing Current Consumption:** When existing resources are used to produce capital goods, we are forgoing current consumption. When we forgo consumption to invest in capital goods, we are waiting to consume what will be produced from the use of those capital goods then.
   3. **The Trade-Off Between Consumption Goods and Capital Goods:** To have more consumer goods in the future, we must produce capital goods today. The more capital goods that are produced today, the less consumer goods that are produced today. In the future there will be more consumption goods as the economy grows. **(See Figure 2-5.)**

V. Specialization, Comparative Advantage, and Trade: Specialization means working at a relatively well-defined, limited activity. It means the organization of economic activity so that what each person or region consumes is not identical to what each person or region produces.

A. **Comparative Advantage:** The ability to produce a good or service at a lower opportunity cost compared to other producers. This is the basis for specialization.

B. **Absolute Advantage:** The ability to produce more units of a good or service using a given quantity of labor or resource inputs. This is the ability to produce the same quantity of a good or service using fewer units of labor or resource inputs. This is not the basis for specialization.
   1. **Absolute Advantage versus Comparative Advantage:** Only comparative advantage, not absolute advantage, matters in determining how people will allocate time and make other choices.

©2016 Pearson Education, Inc.

2. **Comparative Advantage in Sports:** Babe Ruth had an absolute advantage in both hitting and pitching baseball, but he had a comparative advantage in hitting home runs than pitching.

C. **Scarcity, Self-Interest, and Specialization:** Persons who are making decisions that further their self-interest will make choices that maximize the benefits net of opportunity cost. The result is that they choose their comparative advantage and end up specializing.

D. **The Division of Labor:** The segregation of a resource into different specific tasks.

E. **Comparative Advantage and Trade among Nations:** The analysis of absolute advantage, comparative advantage, and specialization applies equally to nations.

1. **Trade among Regions:** Specialization along lines of comparative advantage in agricultural products in the plains states and industrial products in the northeastern states and resulting trade between them allows each region to have higher incomes and living standards. The result would be the same if the plains states and the northeastern states were separate countries.
2. **International Aspects of Trade:** A producer in one part of the United States must adapt to improvements in production along lines of comparative advantage by those in another part. Producers in the United States will try to raise political barriers to trade with foreign producers by arguing about "unfair" competition and loss of U.S. jobs.

■ Points to Emphasize

Graphing

Graphs are usually difficult for students to grasp. It is worthwhile spending some time going over basic graphing techniques and terminology from the Appendix to Chapter 1 before getting into this chapter. These pictures of relationships between variables may simply create confusion rather than clarify the issue being presented. This confusion results when students are trying to figure out where the graph comes from and what it means to refer to an inverse or positive relationship, while at the same time trying to make sense of the actual economic analysis.

Scarcity

This is the central concept in economics. All economic analysis derives from this condition. Stress that scarcity arises because at any given time people want more than their resources will allow them to consume. The classic way to define scarcity is that wants are unlimited while resources are limited. Resources or inputs are anything that can be used to produce things people want. It is important to stress that scarcity is a relative concept. Even though not everyone has "unlimited" wants, they usually want more than they can have at the moment. As income rises, so do wants. Studies by Simon Kuznets and Milton Friedman provide evidence of this fact. Kuznets found that between 1869 and 1929, real national income rose by a factor of 4, but the APC remained constant. Friedman reported in *The Theory of the Consumption Function* that the APC remains constant even cross-sectionally as income goes from lower levels to higher levels out of permanent income. Also, poverty in the United States is defined at levels that would be considered affluent by people in most countries.

Resources

Resources or inputs are things that produce goods and services. At any given time, resources are fixed. Generally, students will agree that this is so. Thus, at any given time, the amount of goods and services that can be produced is limited. Over time, resources have increased. Indeed, 150 years ago petroleum was not even a resource. Today, it is one of the most important resources. Advances in technology allow

©2016 Pearson Education, Inc.

society to use things that were previously not resources. Over time, an increase in resources does not allow society to eliminate scarcity because, at any given time, resources are fixed while wants are not.

Choice

After the scarcity problem is analyzed, the problem of choice should be presented. Because of scarcity, that is wants are greater than the means to satisfy these wants (resources), people are forced to choose means of satisfying these wants. The concepts of opportunity cost, trade-offs, and the production possibilities curve are introduced. These concepts are often difficult for students to grasp. The production possibilities curve can be especially troublesome if actual numbers are not presented along with the graph. A successful method of presenting this model is to use a table of combinations of two goods and fully develop the model before introducing the graph.

Specialization and Comparative Advantage

After the tools for analyzing choice are developed, the chapter discusses specialization based on comparative advantage. The relationship between these two is essential to develop because it is the basis for exchange. A convincing case can be made on an intuitive level that if each person, region, and country specializes in producing those things that they can produce relatively most efficiently, then it is possible to increase output without increasing the total amount of resources. Then a more formal demonstration can be given. A result of specialization is that trade occurs because each economic unit ends up producing more of something than they want. In some cases, they produce something that they do not consume at all. Higher incomes and living standards result from specialization and trade based on comparative advantage.

■ For Those Who Wish to Stress Theory

Production Possibilities Curve

An in-depth analysis of the production possibilities curve (PPC) can be especially valuable. In particular, consider the following:

1. Rigorously define the PPC: The PPC shows the maximum possible combinations of output of two goods that can be produced by given resources and technology in a given time period.

2. Consider the PPC when inputs are equally suited to producing both of the goods. The x and y intercepts define the maximum quantities of each good that can be had. By connecting these two points, a linear PPC is derived.

3. Note that when some resources are better suited to either output, there are two important differences in the PPC.
   a. It is no longer linear. Instead, it is now concave to the origin due to increasing resource cost. As we move from producing all x to all y, we initially produce units of y by releasing greater percentages of resources more suited to production of y and smaller percentages of resources more suited to the production of x. Since only 100 percent of resources exist, we must eventually release greater percentages of y-suited resources and smaller percentages of x-suited resources to produce additional units of x.
   b. The new PPC lies above the linear PPC except at the x and y intercepts because the new curve accounts for the fact that inputs are more suitable to producing x or y.

©2016 Pearson Education, Inc.

■ Further Questions for Class Discussion

1. In recent years, online news sites such as the ones at MSNBC and Yahoo! have designed a business model in which they collect stories from the online pages of newspapers and wire services, such as the Associated Press (AP), and allow free access to the articles for visitors to their Web sites. The effect has been to decrease newspaper and wire service revenues and profits. As a result, newspapers and organizations such as the AP have begun to charge or discuss plans to charge visitors to access to their Web sites or to download their stories. Most users of the news sites of both the newspapers and sites such as Yahoo! and MSN argue that they should not be charged for access to these companies' Web sites. An interesting question for students is why they believe that access to news should be free. Then ask them if, in fact, any given news story is a free good or an economic good in the sense that economists use those terms. Obviously, news stories are economic goods because scarce resources are used to produce them. Because those resources have alternative uses, there is an opportunity cost for using them to research and produce news stories.

2. Does the federal government face a scarcity constraint? In discussions of the federal government, each interest group wants more spent on its programs and speaks as if the government has virtually unlimited funds for its program that has some supposed beneficial social impact. The problem is that the government has fewer funds to allocate than are desired by all of the interest groups. Thus, wants exceed the ability of the federal government to finance all of these wants—a clear case of scarcity. The government does indeed face a scarcity constraint in the form of a limited budget with which to accomplish its goals. The way this constraint is manifested is in wrangling about budget priorities. The opportunity cost of more for one program means less for others.

3. Students will usually agree that specialization along lines of comparative advantage and then trade is beneficial. Point out Adam Smith's statement in *The Wealth of Nations* that no "prudent master [will] make at home what it will cost him more to make than to buy." Consider outsourcing where American firms have foreign firms produce certain goods or services for them instead of producing them in the United States. Ask why this is a problem if the foreign firms in fact have comparative advantage. If trade along lines of comparative advantage allows U.S. companies to buy these goods and services more cheaply than they can produce them, then why should we want to restrict trade in them? There will be a reallocation of jobs in the United States as those displaced by outsourcing, find jobs in activities in which the United States has a comparative advantage. This will usually generate controversy.

4. A major political issue revolves around tax policy and its effect on investment and economic growth. How might increases in taxes on business profits affect economic growth? (*Hint:* Investment is inversely related to expected after-tax profits on new investment.) Use the production possibilities model to explain your answer. Other things being equal, an increase in taxes on profits will reduce investment spending by decreasing expected after-tax profits. Investment represents new capital formation, and thus less capital will be produced. The rate of economic growth will be reduced by higher business taxes, other things being equal.

■ Adam Smith (1723–1790): Scottish Economist

"I have never known much good done by those who affected to trade for the public good," Adam Smith once remarked. If he put little stock in good intentions, Smith did invest heavily in demonstrating that selfish intentions could lead to public good. In *The Theory of Moral Sentiments* (1759), his first book, Smith tried to show how altruism could come out of self-interest. In his second, more famous book, he

©2016 Pearson Education, Inc.

attempted to reveal how the self-interest of private individuals could be transformed by the sleight of an invisible hand (the unfettered market) into social harmony and public benefit, producing the wealth of the nation in the best of all possible ways. The result of this effort was *An Inquiry into the Nature and Causes of the Wealth of Nations* (1776), perhaps the most influential economics treatise ever written, one that has set the tone for capitalist ideology for more than two centuries.

As the title indicates, Smith attempted to examine the sources of the wealth of nations. He proposed that first on the list of sources was the division of labor. Smith's pin factory example of dramatic increases in productivity possible through the division of labor has made its mark on virtually every textbook written on the subject since. He went on to point out that the division of labor does not occur because individuals possess an overall perception of its ultimate benefit to society. Rather, the division of labor occurs simply because it is in each individual's self-interest to specialize and to exchange: "The natural effort of every individual to better his own condition, when suffered to exert itself with freedom and security, is so powerful a principle, that it is alone, and without any assistance . . . capable of carrying on the society to wealth and prosperity."

In addition to Smith's famous "invisible hand" theme, the theme of individual economic freedom was quite strong in *The Wealth of Nations*. He believed that any governmental attempt to guide or to regulate actions of individuals in the economic marketplace would end up doing more harm than good. Smith was especially harsh on legally protected monopolies. Smith's critics contend that his model may have fit England at the time he wrote his treatise, but it does not fit industrialized Western countries today—where the state plays a large role and large corporations have replaced shopkeepers. Nonetheless, for many, *The Wealth of Nations* remains a laissez-faire bible, and Smith remains a central figure in the development of economic thought.

■ Answers to Questions for Critical Analysis

Bankrupt Detroit Confronts the Opportunity Cost of Art (p. 32)

Why do you suppose that the individual put in charge of discharging the city's bankruptcy has explored auctioning off pieces of art held by the Detroit Institute of Art?

The individual put in charge of discharging the city's bankruptcy has to confront the burden of repaying the city's outstanding debts and the provision of city services. Therefore, the opportunity cost of keeping the art collection in the Detroit Institute of Art is the amount of those city expenses.

Is the Opportunity Cost of Homework Too High in France? (p. 34)

Is Hollande's argument strengthened or weakened by evidence that a majority of French lower-income and single parents view homework as a helpful mechanism for keeping some of their children's attention on learning during time outside school?

Hollande's argument will be weakened if homework, which represents the opportunity cost of spending time in school, is viewed as a helpful mechanism for keeping some of their children's attention on learning during the time not in school.

The Trade-Off from Redirecting Corn to Ethanol Production (p. 38)

As the share of the nation's required ethanol production has increased each year, has the opportunity cost of ethanol in units of food products per unit of ethanol increased or decreased? Explain briefly.

©2016 Pearson Education, Inc.

As the share of the nation's required ethanol production has increased, the opportunity cost of ethanol in units of food products per unit of ethanol has increased because of the law of increasing additional cost.

Too Sick to Call a Doc? ZocDoc and Practice Fusion Can Help (p. 41)

What is the opportunity cost to people who spend time finding physicians and scheduling appointments when the next-best use of that time would have been earning income instead?

The opportunity cost to people who spend time finding physicians and scheduling appointments is the forgone income earnings for those people.

■ You Are There

Frustrated by the Opportunity Cost of Time Spent in Meetings (p. 44)

1. **Why do you think that some firms now require workers to stand during meetings?**

   Some firms require workers to stand during meetings in order to make it more difficult for the workers to do other tasks, such as e-mailing.

2. **How can companies readily assign a dollar value to the opportunity cost of time that employees spend e-mailing or meeting instead of getting work done?**

   Because employees are paid to do work that generates revenues for their companies, companies can always assign a dollar value to the opportunity cost of time that their employees are not getting their work done.

■ Issues & Applications

Specialization Shifts within U.S. Marriages (pp. 44–45)

1. **How might the fact that more females than males now obtain college degrees contribute to the relative shift in earned incomes from husbands to wives?**

   College graduates tend to earn more money compared to people without a college degree. So, the fact that more females than males now earn college degrees means that the relative earnings power has shifted from husbands to wives.

2. **Each day, the average wife spends about 35 minutes more on unpaid housework than her husband does. If the percentage plotted in Figure 2-6 continues to increase over time, would you anticipate that this time differential would rise or fall?**

   If the percentage of wives earning more of the couples' combined incomes continues to rise, then the typical wife will spend less time on unpaid housework compared to her husband. As a result, the time differential between the wife and husband will reduce.

©2016 Pearson Education, Inc.

Answers to Problems

2-1. Define opportunity cost. What is your opportunity cost of attending a class at 11:00 A.M.? How does it differ from your opportunity cost of attending a class at 8:00 A.M.? (See pages 31–32.)

The opportunity cost of attending a class at 11:00 A.M. is the next-highest-valued use of that hour of the day. Likewise, the opportunity cost of attending an 8:00 A.M. class is the next-highest-valued use of that particular hour of the day. If you are an early riser, it is arguable that the opportunity cost of the 8:00 A.M. hour is lower because you will already be up at that time, but you will have fewer choices compared with the 11:00 A.M. hour when shops, recreation centers, and the like are open. If you are a late riser, it may be that the opportunity cost of the 8:00 A.M. hour is higher because you place a relatively high value on an additional hour of sleep in the morning.

2-2. If you receive a ticket to a concert at no charge, what, if anything, is your opportunity cost of attending the concert? How does your opportunity cost change if miserable weather on the night of the concert requires you to leave much earlier for the concert hall and greatly extends the time it takes to get home afterward? (See pages 31–32.)

The opportunity cost of attending the concert is the next-best use of the time spent at the concert. If bad weather extends the amount of time spent on an evening at the concert, then there is an additional opportunity cost in the form of the next-best uses of that additional time.

2-3. You and a friend decide to spend $100 each on concert tickets. Each of you alternatively could have spent the $100 to purchase a textbook, a meal at a highly rated local restaurant, or several Internet movie downloads. As you are on the way to the concert, your friend tells you that if she had not bought the concert ticket, she would have opted for a restaurant meal, and you reply that you otherwise would have downloaded several movies. Identify the relevant opportunity costs for you and your friend of the concert tickets that you purchased. Explain briefly. (See pages 31–32.)

The opportunity cost is the cost of the single, next-highest-valued foregone alternative to the $100 spent on the concert ticket, which for your friend was a restaurant meal she otherwise could have purchased and which for you was movie downloads that you otherwise could have bought.

2-4. After the concert discussed in Problem 2-3 is over and you and your friend are traveling home, you discuss how each of you might otherwise have used the four hours devoted to attending the concert. The four hours could have been used to study, to watch a sporting event on TV, or to get some extra sleep. Your friend decides that if she had not spent four hours attending the concert, she would have chosen to study, and you reply that you otherwise would have watched the televised sporting event. Identify the relevant opportunity costs for you and your friend for allocating your four hours to attending the concert. Explain briefly. (See pages 31–32.)

The opportunity cost is the cost of the single, next-best forgone alternative to the four hours spent attending the concert, which for your friend was time that she otherwise could have devoted to study and for you was time that you otherwise could have spent watching the sporting event on television.

©2016 Pearson Education, Inc.

2-5. Recently, a woman named Mary Krawiec attended an auction in Troy, New York. At the auction, a bank was seeking to sell a foreclosed property: a large Victorian house suffering from years of neglect in a neighborhood in which many properties had been on the market for years yet remained unsold. Her $10 offer was the highest bid in the auction, and she handed over a $10 bill for a title to ownership. Once she acquired the house, however, she became responsible for all taxes on the property and for an overdue water bill of $2,000. In addition, to make the house habitable, she and her husband devoted months of time and unpaid labor to renovating the property. In the process, they incurred explicit expenses totaling $65,000. Why do you suppose that the bank was willing to sell the house to Ms. Krawiec for only $10? (Hint: Contemplate the bank's expected gain, net of all explicit and opportunity costs, if it had attempted to make the house habitable. (See pages 31–32.)

The bank apparently determined that the net gain that it anticipated receiving from trying to sell the house to someone else, taking into account the opportunity cost of resources that the bank would have had to devote to renovating the house, was less than $10.

2-6. The following table illustrates the points a student can earn on examinations in economics and biology if the student uses all available hours for study. Plot this student's production possibilities curve. Does the PPC illustrate the law of increasing additional cost? (See page 33.)

Economics	Biology
100	40
90	60
80	75
70	85
60	93
50	98
40	100

Each additional 10 points earned in economics costs a greater number of biology points. For instance, the opportunity cost to the student of increasing points earned in economics from 60 to 70 is 8 points forgone in biology, but the opportunity cost of increasing economics points from 90 to 100 rises to 20 points forgone in biology. Thus, the new PPC illustrates the law of increasing relative cost.

2-7. Based on the information provided in Problem 2-6, what is the opportunity cost to this student of allocating enough additional study time on economics to move her grade up from a 90 to a 100? (See page 33.)

If the student allocates additional study time to economics in order to increase her score from 90 to 100, her biology score declines from 50 to 40, so the opportunity cost of earning 10 additional points in economics is 10 fewer points in biology.

©2016 Pearson Education, Inc.

2-8. Consider a change in the table in Problem 2-6. The student's set of opportunities is now as follows: Does the PPC illustrate the law of increasing additional cost? What is the opportunity cost to this student for the additional amount of study time on economics required to move her grade from 60 to 70? From 90 to 100? (See page 33.)

Economics	Biology
100	40
90	50
80	60
70	70
60	80
50	90
40	100

Each additional 10 points earned in economics costs a greater number of biology points. For example, the opportunity cost to the student of increasing points earned in economics from 60 to 70 is 8 points forgone in biology, but the opportunity cost of increasing economics points from 90 to 100 rises to 20 points forgone in biology. Thus, the new PPC illustrates the law of increasing relative cost.

2-9. Construct a production possibilities curve for a nation facing increasing opportunity costs for producing food and video games. Show how the PPC changes given the following events. (See page 35.)

a. A new and better fertilizer is invented.

b. Immigration occurs, and immigrants' labor can be employed in both the agricultural sector and the video game sector.

c. People invent a new programming language that is much less costly to code and is more memory-efficient.

d. A heat wave and drought result in a 10 percent decrease in usable farmland.

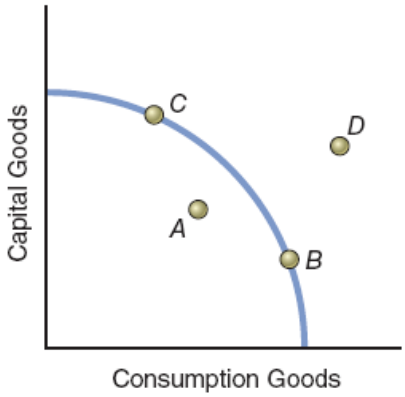

©2016 Pearson Education, Inc.

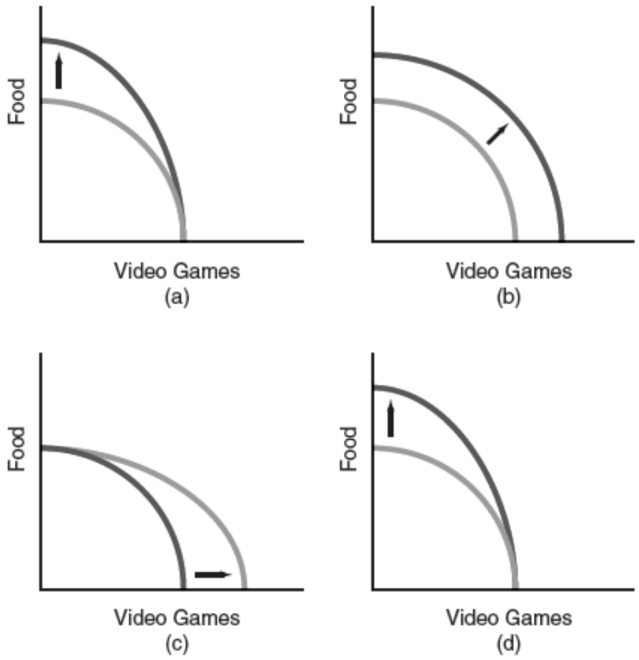

2-10. During a debate on the floor of the U.S. Senate, Senator Creighton states, "Our nation should not devote so many of its fully employed resources to producing capital goods because we already are not producing enough consumption goods for our citizens." Compared with the other labeled points on the diagram, which one could be consistent with the current production combination choice that Senator Creighton believes the nation has made? (See page 35.)

Point C

2-11. In response to Senator Creighton's statement reported in Problem 2-10, Senator Long replies, "We must remain at our current production combination if we want to be able to produce more consumption goods in the future." Of the labeled points on the diagram, which one could depict the future production combination Senator Long has in mind? (See page 35.)

Point D

2-12. Senator Borman interjects the following comment after the statements by Senators Creighton and Long reported in Problems 2-10 and 2-11: "In fact, both of my esteemed colleagues are wrong, because an unacceptably large portion of our nation's resources is currently unemployed." Of the labeled points on the diagram, which one is consistent with Senator Borman's position? (See page 35.)

Point A

©2016 Pearson Education, Inc.

2-13. A nation's residents can allocate their scarce resources either to producing consumption goods or to producing human capital—that is, providing themselves with training and education. (See pages 36–37.) The table at the top of next column displays the production possibilities for this nation:

a. Suppose that the nation's residents currently produce combination A. What is the opportunity cost of increasing production of consumption goods by 10 units? By 60 units?

b. Does the law of increasing additional cost hold true for this nation? Why or why not?

Production Combination	Units of Consumption Goods	Units of Human Capital
A	0	100
B	10	97
C	20	90
D	30	75
E	40	55
F	50	30
G	60	0

a. If the nation's residents increase production of consumption goods from 0 units to 10 units, the opportunity cost is 3 units of human capital forgone. If the nation's residents increase production of consumption goods from 0 units to 60 units, the opportunity cost is 100 units of human capital.

b. Yes, because successive 10-unit increases in production of consumption goods generate larger sacrifices of human capital, equal to 3, 7, 15, 20, 25, and 30.

2-14. Like physical capital, human capital produced in the present can be applied to the production of future goods and services. Consider the table in Problem 2-13, and suppose that the nation's residents are trying to choose between combination C and combination F. Other things being equal, will the future production possibilities curve for this nation be located farther outward if the nation chooses combination F instead of combination C? Explain. (See pages 38–40.)

Combination F entails production of less human capital than combination C, so choosing combination F today would result in a smaller output shift in the production possibilities curve than would be experienced if combination C were chosen instead.

2-15. You can wash, fold, and iron a basket of laundry in two hours and prepare a meal in one hour. Your roommate can wash, fold, and iron a basket of laundry in three hours and prepare a meal in one hour. Who has the absolute advantage in laundry, and who has an absolute advantage in meal preparation? Who has the comparative advantage in laundry, and who has a comparative advantage in meal preparation? (See page 41.)

Because it takes you less time to do laundry, you have an absolute advantage in laundry. Neither you nor your roommate has an absolute advantage in meal preparation. You require 2 hours to fold a basket of laundry, so your opportunity cost of folding a basket of laundry is 2 meals. Your roommate's opportunity cost of folding a basket of laundry is 3 meals. Hence, you have a

©2016 Pearson Education, Inc.

comparative advantage in laundry, and your roommate has a comparative advantage in meal preparation.

2-16. Based on the information in Problem 2-15, should you and your roommate specialize in a particular task? Why? If so, who should specialize in which task? Show how much labor time you save if you choose to "trade" an appropriate task with your roommate as opposed to doing it yourself. (See page 41.)

Yes, you and your roommate should specialize in the task in which you have a comparative advantage. You should specialize in folding laundry and your roommate in preparing meals. If you fold a basket of laundry, you must forgo the time that it would take to prepare two meals. For your roommate to fold a basket of laundry, the time that it takes to prepare three meals must be given up. Suppose that you "trade" folding a basket of laundry for preparing 2.5 meals. You gain 0.5 meals, which is equivalent to one-half hour of meal preparation time. Hence, you save one-half hour for every basket of laundry you fold for your roommate in exchange for an hour of meal preparation time.

2-17. Using only the concept of comparative advantage, evaluate this statement: "A professor with a Ph.D. in physics should never mow his or her own lawn, because this would fail to take into account the professor's comparative advantage." (See page 41.)

It may be that the professor is very proficient at doing yard work relative to teaching and research activities, so in fact the professor may have a comparative advantage in doing yard work.

2-18. Country A and country B produce the same consumption goods and capital goods and currently have identical production possibilities curves. They also have the same resources at present, and they have access to the same technology. (See pages 38–41.)

a. At present, does either country have a comparative advantage in producing capital goods? Consumption goods?

b. Currently, country A has chosen to produce more consumption goods, compared with country B. Other things being equal, which country will experience the larger outward shift of its PPC during the next year?

a. If the two nations have the same production possibilities, then they face the same opportunity costs of producing consumption goods and capital goods. Thus, at present neither has a comparative advantage in producing either good.

b. Because country B produces more capital goods today, it will be able to produce more of both goods in the future. Consequently, country B's PPC will shift outward by a greater amount next year.

■ Selected References

Fellner, William, *The Emergence and Content of Modern Economics,* New York: McGraw-Hill, 1970.

Friedman, Milton, *Free to Choose,* New York: Harcourt, Brace, Jovanovich, 1980.

Friedman, Milton, *Capitalism and Freedom,* Chicago: University of Chicago Press, 1962.

Schotter, Andrew, *Free Market Economics: A Critical Appraisal,* New York: St. Martin's Press, 1985.

©2016 Pearson Education, Inc.

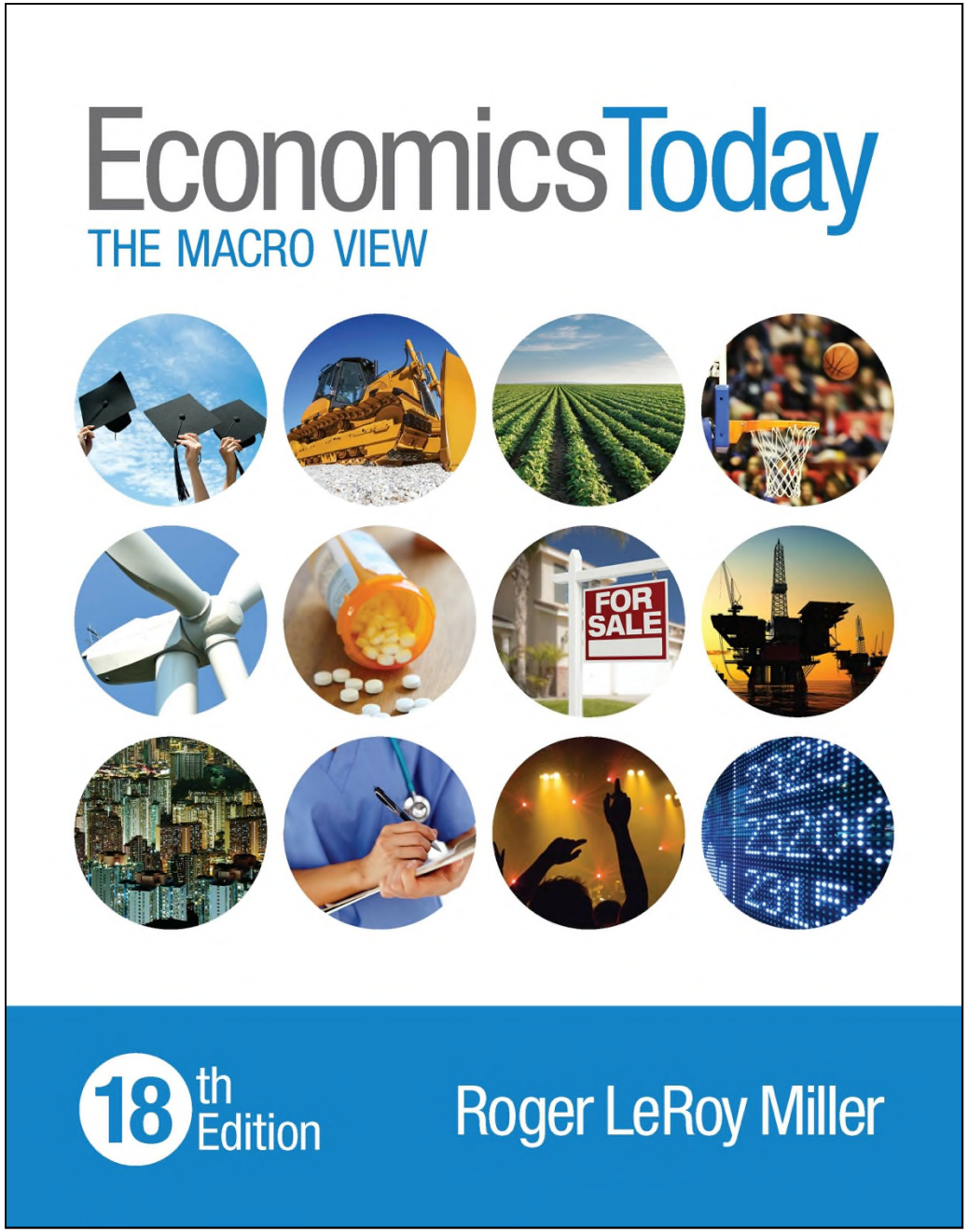

Chapter 2

Scarcity and the World of Trade-Offs

Introduction

Today wives earn more income outside the home than their husbands in about 40 percent of marriages.

The average wife is spending less time on unpaid housework, and the typical husband is spending more time on such activity.

In this chapter, you will learn how opportunity costs affect those decisions.

Copyright ©2016 Pearson Education, Inc. All rights reserved.

Learning Objectives

- 2.1 Evaluate why everyone, whether poor or affluent, faces the problem of scarcity
- 2.2 Explain why the scarcity problem causes people to consider opportunity costs and trade-offs among choices
- 2.3 Discuss why obtaining increasing increments of any particular good typically entails giving up more or more units of other goods

Copyright ©2016 Pearson Education, Inc. All rights reserved.

Learning Objectives (cont'd)

- 2.4 Explain why the economy faces a trade-off between consumption goods and capital goods
- 2.5 Distinguish between absolute and comparative advantage

Copyright ©2016 Pearson Education, Inc. All rights reserved.

Chapter Outline

- 2.1 Scarcity
- 2.2 Opportunity Cost, Trade-offs, and Choices
- 2.3 The Economic Choices a Nation's People Face
- 2.4 Economic Growth, Production Possibilities, and the Trade-Off Between Present and Future
- 2.5 Specialization, Comparative Advantage, and Trade

Copyright ©2016 Pearson Education, Inc. All rights reserved.

Did You Know That …

- The overall cost of raising a child to the age of 18 averages about $300,000?
  - A person who chooses to become a parent must sacrifice consuming items when the funds could be used for child-related expenses.
  - The next-most-highly-valued alternative to raising a child is the *opportunity cost* of parenting a child.

Copyright ©2016 Pearson Education, Inc. All rights reserved.

2.1 Scarcity

- What scarcity is:
  - It is the most basic concept in all of economics.
  - It occurs when the ingredients for producing things that people desire are insufficient to satisfy all wants.
  - It means we never have enough of everything, including time, to satisfy our every desire.
  - It is a fact of life.

Copyright ©2016 Pearson Education, Inc. All rights reserved.

2.1 Scarcity (cont'd)

- What scarcity is NOT:
  - It is *not* a shortage.
  - It is *not* the same thing as poverty.

Copyright ©2016 Pearson Education, Inc. All rights reserved.

2.1 Scarcity (cont'd)

- Production
  - Any activity that results in the conversion of resources into products that can be used in consumption
- Resources or factors of production
  - Inputs that are used to produce things that people want

Copyright ©2016 Pearson Education, Inc. All rights reserved.

2.1 Scarcity (cont'd)

- Resources or factors of production
  - Land
    - Natural resources or the gifts of nature
  - Labor
    - The human resources

Copyright ©2016 Pearson Education, Inc. All rights reserved.

2.1 Scarcity (cont'd)

- Resources or factors of production
  - Physical capital
    - All manufactured resources
  - Human capital
    - Accumulated training and education of workers

Copyright ©2016 Pearson Education, Inc. All rights reserved.

2.1 Scarcity (cont'd)

- Resources or factors of production
  - Entrepreneurship
    - Person who organizes, manages, and assembles the other resources
    - Risk taker
    - Maker of basic business policy decisions

Copyright ©2016 Pearson Education, Inc. All rights reserved.

2.1 Scarcity (cont'd)

- Goods versus economic goods
  - Goods are all things from which individuals derive satisfaction or happiness.
  - Economic goods are scarce goods, for which the quantity demanded exceeds the quantity supplied at zero price.

Copyright ©2016 Pearson Education, Inc. All rights reserved.

2.1 Scarcity (cont'd)

- Services
  - Tasks that are performed for someone else
  - Can be referred to as *intangible goods*

Copyright ©2016 Pearson Education, Inc. All rights reserved.

2.1 Scarcity (cont'd)

- Remember that:
  - Scarcity occurs when the ingredients (resources) for producing things that people desire are insufficient to satisfy all *wants*.

Copyright ©2016 Pearson Education, Inc. All rights reserved.

2.1 Scarcity (cont'd)

- Needs
  - To economists, the term *need* is not definable.
- Wants
  - *Wants* are goods and services on which we place positive value.
  - People have unlimited wants.

Copyright ©2016 Pearson Education, Inc. All rights reserved.

2.2 Opportunity Cost, Trade-Offs, and Choices

- Opportunity cost
  - The highest-valued, next-best alternative that must be sacrificed to obtain something or to satisfy a want
  - The *next-highest-ranked* alternative, not all alternatives

Copyright ©2016 Pearson Education, Inc. All rights reserved.

2.2 Opportunity Cost, Trade-Offs, and Choices (cont'd)

- Questions:
  - What is the opportunity cost of attending this economics class?
  - What is the opportunity cost of attending a concert by your favorite band?
  - What is the opportunity cost of working out at the gym?

Copyright ©2016 Pearson Education, Inc. All rights reserved.

2.2 Opportunity Cost, Trade-Offs, and Choices (cont'd)

- In economics, cost is always a forgone opportunity.

Copyright ©2016 Pearson Education, Inc. All rights reserved.

Policy Example: Bankrupt Detroit Confronts the Opportunity Cost of Art

- Detroit is the largest city in U.S. history to enter into legal bankruptcy, with payments on outstanding debts at $18 billion.
  - The city's art museum owns world-renowned art pieces together valued as high as $20 billion.
  - We can conclude that the opportunity cost of keeping that art collection is a high as the amount for the city to repay its debts.

Copyright ©2016 Pearson Education, Inc. All rights reserved.

2.2 Opportunity Cost, Trade-Offs, and Choices (cont'd)

- Whenever you engage in any activity, using any resource, you are trading off the use of that resource for one or more alternative uses.
- The value of the trade-off is represented by the *opportunity cost*—that which you give up to obtain something else.

Copyright ©2016 Pearson Education, Inc. All rights reserved.

2.2 Opportunity Cost, Trade-Offs, and Choices (cont'd)

- Graphical analysis of opportunity cost
  - The production possibilities curve (PPC) represents all possible combinations of maximum outputs that could be produced, assuming a fixed amount of productive resources of a given quality.

Copyright ©2016 Pearson Education, Inc. All rights reserved.

Figure 2-1 Production Possibilities Curve for Grades in Mathematics and Economics (Trade-Offs)

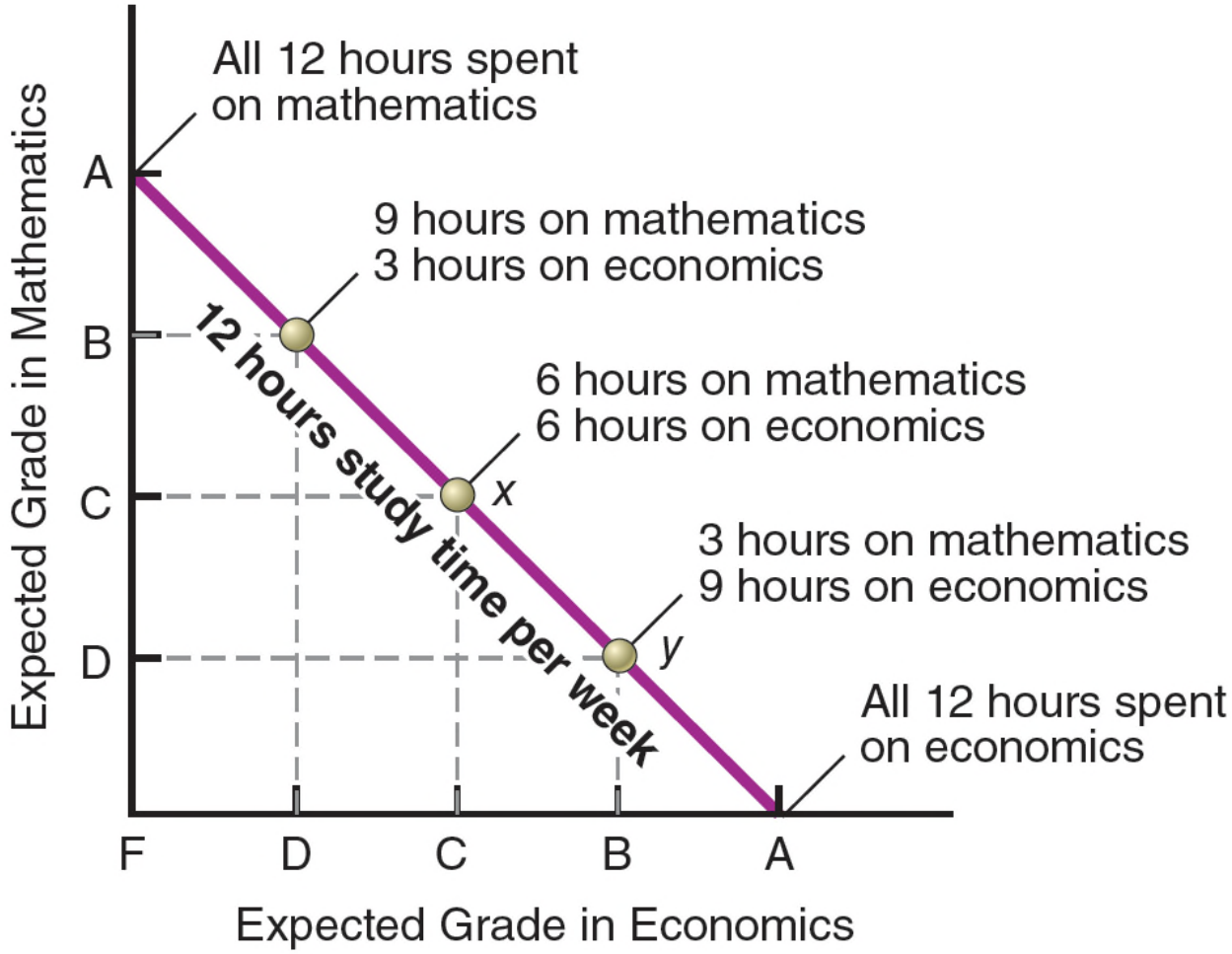

Copyright ©2016 Pearson Education, Inc. All rights reserved.

2.2 Opportunity Cost, Trade-Offs, and Choices (cont'd)

- The production possibilities curve (PPC)
  - Trade-offs: What would happen to the PPC if you were more interested in getting a higher grade in economics?
  - Holding constant total study time: What would happen to the PPC if you spent more time studying?
  - Straight-line PPC: Is it possible that the terms of the trade-off might not be constant?

Copyright ©2016 Pearson Education, Inc. All rights reserved.

International Policy Example: Is the Opportunity Cost of Homework Too High in France?

- Recently, the president of France proposed an increase in the amount of time that children spend in public school by half of a day, from four days.
- He argued that the opportunity cost of homework, which is the value of an extra day of school, was too high to justify choosing homework over the additional time in school.

Copyright ©2016 Pearson Education, Inc. All rights reserved.

2.3 The Economic Choices a Nation's People Face

- The PPC is used to demonstrate related concepts of scarcity, choice, and trade-offs:
  - At the individual level
  - At the societal level

Copyright ©2016 Pearson Education, Inc. All rights reserved.

2.3 The Economic Choices a Nation's People Face (cont'd)

- Production possibilities assumptions:
  - Resources are fully employed.
  - Production takes place over a specific time period.
  - Resources are fixed for the time period.
  - Technology does not change over the time period.

Copyright ©2016 Pearson Education, Inc. All rights reserved.

Figure 2-2 Society's Trade-Off between Tablet Devices and Smartphones, Panel (a)

Panel (a)

Combination	Smartphones (millions per year)	Tablets (millions per year)
A	50.0	0
B	48.0	10
C	45.0	20
D	40.0	30
E	33.0	40
F	22.5	50
G	0.0	60

Copyright ©2016 Pearson Education, Inc. All rights reserved.

Figure 2-2 Society's Trade-Off between Tablet Devices and Smartphones, Panel (b)

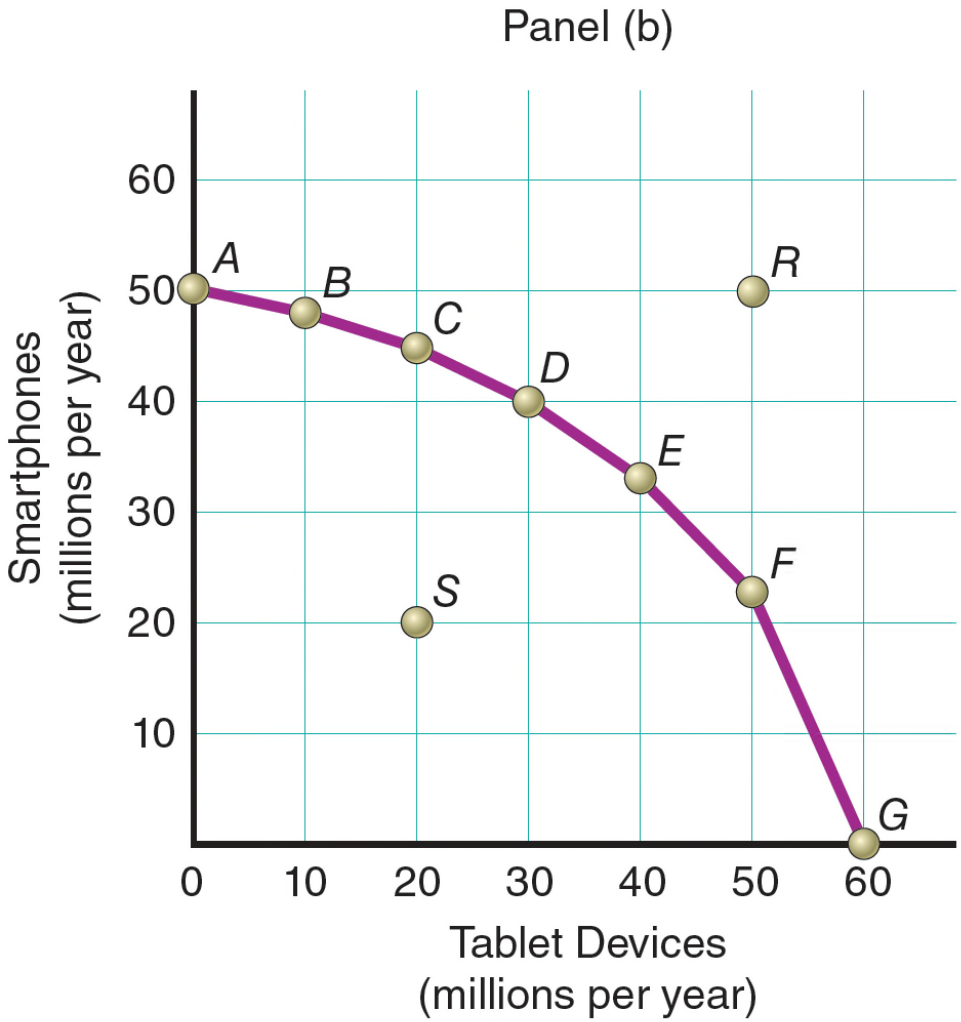

Copyright ©2016 Pearson Education, Inc. All rights reserved.

2.3 The Economic Choices a Nation's People Face (cont'd)

- Technology
  - Society's pool of applied knowledge concerning how goods and services can be produced

Copyright ©2016 Pearson Education, Inc. All rights reserved.

What If … the government attempts to raise production of all goods by redirecting more available resources to the provision of health-care services?

- Recently, some politicians argued that providing more health-care services will generate greater production of all items.
- However, with a fixed amount of resources and a given level of technology, production of other goods and services can only decrease if the provision of more health-care services is expanded.

Copyright ©2016 Pearson Education, Inc. All rights reserved.

2.3 The Economic Choices a Nation's People Face (cont'd)

- Efficiency
  - *Productive efficiency* is producing the maximum output with given technology and resources.
  - Alternatively, *efficiency* is the situation in which a given output is produced at minimum cost.

Copyright ©2016 Pearson Education, Inc. All rights reserved.

2.3 The Economic Choices a Nation's People Face (cont'd)

- Inefficient point
  - Any point below the production possibilities curve at which the use of resources is not generating the maximum possible output
- Law of increasing additional cost
  - As society attempts to produce more of a good, the opportunity cost of additional units of that good generally increases.
  - This law accounts for the bowed shape of the PPC.

Copyright ©2016 Pearson Education, Inc. All rights reserved.

Figure 2-3 The Law of Increasing Additional Cost

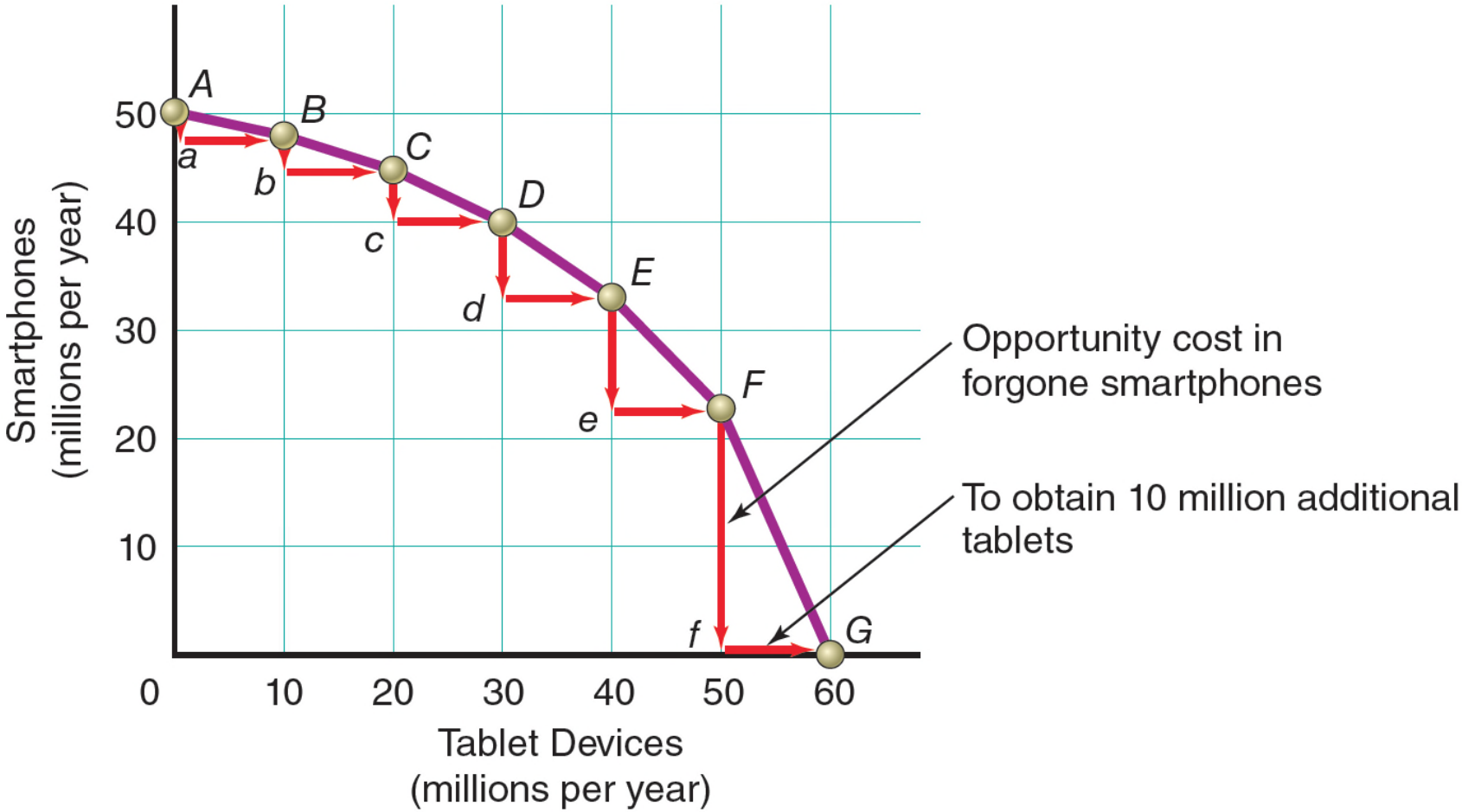

Copyright ©2016 Pearson Education, Inc. All rights reserved.

2.3 The Economic Choices a Nation's People Face (cont'd)

- Resources are not *perfectly* adaptable for alternative uses.
- In general, *the more specialized the resources, the more bowed the production possibilities curve.*

Copyright ©2016 Pearson Education, Inc. All rights reserved.

Example: The Trade-Off from Redirecting Corn to Ethanol Production

- Corn is a resource used in the production of a number of food products and the ethanol found in vehicle fuels.
- The government has required the production of more ethanol for vehicle fuels, and so, without any increase in corn production, the United States faces a trade-off in terms of a reduction in the production of food items.

Copyright ©2016 Pearson Education, Inc. All rights reserved.

2.4 Economic Growth, Production Possibilities, and the Trade-Off between Present and Future

- Economic growth
  - Increases the production possibilities of smart phones and tablet devices
  - Is illustrated by an outward shift of the production possibilities curve
  - *Over time*, it is possible to have more of everything.

Copyright ©2016 Pearson Education, Inc. All rights reserved.

Figure 2-4 Economic Growth Allows for More of Everything

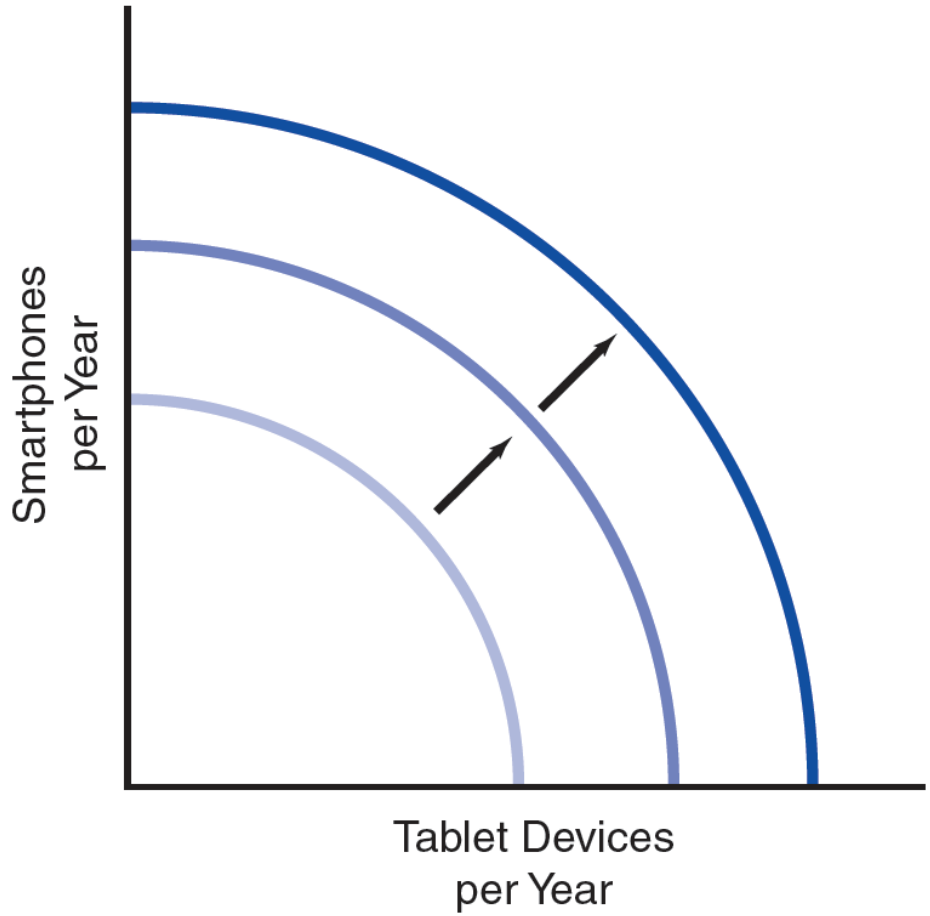

Copyright ©2016 Pearson Education, Inc. All rights reserved.

2.4 Economic Growth, Production Possibilities, and the Trade-Off between Present and Future (cont'd)

- The PPC can be used to illustrate the trade-off between *present* and *future* consumption.
- Consumption
  - The use of goods and services for personal satisfaction

Copyright ©2016 Pearson Education, Inc. All rights reserved.

2.4 Economic Growth, Production Possibilities, and the Trade-Off between Present and Future (cont'd)

- Consumer goods
  - Goods produced for personal satisfaction

- Capital goods
  - Goods used to produce other goods

Copyright ©2016 Pearson Education, Inc. All rights reserved.

Figure 2-5 Capital Goods and Growth, Panel (a)

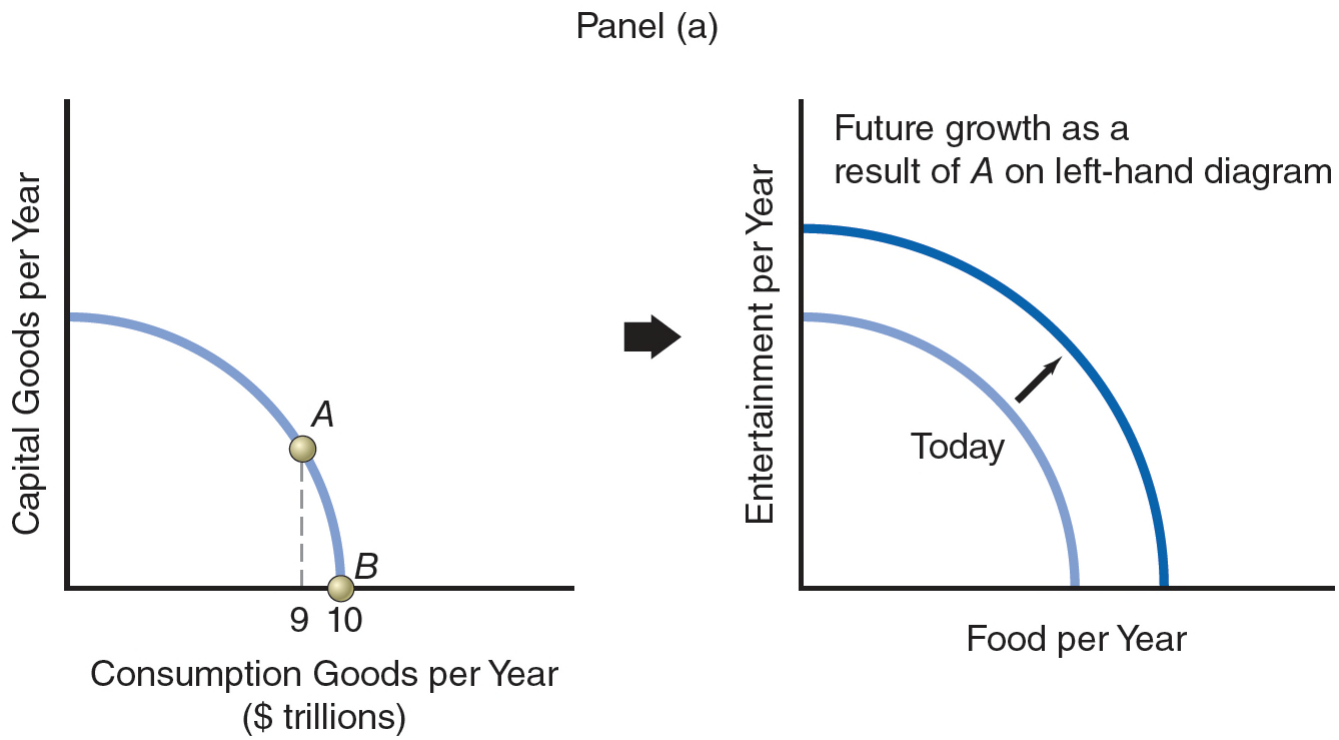

Copyright ©2016 Pearson Education, Inc. All rights reserved.

Figure 2-5 Capital Goods and Growth, Panel (b)

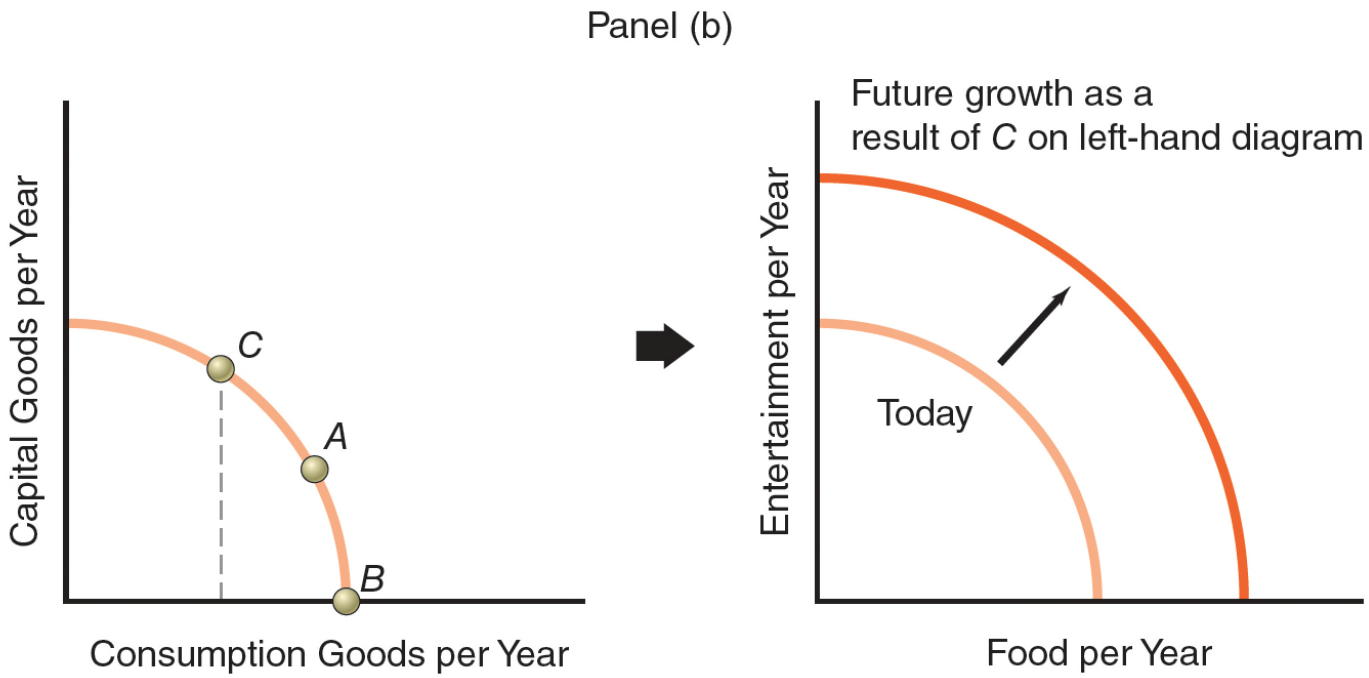

Copyright ©2016 Pearson Education, Inc. All rights reserved.

2.4 Economic Growth, Production Possibilities, and the Trade-Off between Present and Future (cont'd)

- Capital goods and growth:
  - It is possible to forgo consumption goods to produce capital goods.
  - An increase in capital goods stimulates economic growth.

Copyright ©2016 Pearson Education, Inc. All rights reserved.

2.4 Economic Growth, Production Possibilities, and the Trade-Off between Present and Future (cont'd)

- Observations:
  - An increase in capital goods at present will lead to a higher rate of economic growth in the future.
  - In the future, the economic system can produce more consumer goods.

Copyright ©2016 Pearson Education, Inc. All rights reserved.

2.5 Specialization, Comparative Advantage, and Trade

- Specialization
  - Organization of economic activity among different individuals and regions
  - Leads to greater productivity

Copyright ©2016 Pearson Education, Inc. All rights reserved.

2.5 Specialization, Comparative Advantage, and Trade (cont'd)

- Comparative advantage
  - The ability to produce a good or service at a lower *opportunity cost*
  - Is always a *relative* concept

Copyright ©2016 Pearson Education, Inc. All rights reserved.

Example: Too Sick to Call a Doc? ZocDoc and Practice Fusion Can Help

- Scheduling a doctor appointment involves an opportunity cost.
- Patients have increasingly use apps provided by ZocDoc and Practice Fusion to set up appointments with preferred or appropriate physicians.
- Those companies have a comparative advantage in handing such tasks.

Copyright ©2016 Pearson Education, Inc. All rights reserved.

2.5 Specialization, Comparative Advantage, and Trade (cont'd)

- Absolute advantage
  - The ability to produce more units of a good or service using a given quantity of labor or resource inputs
  - Equivalently, the ability to produce the same quantity of a good or service using fewer units of labor or resource inputs

Copyright ©2016 Pearson Education, Inc. All rights reserved.

2.5 Specialization, Comparative Advantage, and Trade (cont'd)

- Rational individuals choose their comparative advantage and then specialize.
- Specialization leads to division of labor.
- Adam Smith, in *The Wealth of Nations*, illustrated division of labor in pin making.

Copyright ©2016 Pearson Education, Inc. All rights reserved.

2.5 Specialization, Comparative Advantage, and Trade (cont'd)

- Division of labor
  - The segregation of resources into different specific tasks.
  - For example, in automobile production, one worker puts on bumpers, another work puts on doors, and so on.

Copyright ©2016 Pearson Education, Inc. All rights reserved.

2.5 Specialization, Comparative Advantage, and Trade (cont'd)

- Analysis of absolute advantage, comparative advantage, and specialization is applicable to individuals, groups of people, and nations.
- As a result, *interstate* trade occurs in the United States, and *international* trade occurs between nations.

Copyright ©2016 Pearson Education, Inc. All rights reserved.

2.5 Specialization, Comparative Advantage, and Trade (cont'd)

- When nations specialize where they have a comparative advantage and then trade with the rest of the world, economic efficiency improves and:
  - Output increases
  - Average standard of living rises

Copyright ©2016 Pearson Education, Inc. All rights reserved.

You Are There … Frustrated by the Opportunity Cost of Time Spent in Meetings

- The average employee spends more than three hours per week in face-to-face meetings.
- Paul Betts, a software developer at Microsoft, found that the opportunity cost of a typical meeting was about $500.
- In frustration, he developed software apps at GitHub to enable employees to engage in online chat rooms that can eliminate e-mails and face-to-face meetings.

Copyright ©2016 Pearson Education, Inc. All rights reserved.

Issues & Applications: Specialization Shifts within U.S. Marriages

- Increasingly more married women have developed a comparative advantage over their husbands in paid work.
- The increase in women's earnings power has led to a reallocation of unpaid housework from wives to husbands.

Copyright ©2016 Pearson Education, Inc. All rights reserved.

Figure 2-6 The Share of Marriages in Which Wives Earn More Than Half of the Couple's Combined Income

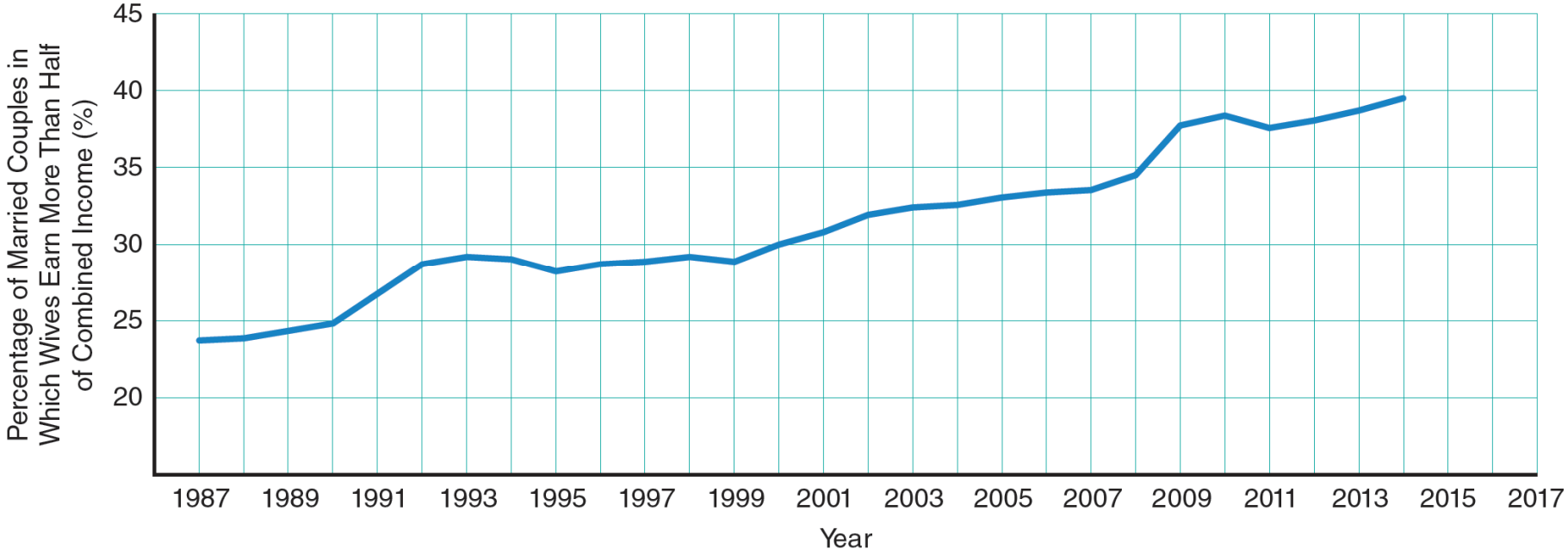

Source: Bureau of Labor Statistics; author's estimates.

Copyright ©2016 Pearson Education, Inc. All rights reserved.

Summary Discussion of Learning Objectives

- 2.1 Evaluate why everyone, whether poor or affluent, faces the problem of scarcity
  - Scarcity and poverty are not synonymous.
  - Needs are not objectively definable.
  - Wants are things on which we place a positive value.

Copyright ©2016 Pearson Education, Inc. All rights reserved.

Summary Discussion of Learning Objectives (cont'd)

- 2.2 Explain why the scarcity problem causes people to consider opportunity costs and trade-offs among choices
  - Allocating resources to producing one good means losing the opportunity to have another one.
- 2.3 Discuss why obtaining increasing increments of any particular good typically entails giving up more and more units of other goods
  - Resources are specialized.

Copyright ©2016 Pearson Education, Inc. All rights reserved.

Summary Discussion of Learning Objectives (cont'd)

- 2.4 Explain why the economy faces a trade-off between consumption goods and capital goods
  - As more resources are devoted to the production of capital goods, we can expect the rate of economic growth to increase.

Copyright ©2016 Pearson Education, Inc. All rights reserved.

Economics Today The Macro View 18th Edition Miller Solutions Manual
Full Download: http://testbanklive.com/download/economics-today-the-macro-view-18th-edition-miller-solutions-manual/

Summary Discussion of Learning Objectives (cont'd)

- 2.5 Distinguish between absolute and comparative advantage
  - One finds one's absolute advantage by producing more of a specific good than someone else who uses the same amount of resources.
  - One finds one's comparative advantage in the activity that has the lowest opportunity cost.

Copyright ©2016 Pearson Education, Inc. All rights reserved.

Full download all chapters instantly please go to Solutions Manual, Test Bank site: testbanklive.com