Section 2.1

MULTIPLE CHOICE

1.

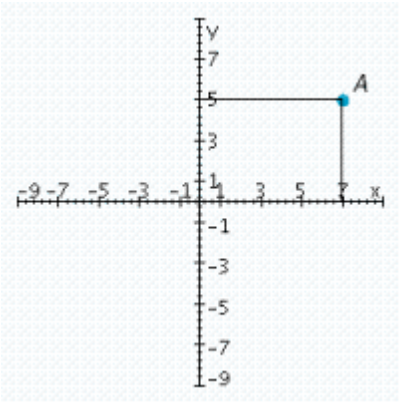

Refer to the accompanying figure and determine the coordinates of the given point and the quadrant in which it is located.

a. (7, 5); Quadrant III
b. (- 7, - 5); Quadrant IV
c. (7, 5); Quadrant I
d. (- 7, 5); Quadrant II

ANS: C PTS: 1

2.

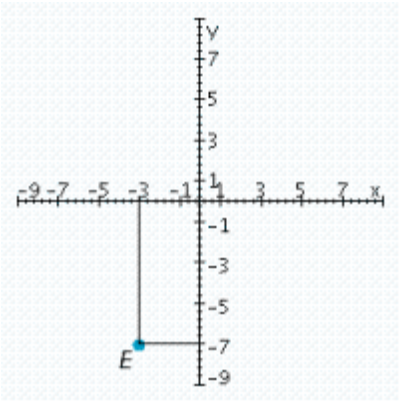

Refer to the accompanying figure and determine the coordinates of the given point and the quadrant in which it is located.

a. (- 3, 7); Quadrant II
b. (3, 7); Quadrant I
c. (- 3, - 7); Quadrant IV
d. (- 3, - 7); Quadrant III

ANS: D PTS: 1

3.

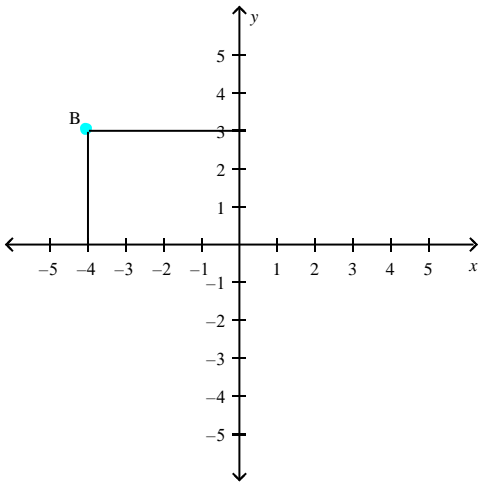

Refer to the accompanying figure and determine the coordinates of the given point and the quadrant in which it is located.

Full download all chapters instantly please go to Solutions Manual, Test Bank site: testbanklive.com

a. (4, 3); Quadrant I
b. (−4, 3); Quadrant II
c. (−4, 0); Quadrant II
d. (−4, −3); Quadrant III
e. (4, −3); Quadrant IV

ANS: B PTS: 1

4.

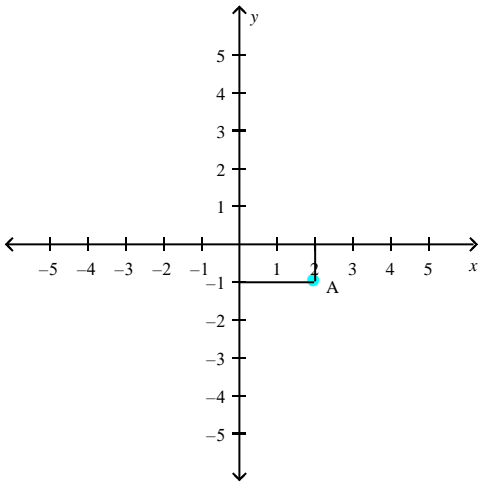

Refer to the accompanying figure and determine the coordinates of the given point and the quadrant in which it is located.

a. (2, 1); Quadrant I
b. (2, −1); Quadrant IV
c. (−2, −1); Quadrant III
d. (−2, 1); Quadrant II
e. (−2, 0); Quadrant II

ANS: B PTS: 1

5.

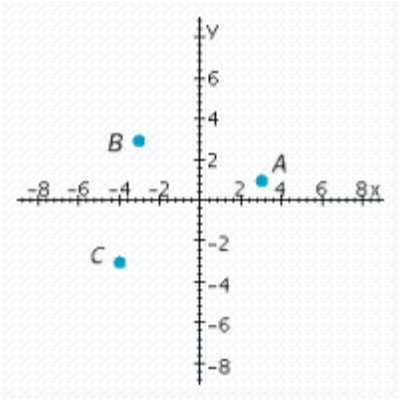

Which point has coordinates (- 3, 3)?

a. *A*
b. *C*
c. *B*

ANS: C PTS: 1

6.

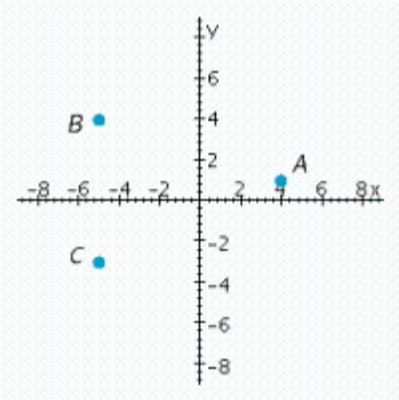

What are the coordinates of point *B*?

a. (- 5, 4)
b. (- 5, - 3)
c. (4, 1)

ANS: A PTS: 1

7.

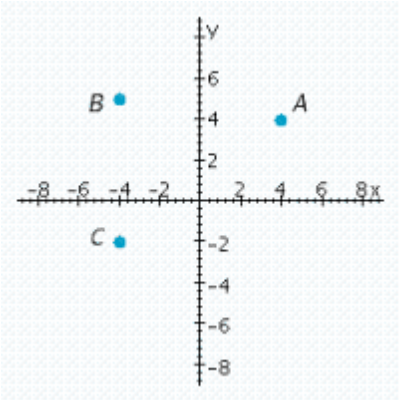

Which point has a negative *x*-coordinate and a negative *y*-coordinate?

a. *B*
b. *C*
c. *A*

ANS: B PTS: 1

8. Sketch a set of coordinate axes and plot the given point.

(- 4, 3)

a.

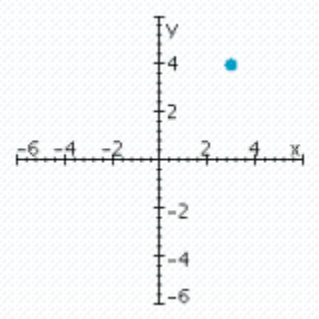

c.

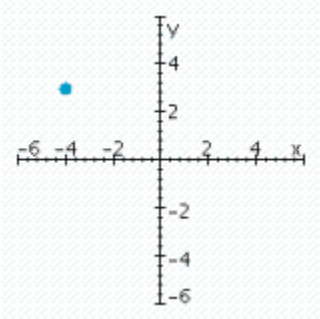

b.

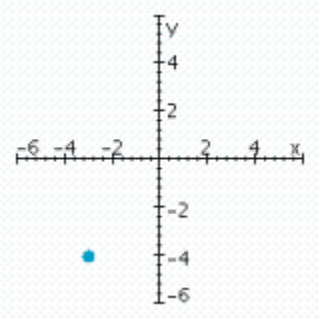

d.

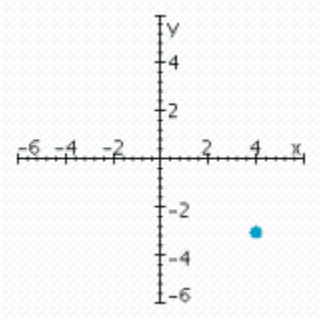

ANS: C PTS: 1

9. Sketch a set of coordinate axes and plot the given point.

(5, 5)

a.

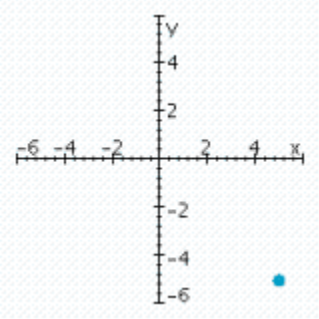

c.

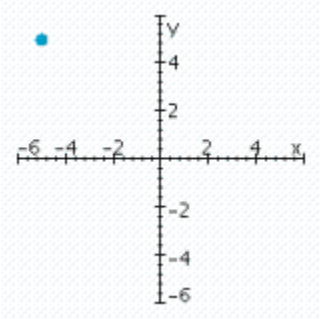

b. 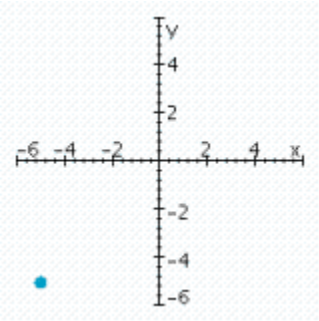

d. 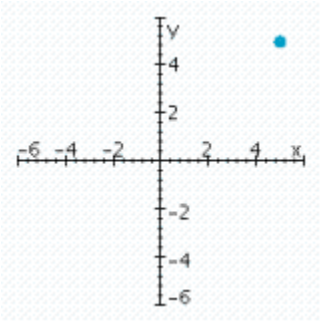

ANS: D PTS: 1

10. Sketch a set of coordinate axes and plot the given point.

$\left(-\frac{1}{2}, \frac{1}{2}\right)$

a. 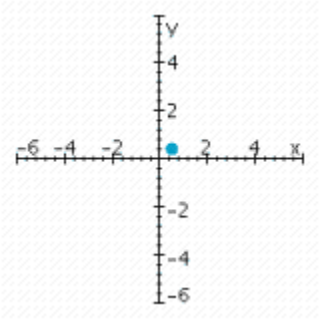

c. 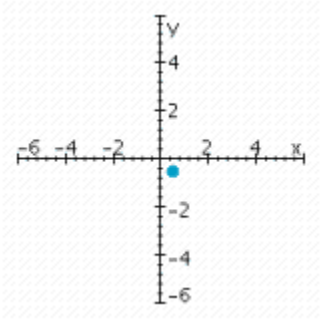

b. 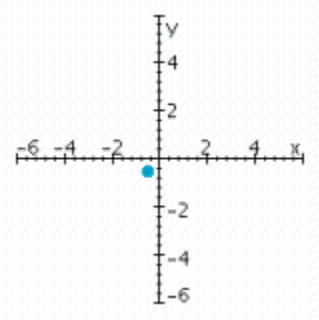

d. 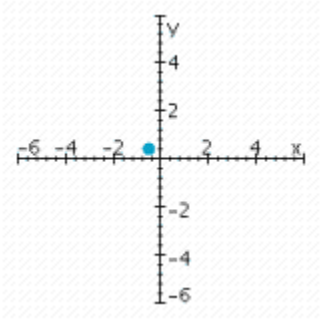

ANS: D PTS: 1

11. Sketch a set of coordinate axes and plot the given point.

(4.5, - 4.5)

a. 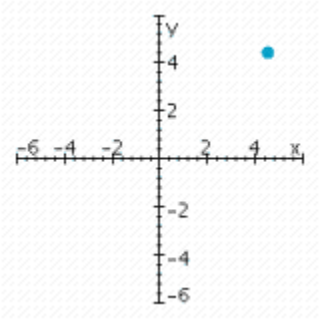

c. 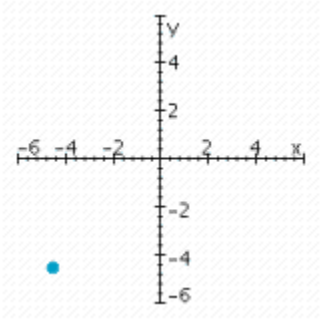

b.

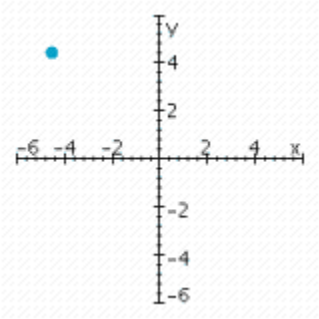

d.

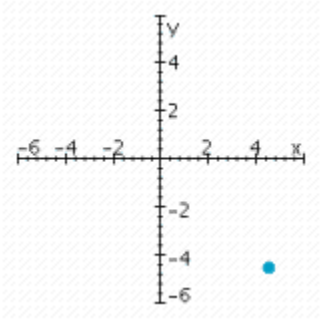

ANS: D PTS: 1

12. Sketch a set of coordinate axes and plot the given point.

$(7, -10)$

a.

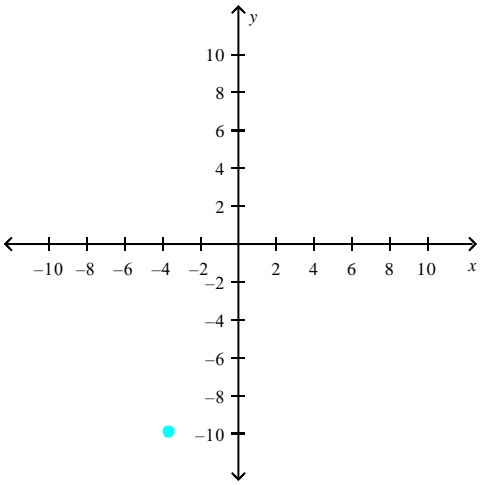

d.

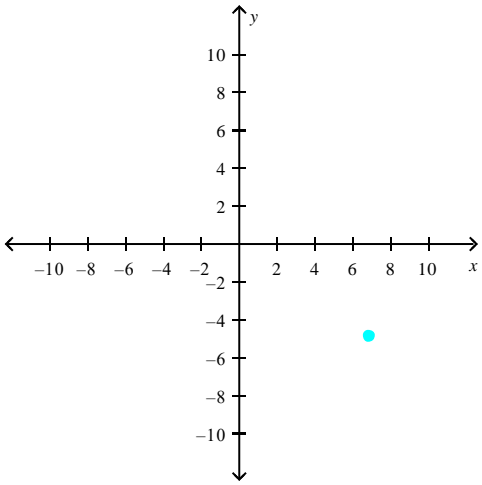

b.

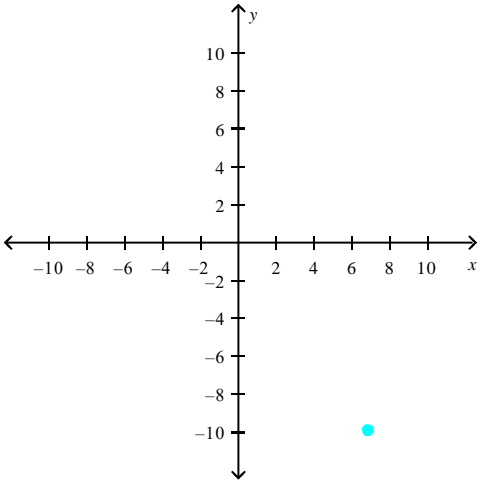

e.

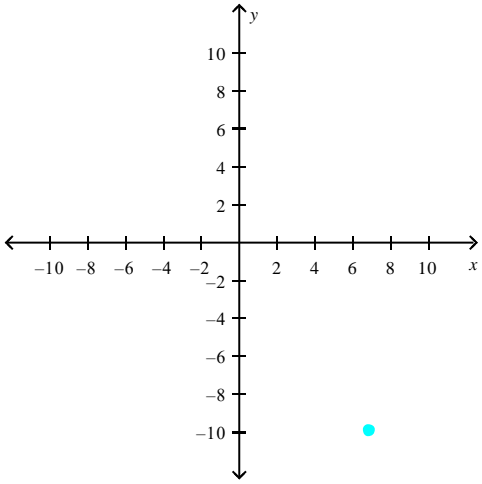

c.

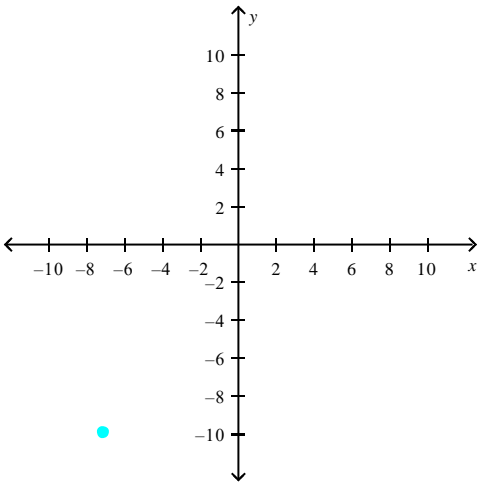

ANS: B PTS: 1

13. Sketch a set of coordinate axes and plot the given point.

$$\left(10, -\frac{3}{2}\right)$$

a.

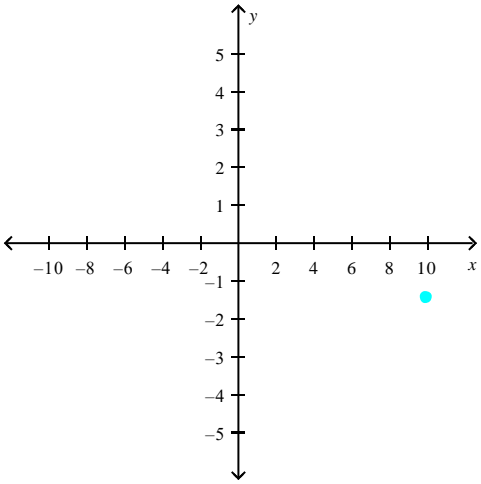

b.

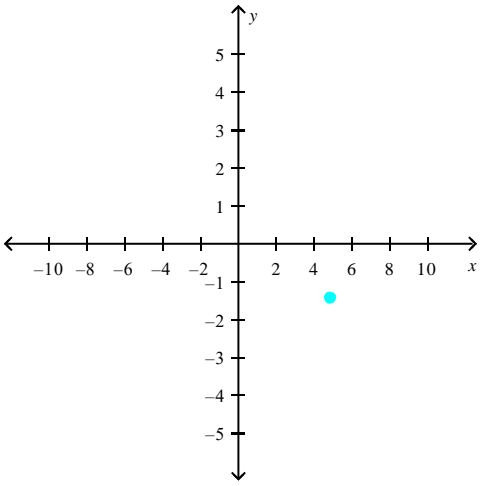

c.

d.

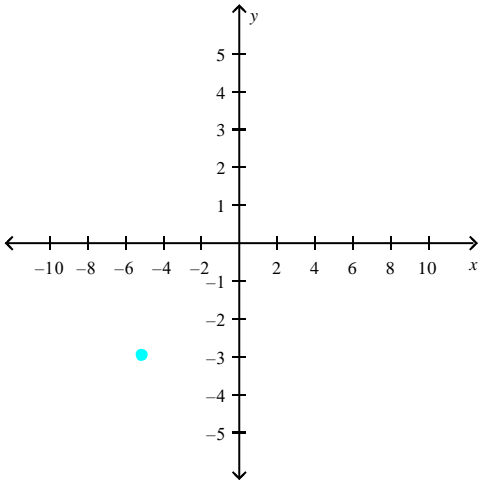

e.

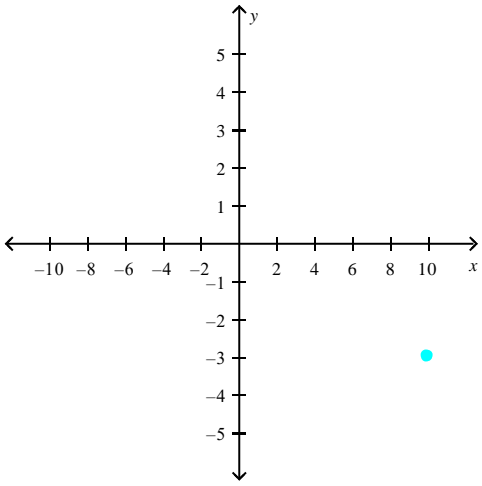

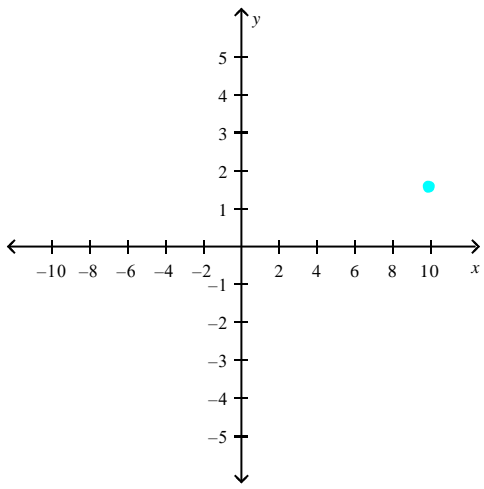

ANS: A PTS: 1

14. Find the slope of the line that passes through the given pair of points.

(− 1, 2) and (3, 4)

a. $m = -\frac{2}{1}$
b. $m = -\frac{1}{2}$
c. $m = \frac{2}{1}$
d. $m = \frac{1}{2}$

ANS: D PTS: 1

15. Find the slope of the line that passes through the given pair of points.

(2, 2) and (8, 5)

a. $-\frac{1}{2}$
b. -2
c. $\frac{10}{7}$
d. $\frac{7}{8}$
e. $\frac{1}{2}$

ANS: E PTS: 1

16. Find the slope of the line that passes through the pair of points.

$(-a + 1, b - 1)$ and $(a + 1, -b)$

a. $m = \dfrac{1 - 2b}{2a}$
b. $m = \dfrac{2b - 1}{2a}$
c. $m = \dfrac{2b}{1 - 2a}$
d. $m = \dfrac{2a}{1 - 2b}$
e. $m = \dfrac{1 - 2b}{2a + 1}$

ANS: A PTS: 1

17. Determine whether the lines through the given pairs of points are parallel.

A (2, - 3), B (- 2, - 11) and C (1, 2), D (- 1, 6)

a. The lines through the given pairs of points are not parallel.
b. The lines through the given pairs of points are parallel.

ANS: A PTS: 1

18. Determine whether the lines through the pair of points are parallel.

$A(1,3)$, $B(1,-5)$ and $C(-1,4)$, $D(-1,2)$

a. yes
b. no

ANS: A PTS: 1

19. If the line passing through the points (2, a) and (5, - 3) is parallel to the line passing through the points (4, 8) and (- 5, a + 1) , what is the value of a?

a. $a = -8$
b. $a = 4$
c. $a = -4$
d. $a = 8$

ANS: A PTS: 1

20. If the line passing through the points $(a,2)$ and $(6,7)$ is parallel to the line passing through the points $(4,8)$ and $(a+3,2)$, what is the value of a?

a. $a = 32$
b. $a = 35$
c. $a = 31$
d. $a = 34$
e. $a = 33$

ANS: C PTS: 1

Full download all chapters instantly please go to Solutions Manual, Test Bank site: testbanklive.com