College Physics 9th Edition Young Solutions Manual
Full Download: https://alibabadownload.com/product/college-physics-9th-edition-young-solutions-manual/

1

MODELS, MEASUREMENTS, AND VECTORS

Answers to Multiple-Choice Problems

1. B **2.** A **3.** C **4.** A **5.** B **6.** A **7.** B **8.** B **9.** C **10.** C **11.** D **12.** B **13.** D

Solutions to Problems

***1.1. Set Up:** We know the following equalities: $1\text{ mg} = 10^{-3}\text{ g}$; $1\,\mu\text{g} = 10^{-6}\text{ g}$; $1\text{ kilohms} = 1000\text{ ohms}$; and $1\text{ milliamp} = 10^{-3}\text{ amp}$.

Solve: In each case multiply the quantity to be converted by unity, expressed in different units. Construct an expression for unity so that the units to be changed cancel and we are left with the new desired units.

(a) $(2400\text{ mg/day})\left(\dfrac{10^{-3}\text{ g}}{1\text{ mg}}\right) = 2.40\text{ g/day}\sqrt{b^2 - 4ac}$

(b) $(120\,\mu\text{g/day})\left(\dfrac{10^{-6}\text{ g}}{1\,\mu g}\right) = 1.20\times10^{-4}\text{ g/day}$

(c) $(500\text{ mg/day})\left(\dfrac{10^{-3}\text{ g}}{1\text{ mg}}\right) = 0.500\text{ g/day}$

(d) $(1500\text{ ohms})\left(\dfrac{1\text{ kilohm}}{10^{3}\text{ ohms}}\right) = 1.50\text{ kilohms}$

(e) $(0.020\text{ amp}) = \left(\dfrac{1\text{ milliamp}}{10^{-3}\text{ amp}}\right) = 20\text{ milliamps}$

Reflect: In each case, the number representing the quantity is larger when expressed in the smaller unit. For example, it takes more milligrams to express a mass than to express the mass in grams.

1.2. Set Up: From the meaning of the metric prefixes we know: $1\text{ megaohm} = 1\text{ M}\Omega = 10^{6}\text{ ohms}$; $1\text{ picofarad} = 1\text{ pf} = 10^{-12}\text{ farad}$; $1\text{ gigameter} = 1\text{ Gm} = 10^{9}\text{ m}$; $1\text{ nanometer} = 1\text{ nm} = 10^{-9}\text{ m}$; and $1\text{ femtometer} = 1\text{ fm} = 10^{-15}\text{ m}$.

Solve: (a) $(7.85\text{ megohms})\left(\dfrac{10^{6}\text{ ohms}}{1\text{ megaohm}}\right) = 7.85\times10^{6}\text{ ohms}$

(b) $(5\text{ picofarads})\left(\dfrac{10^{-12}\text{ farad}}{1\text{ picofarad}}\right) = 5\times10^{-12}\text{ picofarad}$

© Copyright 2012 Pearson Education, Inc. All rights reserved. This material is protected under all copyright laws as they currently exist. No portion of this material may be reproduced, in any form or by any means, without permission in writing from the publisher.

This sample only, Download all chapters at: AlibabaDownload.com

(c) $(3.00\times10^{8}\text{ m/s})\left(\dfrac{1\text{ gigameter}}{10^{9}\text{ m}}\right)=0.300\text{ gigameter/s}$

(d) $(400\text{ nm})\left(\dfrac{10^{-9}\text{ meter}}{1\text{ nm}}\right)=4.00\times10^{-7}\text{ meter};\ \ (700\text{ nm})\left(\dfrac{10^{-9}\text{ meter}}{1\text{ nm}}\right)=7.00\times10^{-7}\text{ meter}$

(e) $(2\text{ femtometer})\left(\dfrac{10^{-15}\text{ meter}}{1\text{ femtometer}}\right)=2\times10^{-15}\text{ meter}$

1.3. Set Up: We know the equalities: $1\text{ mg}=10^{-3}\text{ g},\ 1\ \mu\text{g}=10^{-6}\text{ g},$ and $1\text{ kg}=10^{3}\text{ g}.$

Solve: (a) $(410\text{ mg/day})\left(\dfrac{10^{-3}\text{ g}}{1\text{ mg}}\right)\left(\dfrac{1\ \mu\text{g}}{10^{-6}\text{ g}}\right)=4.10\times10^{5}\ \mu\text{g/day}$

(b) $(12\text{ mg/kg})(75\text{ kg})=(900\text{ mg})\left(\dfrac{10^{-3}\text{ g}}{1\text{ mg}}\right)=0.900\text{ g}$

(c) The mass of each tablet is

$$(2.0\text{ mg})\left(\frac{10^{-3}\text{ g}}{1\text{ mg}}\right)=2.0\times10^{-3}\text{ g}.$$

The number of tablets required each day is the number of grams recommended per day divided by the number of grams per tablet:

$$\frac{0.0030\text{ g/day}}{2.0\times10^{-3}\text{ g/tablet}}=1.5\text{ tablet/day}.$$

Take 2 tablets each day.

(d) $(0.000070\text{ g/day})\left(\dfrac{1\text{ mg}}{10^{-3}\text{ g}}\right)=0.070\text{ mg/day}$

1.4. Set Up: In part (a), we need to solve an equation of the form

$$\left(\frac{2.54\text{ cm}}{1.00\text{ in.}}\right)x(1.0\text{ mi})=y,$$

where x is a series of conversion equalities and y is the unknown number of kilometers. For part (b), we must prove $(1.00\text{ mL})x=1.00\text{ cm}^3$ using the equalities $1\text{ L}=1000\text{ cm}^3$ and $10^3\text{ mL}=1\text{ L}.$ Part (c) requires the application of the equality $1\text{ mL}=1\text{ cm}^3.$

Solve: (a) $\left[\left(\dfrac{2.54\text{ cm}}{1.00\text{ in.}}\right)\left(\dfrac{12.0\text{ in.}}{1.00\text{ ft}}\right)\left(\dfrac{5280\text{ ft}}{1.00\text{ mi}}\right)\right](1.00\text{ mi})\left[\left(\dfrac{1.00\text{ m}}{100\text{ cm}}\right)\left(\dfrac{1.00\text{ km}}{10^{3}\text{ m}}\right)\right]=y;\ \ y=1.61\text{ km}$

(b) $(1.00\text{ mL})\left(\dfrac{1.00\text{ L}}{10^{3}\text{ mL}}\right)\left(\dfrac{1000\text{ cm}^3}{1.00\text{ L}}\right)=1.00\text{ cm}^3$

(c) $(1.00\text{ L})\left(\dfrac{10^{3}\text{ mL}}{1.00\text{ L}}\right)\left(\dfrac{1.00\text{ cm}^3}{1.00\text{ mL}}\right)=1000\text{ cm}^3$

***1.5. Set Up:** We need to apply the following conversion equalities: $1000\text{ g}=1.00\text{ kg},\ 100\text{ cm}=1.00\text{ m},$ and $1.00\text{ L}=1000\text{ cm}^3.$

Solve: (a) $(1.00\text{ g/cm}^3)\left(\dfrac{1.00\text{ kg}}{1000\text{ g}}\right)\left(\dfrac{100\text{ cm}}{1.00\text{ m}}\right)^{3}=1000\text{ kg/m}^3$

© Copyright 2012 Pearson Education, Inc. All rights reserved. This material is protected under all copyright laws as they currently exist. No portion of this material may be reproduced, in any form or by any means, without permission in writing from the publisher.

(b) $(1050\ \text{kg/m}^3)\left(\dfrac{1000\ \text{g}}{1.00\ \text{kg}}\right)\left(\dfrac{1.00\ \text{m}}{1000\ \text{cm}}\right)^3 = 1.05\ \text{g/cm}^3$

(c) $(1.00\ \text{L})\left(\dfrac{1000\ \text{cm}^3}{1.00\ \text{L}}\right)\left(\dfrac{1.00\ \text{g}}{1.00\ \text{cm}^3}\right)\left(\dfrac{1.00\ \text{kg}}{1000\ \text{g}}\right) = 1.00\ \text{kg};\quad (1.00\ \text{kg})\left(\dfrac{2.205\ \text{lb}}{1.00\ \text{kg}}\right) = 2.20\ \text{lb}$

Reflect: We could express the density of water as 1.00 kg/L.

1.6. Set Up: From the appendices we find the conversion from kilometers into miles, and the radius and period of the earth's orbit: $1\ \text{km} = 0.6214\ \text{mi}$; $r = 1.50\times10^{11}\ \text{m}$; $T = 365.3$ days. Since the earth's orbit is nearly circular, its circumference is $C = 2\pi r$.

Solve:

$$\text{speed} = \frac{\text{distance}}{\text{time}}$$

$$= \left(\frac{2\pi(1.50\times10^{11}\ \text{m})}{365.3\ \text{days}}\right)\left(\frac{1\ \text{day}}{24\ \text{h}}\right)\left(\frac{1\ \text{h}}{3600\ \text{s}}\right) = 2.99\times10^4\ \text{m/s}$$

$$= \left(\frac{2\pi(1.50\times10^{11}\ \text{m})}{365.3\ \text{days}}\right)\left(\frac{1\ \text{day}}{24\ \text{h}}\right)\left(\frac{1\ \text{km}}{1000\ \text{m}}\right) = \underline{1.07}5\times10^5\ \text{km/h} = 1.08\times10^5\ \text{km/h}$$

$$= (\underline{1.07}5\times10^5\ \text{km/h})\left(\frac{0.6214\ \text{mi}}{1\ \text{km}}\right) = 6.68\times10^4\ \text{mi/h}$$

Reflect: To minimize rounding errors, we should avoid rounding in intermediate calculations: this is why we used $\underline{1.07}5\times10^5$ km/h rather than 1.08×10^5 km/h to calculate our final answer. The significant digits are underlined.

1.7. Set Up: The speed of light is $v = 3.00\times10^8$ m/s; $1\ \text{ft} = 0.3048\ \text{m}$; $1\ \text{s} = 10^9$ ns; $t = d/v$.

Solve: $t = \dfrac{0.3048\ \text{m}}{3.00\times10^8\ \text{m/s}} = 1.02\times10^{-9}\ \text{s} = 1.02\ \text{ns}$

Reflect: In 1.00 s light travels $3.00\times10^8\ \text{m} = 3.00\times10^5\ \text{km} = 1.86\times10^5\ \text{mi}$.

1.8. Set Up: We know: $1\ \text{in} = 2.54\ \text{cm}$; $1\ \text{cm} = 10^{-2}\ \text{m}$; and $1\ \text{mm} = 10^{-3}\ \text{m}$.

Solve: (a) $\left(\frac{3}{8}\text{in.}\right)\left(\dfrac{2.54\ \text{cm}}{1\ \text{in.}}\right)\left(\dfrac{10^{-2}\ \text{m}}{1\ \text{cm}}\right)\left(\dfrac{1\ \text{mm}}{10^{-3}\ \text{m}}\right) = 9.5\ \text{mm}$

(b) $(12\ \text{mm})\left(\dfrac{10^{-3}\ \text{m}}{1\ \text{mm}}\right)\left(\dfrac{1\ \text{cm}}{10^{-2}\ \text{m}}\right)\left(\dfrac{1\ \text{in.}}{2.54\ \text{cm}}\right) = 0.47\ \text{in.}$

(c) Express and compare the English wrench sizes as decimal values: $\frac{3}{8}'' = 0.375$ in., $\frac{4}{8}'' = 0.500$ in., and $\frac{5}{8}'' = 0.625$ in. The $\frac{1}{2}$-inch wrench is closest to 12 mm.

***1.9. Set Up:** We apply the equalities of $1\ \text{km} = 0.6214\ \text{mi}$ and $1\ \text{gal} = 3.788\ \text{L}$.

Solve: $(37.5\ \text{mi/gal})\left(\dfrac{1\ \text{km}}{0.6214\ \text{mi}}\right)\left(\dfrac{1\ \text{gal}}{3.788\ \text{L}}\right) = 15.9\ \text{km/L}$

Reflect: Note how the unit conversion strategy, of cancellation of units, automatically tells us whether to multiply or divide by the conversion factor.

1.10. Set Up: Apply the given conversion factors, $1\ \text{furlong} = 0.1250\ \text{mi}$ and $1\ \text{fortnight} = 14$ days, along with $1\ \text{day} = 24\ \text{h}$.

© Copyright 2012 Pearson Education, Inc. All rights reserved. This material is protected under all copyright laws as they currently exist. No portion of this material may be reproduced, in any form or by any means, without permission in writing from the publisher.

Solve: $(180{,}000 \text{ furlongs/fortnight})\left(\frac{0.125 \text{ mi}}{1 \text{ furlong}}\right)\left(\frac{1 \text{ fortnight}}{14 \text{ days}}\right)\left(\frac{1 \text{ day}}{24 \text{ h}}\right) = 67 \text{ mi/h}$

1.11. Set Up: We know: $1 \text{ euro} = \$1.25$; and $1 \text{ gal} = 3.788 \text{ L}$.

Solve: $(1.35 \text{ euros/L})\left(\frac{\$1.25}{1 \text{ euro}}\right)\left(\frac{3.788 \text{ L}}{1 \text{ gal}}\right) = \$6.39$ per gallon. Currently, in 2005, gasoline in the U.S. costs about \$2 per gallon so the price in Europe is about three times higher.

1.12. Set Up: From Appendix A, the volume V of a sphere is given in terms of its radius as $V = \frac{4}{3}\pi r^3$ while its surface area A is given as $A = 4\pi r^2$. Also, by definition, the radius is one-half the diameter or $r = d/2 = 1.0\ \mu\text{m}$. Finally, the necessary equalities for this problem are: $1\ \mu\text{m} = 10^{-6}$ m; $1 \text{ cm} = 10^{-2}$ m; and $1 \text{ mm} = 10^{-3}$ m.

Solve: $V = \frac{4}{3}\pi r^3 = \frac{4}{3}\pi(1.0\ \mu\text{m})^3\left(\frac{10^{-6} \text{ m}}{1\ \mu\text{m}}\right)^3\left(\frac{1 \text{ cm}}{10^{-2} \text{ m}}\right)^3 = 4.2\times10^{-12} \text{ cm}^3$

and

$$A = 4\pi r^2 = 4\pi(1.0\ \mu\text{m})^2\left(\frac{10^{-6} \text{ m}}{1\ \mu\text{m}}\right)^2\left(\frac{1 \text{ mm}}{10^{-3} \text{ m}}\right)^2 = 1.3\times10^{-5} \text{ mm}^2$$

***1.13. Set Up:** We apply the basic time relations of $1 \text{ h} = 60 \text{ min}$ and $1 \text{ min} = 60 \text{ s}$ in part (a) and use the result of (a) in part (b). Similarly, apply the result of part (b) in solving part (c).

Solve: (a) $(1 \text{ h})\left(\frac{60 \text{ min}}{1 \text{ h}}\right)\left(\frac{60 \text{ s}}{1 \text{ min}}\right) = 3600 \text{ s}$

(b) $(24 \text{ h/day})\left[(3600 \text{ s})/(1 \text{ h})\right] = 86.4\times10^3 \text{ s/day}$

(c) $(365 \text{ day/yr})[(86.4\times10^3 \text{ s})/(1 \text{ day})] = 31{,}536{,}000 \text{ s/yr} = 3.15\times10^7 \text{ s/yr}$

1.14. Set Up: (a) The appropriate equalities required are: $1 \text{ mi} = 1609 \text{ m}$; $1 \text{ h} = 3600 \text{ s}$; $1 \text{ mph} = 0.4470 \text{ m/s}$; $1 \text{ ft} = 0.3048 \text{ m}$; and $1 \text{ mi} = 5280 \text{ ft}$.

Solve: (a) $(3.00\times10^8 \text{ m/s})\left(\frac{1 \text{ mi}}{1609 \text{ m}}\right) = 1.86\times10^5 \text{ mi/s}$;

$$(3.00\times10^8 \text{ m/s})\left(\frac{1 \text{ mi}}{1609 \text{ m}}\right)\left(\frac{3600 \text{ s}}{1 \text{ h}}\right) = 6.71\times10^8 \text{ mph}$$

(b) $(1100 \text{ ft/s})\left(\frac{0.3048 \text{ m}}{1 \text{ ft}}\right) = 335 \text{ m/s}$; $(1100 \text{ ft/s})\left(\frac{1 \text{ mi}}{5280 \text{ ft}}\right)\left(\frac{3600 \text{ s}}{1 \text{ h}}\right) = 750 \text{ mph}$

(c) $(60 \text{ mi/h})\left(\frac{5280 \text{ ft}}{1 \text{ mi}}\right)\left(\frac{1 \text{ h}}{3600\text{s}}\right) = 88 \text{ ft/s}$

(d) $(9.8 \text{ m/s}^2)\left(\frac{1 \text{ ft}}{0.3048 \text{ m}}\right) = 32 \text{ ft/s}^2$

1.15. Set Up: In each case, round the last significant figure.
Solve: (a) 3.14, 3.1416, 3.1415927 **(b)** 2.72, 2.7183, 2.7182818 **(c)** 3.61, 3.6056, 3.6055513
Reflect: All of these representations of the quantities are imprecise, but become more precise as additional significant figures are retained.

1.16. Set Up: Use a calculator to calculate the decimal equivalent of each fraction and then round the numeral to the specified number of significant figures. Compare to π rounded to the same number of significant figures.

© Copyright 2012 Pearson Education, Inc. All rights reserved. This material is protected under all copyright laws as they currently exist. No portion of this material may be reproduced, in any form or by any means, without permission in writing from the publisher.

Solve: (a) 3.14286 **(b)** 3.14159 **(c)** The exact value of π rounded to six significant figures is 3.14159. Since the fraction 22/7 differs in the fourth significant figure, it is accurate to only three significant figures. The fraction 355/113 and π agree when expressed to six figures and thus agree to this precision.

***1.17. Set Up:** Calculate the trig function with the maximum and minimum possible values of the angle.

Solve: (a) $\cos 3.5^\circ = 0.9981$ and $\cos 4.5^\circ = 0.9969$, so the range is 0.9969 to 0.9981.

(b) $\sin 3.5^\circ = 0.061$ and $\sin 4.5^\circ = 0.078$, so the range is 0.061 to 0.078.

(c) $\tan 3.5^\circ = 0.061$ and $\tan 4.5^\circ = 0.079$, so the range is 0.061 to 0.079.

1.18. Set Up: We know the relations: $\text{mass} = \text{density} \times \text{volume}$; g and $1.00\ \text{L} = 1.00\times10^3\ \text{cm}^3$.

Solve: ***Water*** $m = (1.00\ \text{g/cm}^3)(1.00\times10^3\ \text{cm}^3) = 1.00\times10^3\ \text{g}$;

Blood: $m = (1.05\ \text{g/cm}^3)(1.00\times10^3\ \text{cm}^3) = 1.05\times10^3\ \text{g}$;

Seawater: $m = (1.03\ \text{g/cm}^3)(1.00\times10^3\ \text{cm}^3) = 1.03\times10^3\ \text{g}$.

***1.19. Set Up:** We are given the relation density = mass/volume = m/V where $V = \frac{4}{3}\pi r^3$ for a sphere. From Appendix F, the earth has mass of $m = 5.97\times10^{24}$ kg and a radius of $r = 6.38\times10^6$ m whereas for the sun at the end of its lifetime, $m = 1.99\times10^{30}$ kg and r = 7500 km = 7.5×10^6 m. The star possesses a radius of r = 10 km = 1.0×10^4 m and a mass of $m = 1.99\times10^{30}$ kg.

Solve: (a) The earth has volume $V = \frac{4}{3}\pi r^3 = \frac{4}{3}\pi(6.38\times10^6\ \text{m})^3 = 1.088\times10^{21}\ \text{m}^3$.

$$\text{density} = \frac{m}{V} = \frac{5.97\times10^{24}\ \text{kg}}{1.088\times10^{21}\ \text{m}^3} = (5.49\times10^3\ \text{kg/m}^3)\left(\frac{10^3\ \text{g}}{1\ \text{kg}}\right)\left(\frac{1\ \text{m}}{10^2\ \text{cm}}\right)^3 = 5.49\ \text{g/cm}^3$$

(b) $V = \frac{4}{3}\pi r^3 = \frac{4}{3}\pi(7.5\times10^6\ \text{m})^3 = 1.77\times10^{21}\ \text{m}^3$

$$\text{density} = \frac{m}{V} = \frac{1.99\times10^{30}\ \text{kg}}{1.77\times10^{21}\ \text{m}^3} = (1.1\times10^9\ \text{kg/m}^3)\left(\frac{1\ \text{g/cm}^3}{1000\ \text{kg/m}^3}\right) = 1.1\times10^6\ \text{g/cm}^3$$

(c) $V = \frac{4}{3}\pi r^3 = \frac{4}{3}\pi(1.0\times10^4\ \text{m})^3 = 4.19\times10^{12}\ \text{m}^3$

$$\text{density} = \frac{m}{V} = \frac{1.99\times10^{30}\ \text{kg}}{4.19\times10^{12}\ \text{m}^3} = (4.7\times10^{17}\ \text{kg/m}^3)\left(\frac{1\ \text{g/cm}^3}{1000\ \text{kg/m}^3}\right) = 4.7\times10^{14}\ \text{g/cm}^3$$

Reflect: For a fixed mass, the density scales as $1/r^3$. Thus, the answer to (c) can also be obtained from (b) as

$$(1.1\times10^6\ \text{g/cm}^3)\left(\frac{7.50\times10^6\ \text{m}}{1.0\times10^4\ \text{m}}\right)^3 = 4.7\times10^{14}\ \text{g/cm}^3.$$

1.20. Set Up: To calculate the densities, we need to find the spherical volume, $V = \frac{4}{3}\pi r^3$, and the mass of the atom or nucleus as the sum of the masses of its constituent particles. For the atom, $m = 2(m_\text{p} + m_\text{n} + m_\text{e})$ while for the nucleus $m = 2(m_\text{p} + m_\text{n})$. We thus need mass data from Appendix F: $m_\text{p} = 1.673\times10^{-27}$ kg; $m_\text{n} = 1.675\times10^{-27}$ kg; and $m_\text{e} = 9.109\times10^{-31}$ kg. The unit conversion factor $1\ \text{g/cm}^3 = 1000\ \text{kg/m}^3$ is also needed.

Solve: (a) Given $r = 0.050\ \text{nm} = 0.050\times10^{-9}\ \text{m}$, $V = \frac{4}{3}\pi r^3 = \frac{4}{3}\pi(0.050\times10^{-9}\ \text{m})^3 = 5.24\times10^{-31}\ \text{m}^3$.

$m = 2(m_\text{p} + m_\text{n} + m_\text{e}) = 6.70\times10^{-27}$ kg

$$\text{density} = \frac{m}{V} = \frac{6.70\times10^{-27}\ \text{kg}}{5.24\times10^{-31}\ \text{m}^3} = 1.3\times10^4\ \text{kg/m}^3 = 13\ \text{g/cm}^3$$

© Copyright 2012 Pearson Education, Inc. All rights reserved. This material is protected under all copyright laws as they currently exist. No portion of this material may be reproduced, in any form or by any means, without permission in writing from the publisher.

The density of the helium atom is 13 times larger than the density of pure water.

(b) Given $r = 1.0 \text{ fm} = 1.0\times10^{-15} \text{ m}$, $V = \frac{4}{3}\pi r^3 = \frac{4}{3}\pi(1.0\times10^{-15} \text{ m})^3 = 4.19\times10^{-45} \text{ m}^3$.

$$m = 2(m_p + m_n) = 6.70\times10^{-27} \text{ kg}$$

$$\text{density} = \frac{m}{V} = \frac{6.70\times10^{-27} \text{ kg}}{4.19\times10^{-45} \text{ m}^3} = 1.6\times10^{18} \text{ kg/m}^3 = 1.6\times10^{15} \text{ g/cm}^3$$

In Problem 1.19 we found the density of a neutron star to be $4.7\times10^{14} \text{ g/cm}^3$. By comparison, the density of the helium nucleus is 3 times larger than the density of a neutron star.

1.21. Set Up: We know the density and mass; thus we can find the volume using the relation density = mass/volume = *m/V* and the given data, $\text{density} = 19.5 \text{ g/cm}^3$ and $m_{\text{critical}} = 60.0 \text{ kg}$. The radius is then found from the volume equation for a sphere, $V = \frac{4}{3}\pi r^3$, and the result for volume.

Solve: $V = m_{\text{critical}}/\text{density} = \left(\frac{60.0 \text{ kg}}{19.5 \text{ g/cm}^3}\right)\left(\frac{1000 \text{ g}}{1.0 \text{ kg}}\right) = 3080 \text{ cm}^3$

$$r = \sqrt[3]{\frac{3V}{4\pi}} = \sqrt[3]{\frac{3}{4\pi}(3080 \text{ cm}^3)} = 9.0 \text{ cm}$$

1.22. Set Up: From Appendix A, a thin spherical shell has volume $V = At$, where $A = 4\pi r^2$ is the surface area of the shell and t is its thickness. We are given $r = 1.0\,\mu\text{m} = 1.0\times10^{-6} \text{ m}$ and $t = 50.0 \text{ nm} = 50.0\times10^{-9} \text{ m}$, and we know the unit conversions $1 \text{ m}^3 = 10^6 \text{ cm}^3$ and $1 \text{ mg} = 10^{-3} \text{ g}$.

Solve: $V = 4\pi r^2 t = 4\pi(1.0\times10^{-6} \text{ m})^2(50.0\times10^{-9} \text{ m}) = 6.28\times10^{-19} \text{ m}^3 = 6.28\times10^{-13} \text{ cm}^3$

$$\text{mass} = (\text{density})(\text{volume}) = (1.0 \text{ g/cm}^3)(6.28\times10^{-13} \text{ cm}^3) = 6.28\times10^{-13} \text{ g} = 6.28\times10^{-10} \text{ mg}$$

***1.23. Set Up:** The mass can be calculated as the product of the density and volume. The volume of the washer is the volume V_d of a solid disk of radius r_d minus the volume V_h of the disk-shaped hole of radius r_h. In general, the volume of a disk of radius *r* and thickness *t* is $\pi r^2 t$. We also need to apply the unit conversions $1 \text{ m}^3 = 10^6 \text{ cm}^3$ and $1 \text{ g/cm}^3 = 10^3 \text{ kg/m}^3$.

Solve: The volume of the washer is:

$$V = V_d - V_h = \pi(r_d{}^2 - r_h{}^2)t = \pi[(2.25 \text{ cm})^2 - (0.625 \text{ cm})^2](0.150 \text{ cm}) = 2.20 \text{ cm}^3$$

The density of the washer material is $8600 \text{ kg/m}^3[(1 \text{ g/cm}^3)/(10^3 \text{ kg/m}^3)] = 8.60 \text{ g/cm}^3$. Finally, the mass of the washer is: $\text{mass} = (\text{density})(\text{volume}) = (8.60 \text{ g/cm}^3)(2.20 \text{ cm}^3) = 18.9 \text{ g}$.

Reflect: This mass corresponds to a weight of about 0.7 oz, a reasonable value for a washer.

1.24. Set Up: The world population when this solution is being written is about 6.4×10^9 people. Estimate an average mass of a person to be about 50 kg, which corresponds to a weight of about 110 lbs.

Solve: The total mass of all the people is about $(50 \text{ kg/person})(6.4\times10^9 \text{ persons}) = 3\times10^{11} \text{ kg}$

1.25. Set Up: Estimate the number of pages and the number of words per page: There are approximately a thousand pages, and each page has between 500 and 1000 words (counting captions and the smaller print, such as the end-of-chapter exercises and problems).

Solve: An estimate for the number of words is about 10^6.

Reflect: We can expect that this estimate is accurate to within a factor of 10.

© Copyright 2012 Pearson Education, Inc. All rights reserved. This material is protected under all copyright laws as they currently exist. No portion of this material may be reproduced, in any form or by any means, without permission in writing from the publisher.

1.26. Set Up: Assume that the density of a cell is $1000\ \text{kg/m}^3$, the same as for water. Also assume a mass of 70 kg (a weight of about 150 lbs) for a typical person. The volume of a sphere is $V = \frac{4}{3}\pi r^3$.

Solve: The volume is: $V = \frac{4}{3}\pi r^3 = \frac{4}{3}\pi(1.0\times10^{-6}\ \text{m})^3 = 4.2\times10^{-18}\ \text{m}^3$. The mass of a cell is:

$$\text{mass} = (\text{density})(\text{volume}) = (1000\ \text{kg/m}^3)(4.2\times10^{-18}\ \text{m}^3) = 4\times10^{-15}\ \text{kg}$$

The number of cells in the typical person is then $(70\ \text{kg})/(4\times10^{-15}\ \text{kg/cell}) = 2\times10^{16}$ cells.

***1.27. Set Up:** Estimate that we blink 10 times per minute and a typical lifetime is 80 years. Convert this into blinks per lifetime using $1\ \text{y} = 365\ \text{days}$, $1\ \text{day} = 24\ \text{h}$, $1\ \text{h} = 60\ \text{min}$.

Solve: The number of blinks is $(10\ \text{per min})\left(\frac{60\ \text{min}}{1\ \text{h}}\right)\left(\frac{24\ \text{h}}{1\ \text{day}}\right)\left(\frac{365\ \text{days}}{1\ \text{y}}\right)(80\ \text{y/lifetime}) = 4\times10^8$

Reflect: Our estimate of the number of blinks per minute can be off by a factor of two but our calculation is surely accurate to a power of 10.

1.28. Set Up: Estimate the diameter of a drop to be $d = 2$ mm. The volume of a spherical drop is $V = \frac{4}{3}\pi r^3 = \frac{1}{6}\pi d^3$ and $10^3\ \text{cm}^3 = 1\ \text{L}$.

Solve: $V = \frac{1}{6}\pi(0.2\ \text{cm})^3 = 4\times10^{-3}\ \text{cm}^3$. The number of drops in 1.0 L is $\dfrac{1000\ \text{cm}^3}{4\times10^{-3}\ \text{cm}^3} = 2\times10^5$

Reflect: Since $V \propto d^3$, if our estimate of the diameter of a drop is off by a factor of 2 then our estimate of the number of drops is off by a factor of 8.

1.29. Set Up: Estimate the thickness of a dollar bill by measuring a short stack, say ten, and dividing the measurement by the total number of bills. I obtain a thickness of roughly 1 mm. From Appendix F, the distance from the earth to the moon is 3.8×10^8 m. The number of bills is simply this distance divided by the thickness of one bill.

Solve: $N_{\text{bills}} = \left(\dfrac{3.8\times10^8\ \text{m}}{0.1\ \text{mm/bill}}\right)\left(\dfrac{10^3\ \text{mm}}{1\ \text{m}}\right) = 3.8\times10^{12}\ \text{bills} \approx 4\times10^{12}\ \text{bills}$

Reflect: This answer represents 4 trillion dollars! The cost of a single space shuttle mission in 2005 was significantly less—roughly 1 billion dollars.

1.30. Set Up: For part (a), estimate that a person takes 12 breaths per minute. In part (b), use the relation for the volume of a sphere, $V = \frac{4}{3}\pi r^3$, to calculate the radius required as $r = [3V/(4\pi)]^{1/3}$.

Solve: (a) The estimated number of breaths in two weeks equals:

$$(12\ \text{breaths/min})\left(\frac{60\ \text{min}}{1\ \text{h}}\right)\left(\frac{24\ \text{h}}{1\ \text{day}}\right)\left(\frac{7\ \text{days}}{1\ \text{week}}\right)(2\ \text{weeks}) = 2.4\times10^5\ \text{breaths}$$

The total amount of air breathed by one person in two weeks is:

$$V = \left(\tfrac{1}{2}\ \text{L/breath}\right)(2.4\times10^5\ \text{breaths})\left(\frac{10^{-3}\ \text{m}^3}{1\ \text{L}}\right) = 1\times10^2\ \text{m}^3$$

(b) For a spherical vehicle, the radius required is:

$$r = \left(\frac{3V}{4\pi}\right)^{1/3} = \left[\frac{3(1\times10^2\ \text{m}^3)}{4\pi}\right]^{1/3} = 3\ \text{m}.$$

The diameter of the space station needs to be about 6 m to contain the air for one person for two weeks.

***1.31. Set Up:** An average middle-aged (40 year-old) adult at rest has a heart rate of roughly 75 beats per minute. To calculate the number of beats in a lifetime, use the current average lifespan of 80 years. The volume of blood pumped during this interval is then the volume per beat multiplied by the total beats.

© Copyright 2012 Pearson Education, Inc. All rights reserved. This material is protected under all copyright laws as they currently exist. No portion of this material may be reproduced, in any form or by any means, without permission in writing from the publisher.

Solve: $N_{\text{beats}} = (75 \text{ beats/min})\left(\frac{60 \text{ min}}{1 \text{ h}}\right)\left(\frac{24 \text{ h}}{1 \text{ day}}\right)\left(\frac{365 \text{ days}}{\text{yr}}\right)\left(\frac{80 \text{ yr}}{\text{lifespan}}\right) = 3\times10^9 \text{ beats/lifespan}$

$$V_{\text{blood}} = (50 \text{ cm}^3/\text{beat})\left(\frac{1 \text{ L}}{1000 \text{ cm}^3}\right)\left(\frac{1 \text{ gal}}{3.788 \text{ L}}\right)\left(\frac{3\times10^9 \text{ beats}}{\text{lifespan}}\right) = 4\times10^7 \text{ gal/lifespan}$$

1.32. Set Up: Estimate that one step is $\frac{1}{3}$ m. Estimate that you walk 100 m in 1 minute. The distance to the Moon is 3.8×10^8 m.

Solve: The time it takes is

$$t = \left(\frac{1 \text{ minute}}{100 \text{ m}}\right)(3.8\times10^8 \text{ m}) = 3.8\times10^6 \text{ minutes},$$

which is about 7 years. The number of steps would be:

$$\frac{3.8\times10^8 \text{ m}}{\frac{1}{3} \text{ m/step}} = 1\times10^9 \text{ steps}.$$

***1.33. Set Up:** The cost would equal the number of dollar bills required; the surface area of the U.S. divided by the surface area of a single dollar bill. By drawing a rectangle on a map of the U.S., the approximate area is 2600 mi by 1300 mi or 3,380,000 mi^2. This estimate is within 10 percent of the actual area, 3,794,083 mi^2. The population is roughly 3.0×10^8 while the area of a dollar bill, as measured with a ruler, is approximately $6\frac{1}{8}$ in. by $2\frac{5}{8}$ in.

Solve: $A_{\text{U.S.}} = (3{,}380{,}000 \text{ mi}^2)[(5280 \text{ ft})/(1 \text{ mi})]^2[(12 \text{ in.})/(1 \text{ ft})]^2 = 1.4\times10^{16} \text{ in.}^2$

$$A_{\text{bill}} = (6.125 \text{ in.})(2.625 \text{ in.}) = 16.1 \text{ in.}^2$$

$$\text{Total cost} = N_{\text{bills}} = A_{\text{U.S.}}/A_{\text{bill}} = (1.4\times10^{16} \text{ in.}^2)/(16.1 \text{ in.}^2/\text{bill}) = 9\times10^{14} \text{ bills}$$

$$\text{Cost per person} = (9\times10^{14} \text{ dollars})/(3.0\times10^8 \text{ persons}) = 3\times10^6 \text{ dollars/person}$$

Reflect: The actual cost would be somewhat larger, because the land isn't flat.

1.34.

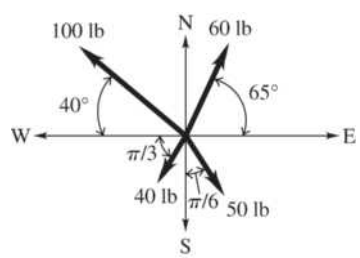

Set Up: Convert the radian values to degrees as:

$$\frac{\pi}{3} \text{ rad} = 60^\circ; \text{ and } \frac{\pi}{6} \text{ rad} = 30^\circ.$$

Solve: The vectors are shown in the figure below.

***1.35.**

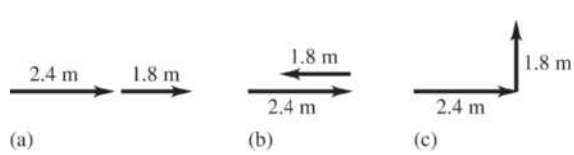

Set Up: The sum with the largest magnitude is when the two displacements are parallel and the sum with the smallest magnitude is when the two displacements are antiparallel.

Solve: The orientations of the displacements that give the desired sum are shown in the figure below.

© Copyright 2012 Pearson Education, Inc. All rights reserved. This material is protected under all copyright laws as they currently exist. No portion of this material may be reproduced, in any form or by any means, without permission in writing from the publisher.

Reflect: The orientations of the two displacements can be chosen such that the sum has any value between 0.6 m and 4.2 m.

1.36. Set Up: The displacement vector is directed from the initial position of the object to the final position.

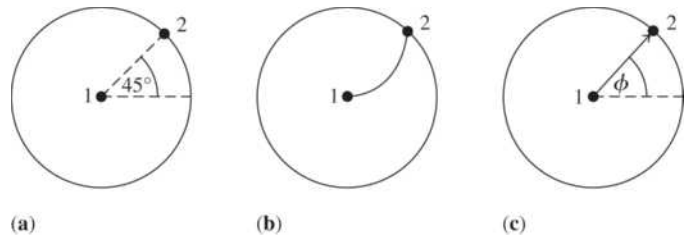

Solve: (a) The initial and final positions of the bug are shown in Figure (a) below. The curved path of the bug is shown in Figure (b) and the bug's displacement vector is shown in Figure (c).

(b) The magnitude of the displacement vector is the length of the line that connects points 1 and 2 and is equal to the radius of the turntable, 6 inches. The direction of the displacement vector is shown in Figure (c) above, with $\phi = 45^\circ$.

1.37.

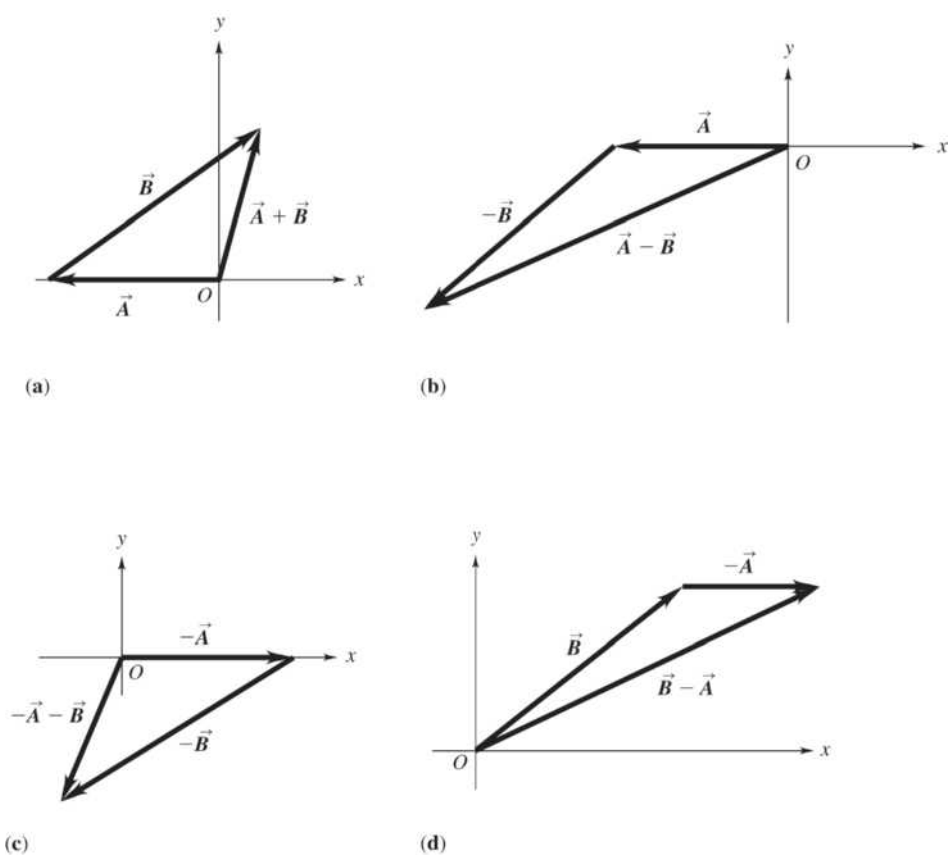

Set Up: Draw the vectors to scale on graph paper, using the tip to tail addition method. For part (a), simply draw $\vec{B}$ so that its tail lies at the tip of $\vec{A}$. Then draw the vector $\vec{R}$ from the tail of $\vec{A}$ to the tip of $\vec{B}$. For (b), add $-\vec{B}$ to $\vec{A}$ by drawing $-\vec{B}$ in the opposite direction to $\vec{B}$. For (c), add $-\vec{A}$ to $-\vec{B}$. For (d), add $-\vec{A}$ to $\vec{B}$.
Solve: The vector sums and differences are shown in the figures below.

© Copyright 2012 Pearson Education, Inc. All rights reserved. This material is protected under all copyright laws as they currently exist. No portion of this material may be reproduced, in any form or by any means, without permission in writing from the publisher.

Reflect: $-\vec{A}-\vec{B}=-(\vec{A}+\vec{B})$ so it has the same magnitude and opposite direction as $\vec{A}+\vec{B}$. Similarly, $\vec{B}-\vec{A}=-(\vec{A}-\vec{B})$ and $\vec{B}-\vec{A}$ and $\vec{A}-\vec{B}$ have equal magnitudes and opposite directions.

1.38. Set Up: The two forces applied by the cables add to give a resultant force that is vertical and has magnitude 2.25 N. Draw the vector addition diagram with the two forces head to tail.

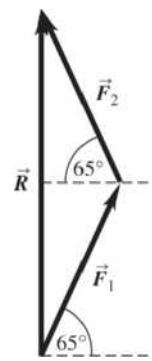

Solve: (a) The vector addition diagram is drawn in the figure below.

(b) Careful measurement of the length of F_1 and F_2 gives $F_1=F_2=1.24$ N.

***1.39. Set Up:** Use components to add the two forces. Take the $+x$-direction to be forward and the $+y$-direction to be upward.
Solve: The second force has components $F_{2x}=F_2\cos 32.4°=433$ N and $F_{2y}=F_2\sin 32.4°=275$ N. The first force has components $F_{1x}=725$ N and $F_{1y}=0$.

$$F_x=F_{1x}+F_{2x}=1158 \text{ N and } F_y=F_{1y}+F_{2y}=275 \text{ N}$$

The resultant force is 1190 N in the direction $13.4°$ above the forward direction.
Reflect: Since the two forces are not in the same direction the magnitude of their vector sum is less than the sum of their magnitudes.

1.40. Set Up: In each case the direction of the vector is specified by the angle θ measured counterclockwise from the $+x$ axis. The components are calculated as: $A_x = A\cos\theta$; $A_y = A\sin\theta$.

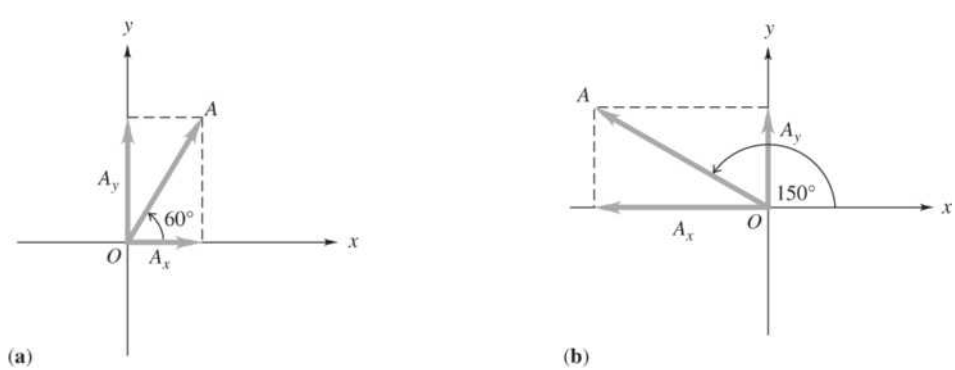

Solve: (a) $A_x=(50.0 \text{ N})(\cos 60°)=+25.0$ N; $A_y=(50.0 \text{ N})(\sin 60°)=+43.3$ N. The sketch of the vector and its components in Figure (a) below shows that both components are positive and that $|A_y|>|A_x|$.

© Copyright 2012 Pearson Education, Inc. All rights reserved. This material is protected under all copyright laws as they currently exist. No portion of this material may be reproduced, in any form or by any means, without permission in writing from the publisher.

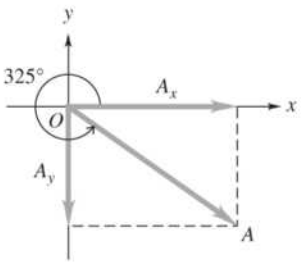

(c)

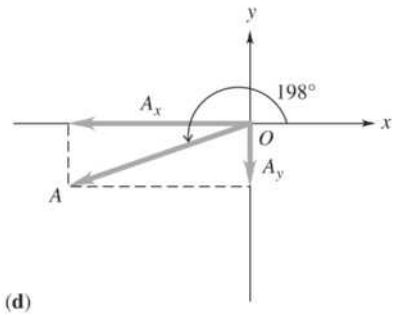

(d)

(b) $\theta = (5\pi/6 \text{ rad})(180^\circ/\pi \text{ rad}) = 150^\circ$; $A_x = (75 \text{ m/s})(\cos 150^\circ) = -65.0$ m/s; $A_y = (75 \text{ m/s})(\sin 150^\circ) = +37.5$ m/s. Figure (b) above shows that A_x is negative, A_y is positive, and $|A_x| > |A_y|$.

(c) $A_x = (254 \text{ lb})(\cos 325^\circ) = 208$ lb; $A_y = (254 \text{ lb})(\sin 325^\circ) = -146$ lb. Figure (c) above shows that A_x is positive, A_y is negative, and $|A_x| > |A_y|$.

(d) $\theta = (1.1\pi \text{ rad})(180^\circ/\pi \text{ rad}) = 198^\circ$; $A_x = (69 \text{ km})(\cos 198^\circ) = -66$ km; $A_y = (69 \text{ km})(\sin 198^\circ) = -21$ km. Figure (d) above shows that both A_x and A_y are negative and $|A_x| > |A_y|$.

***1.41. Set Up:** In each case, create a sketch (see the figure below) showing the components and the resultant to determine the quadrant in which the resultant vector $\vec{A}$ lies. The component vectors add to give the resultant.

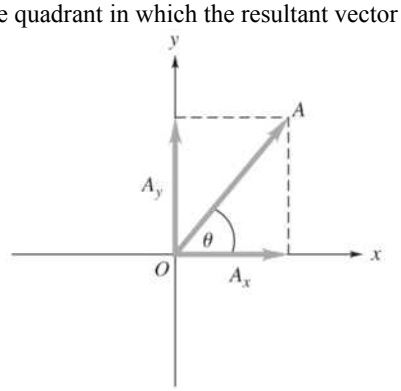

(a)

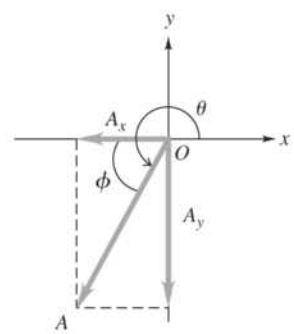

(b)

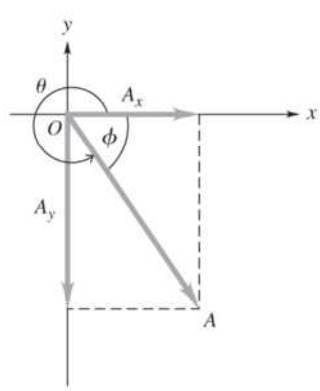

(c)

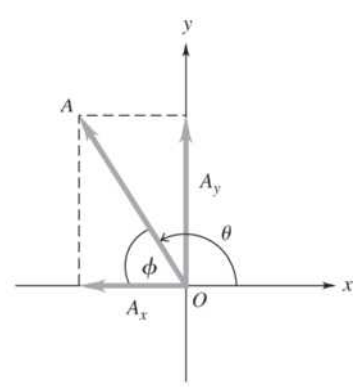

(d)

© Copyright 2012 Pearson Education, Inc. All rights reserved. This material is protected under all copyright laws as they currently exist. No portion of this material may be reproduced, in any form or by any means, without permission in writing from the publisher.

Solve: (a) $A = \sqrt{A_x{}^2 + A_y{}^2} = \sqrt{(4.0\text{ m})^2 + (5.0\text{ m})^2} = 6.4\text{ m};\ \tan\theta = \dfrac{A_y}{A_x} = \dfrac{5.0\text{ m}}{4.0\text{ m}}$ and $\theta = 51^\circ$.

(b) $A = \sqrt{(-3.0\text{ km})^2 + (-6.0\text{ km})^2} = 6.7\text{ km};\ \tan\theta = \dfrac{-6.0\text{ m}}{-3.0\text{ m}}$ and $\theta = 243^\circ$.

(My calculator gives $\phi = 63^\circ$ and $\theta = \phi + 180^\circ$.)

(c) $A = \sqrt{(9.0\text{ m/s})^2 + (-17\text{ m/s})^2} = 19\text{ m/s};\ \tan\theta = \dfrac{-17\text{ m/s}}{9\text{ m/s}}$ and $\theta = 298^\circ$.

(My calculator gives $\phi = -62^\circ$ and $\theta = \phi + 360^\circ$.)

(d) $A = \sqrt{(-8.0\text{ N})^2 + (12\text{ N})^2} = 14\text{ N}.\ \tan\theta = \dfrac{12\text{ N}}{-8.0\text{ N}}$ and $\theta = 124^\circ$.

(My calculator gives $\phi = -56^\circ$ and $\theta = \phi + 180^\circ$.)

Reflect: The signs of the components determine the quadrant in which the resultant lies.

1.42.

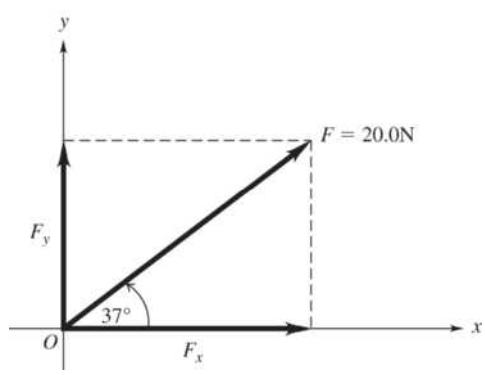

Set Up: Use coordinates for which the $+x$ axis is horizontal and the $+y$ direction is upward. The force $\vec{F}$ and its x and y components are shown in the figure below.

Solve: (a) $F_x = F(\cos 37^\circ) = (20.0\text{ N})(\cos 37^\circ) = 16.0\text{ N}$

(b) $F_y = F\sin 37^\circ = (20.0\text{ N})(\sin 37^\circ) = 12.0\text{ N}$

***1.43.**

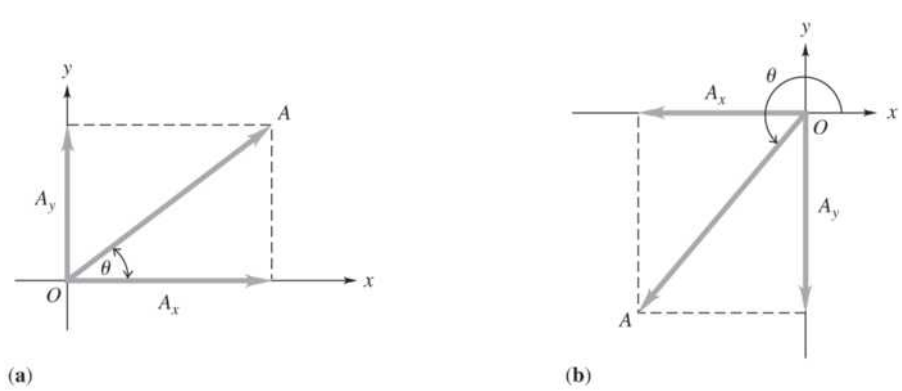

Set Up: In each case, use a sketch (see the figure below) showing the components and the resultant in order to determine the quadrant in which the resultant vector $\vec{A}$ lies. The component vectors add to give the resultant.

© Copyright 2012 Pearson Education, Inc. All rights reserved. This material is protected under all copyright laws as they currently exist. No portion of this material may be reproduced, in any form or by any means, without permission in writing from the publisher.

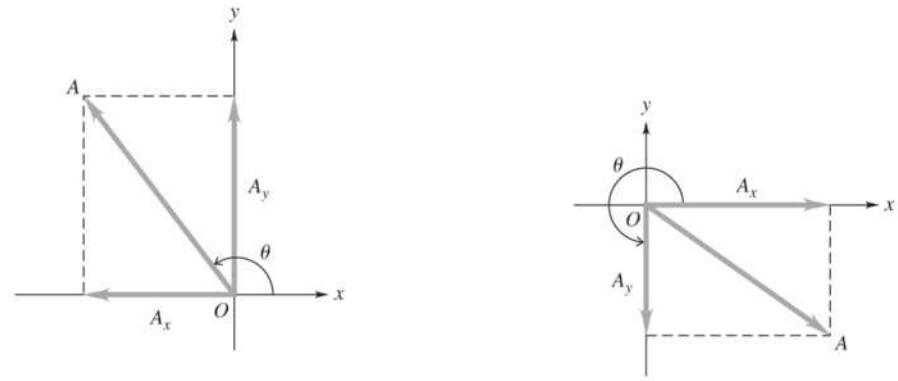

(c) (d)

Solve: (a) $A = \sqrt{A_x^2 + A_y^2} = \sqrt{(8.0\text{ lb})^2 + (6.0\text{ lb})^2} = 10.0\text{ lb}$; $\tan\theta = \dfrac{A_y}{A_x} = \dfrac{6.0\text{ lb}}{8.0\text{ lb}}$ and $\theta = 37^\circ$.

(b) $A = \sqrt{(-24\text{ m/s})^2 + (-31\text{ m/s})^2} = 39\text{ m/s}$; $\tan\theta = \dfrac{-31\text{ m/s}}{-24\text{ m/s}}$ and $\theta = 232^\circ$

(My calculator gives $\phi = 52^\circ$ and $\theta = \phi + 180^\circ$.)

(c) $A = \sqrt{(-1500\text{ km})^2 + (2000\text{ km})^2} = 2500\text{ km}$; $\tan\theta = \dfrac{2000\text{ km}}{-1500\text{ km}}$ and $\theta = 127^\circ$

(My calculator gives $\phi = -53^\circ$ and $\theta = \phi + 180^\circ$.)

(d) $A = \sqrt{(71.3\text{ N})^2 + (-54.7\text{ N})^2} = 89.9\text{ N}$; $\tan\theta = \dfrac{-54.7\text{ N}}{71.3\text{ N}}$ and $\theta = 323^\circ$

(My calculator gives $\phi = -37^\circ$ and $\theta = \phi + 360^\circ$.)

1.44. Set Up: For each vector, use the relations $R_x = R\cos\theta$ and $R_y = R\sin\theta$.

Solve: For vector $\vec{A}$: $A_x = (12.0\text{ m})\cos(90^\circ - 37^\circ) = 7.2\text{ m}$; $A_y = (12.0\text{ m})\sin(90^\circ - 37^\circ) = 9.6\text{ m}$.

For vector $\vec{B}$: $B_x = (15.0\text{ m})\cos(320^\circ) = 11.5\text{ m}$; $B_y = (15.0\text{ m})\sin(320^\circ) = -9.6\text{ m}$. For vector $\vec{C}$:

$C_x = (6.0\text{ m})\cos(240^\circ) = -3.0\text{ m}$; $C_y = (6.0\text{ m})\sin(240^\circ) = -5.2\text{ m}$.

1.45. Set Up: For parts (a) and (c), apply the appropriate signs to the relations $R_x = A_x + B_x$ and $R_y = A_y + B_y$. For (b) and (d), find the magnitude as $R = \sqrt{R_x^2 + R_y^2}$ and the direction as $\theta = \tan^{-1}(R_y/R_x)$.

Solve: (a) $R_x = A_x + B_x = 1.30\text{ cm} + 4.10\text{ cm} = 5.40\text{ cm}$; $R_y = A_y + B_y = 2.25\text{ cm} + (-3.75\text{ cm}) = -1.50\text{ cm}$

(b) $R = \sqrt{R_x^2 + R_y^2} = \sqrt{(5.40\text{ cm})^2 + (-1.50\text{ cm})^2} = 5.60\text{ cm}$; $\theta = \tan^{-1}\left[(-1.50\text{ cm})/(5.40\text{ cm})\right] - 15.5^\circ$. The resultant vector thus makes an angle of 344.5° counterclockwise from the $+x$ axis.

(c) $R_x = B_x + (-A_x) = 4.10\text{ cm} + (-1.30\text{ cm}) = 2.80\text{ cm}$; $R_y = B_y + (-A_y) = -3.75\text{ cm} + (-2.25\text{ cm}) = -6.00\text{ cm}$

(d) $R = \sqrt{(2.80\text{ cm})^2 + (-6.00\text{ cm})^2} = 6.62\text{ cm}$; $\theta = \tan^{-1}[(-6.00\text{ cm})/(2.80\text{ cm})] = -65.0^\circ$. The resultant vector thus makes an angle of 295.0° counterclockwise from the $+x$ axis.

Reflect: Note that $\vec{B} - \vec{A}$ has a larger magnitude than $\vec{B} + \vec{A}$. Vector addition is very different from addition of scalars.

© Copyright 2012 Pearson Education, Inc. All rights reserved. This material is protected under all copyright laws as they currently exist. No portion of this material may be reproduced, in any form or by any means, without permission in writing from the publisher.

1.46.

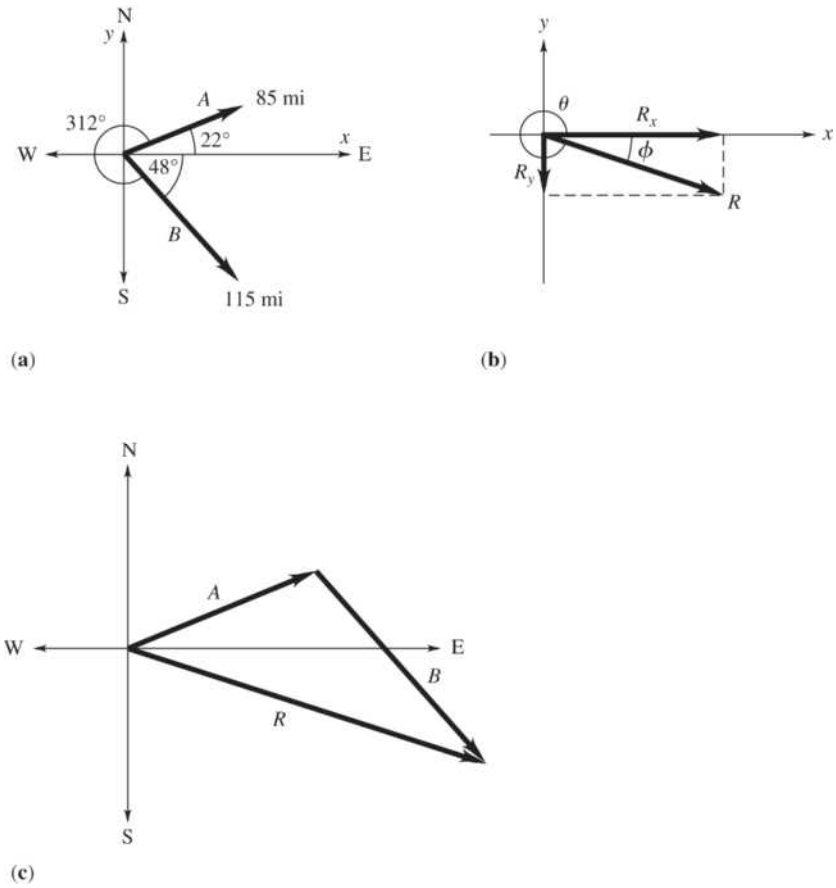

Set Up: Use coordinates where $+x$ is east and $+y$ is north. $\vec{A}$ and $\vec{B}$ are the two given displacements (see the Figure (a) below). Displacement $\vec{B}$ makes an angle of $\theta = 312^\circ$ counterclockwise from the $+x$ axis. Calculate $\vec{R} = \vec{A} + \vec{B}$.

Solve: **(a)** $A_x = A\cos 22^\circ = (85\text{ mi})(\cos 22^\circ) = 78.8\text{ mi}$;

$A_y = A\sin 22^\circ = (85\text{ mi})(\sin 22^\circ) = 31.8\text{ mi}$.

$B_x = B\cos 312^\circ = (115\text{ mi})(\cos 312^\circ) = 77.0\text{ mi}$;

$B_y = B\sin 312^\circ = (115\text{ mi})(\sin 312^\circ) = -85.5\text{ mi}$

$R_x = A_x + B_x = 78.8\text{ mi} + 77.0\text{ mi} = 155.8\text{ mi}$;

$R_y = A_y + B_y = 31.8\text{ mi} + (-85.5\text{ mi}) = -53.7\text{ mi}$

$R = \sqrt{R_x{}^2 + R_y{}^2} = \sqrt{(155.8\text{ mi})^2 + (-53.7\text{ mi})^2} = 165\text{ mi}$; $\tan\theta = \dfrac{-53.7\text{ mi}}{155.8\text{ mi}}$ and $\theta = 341^\circ$;

or $\phi = 19^\circ$ south of east, as shown in Figure (b) above.

(b) The vector addition diagram for $\vec{R} = \vec{A} + \vec{B}$ is given in Figure (c) above. The magnitude and direction of $\vec{R}$ in this diagram agrees with our calculation using components.

© Copyright 2012 Pearson Education, Inc. All rights reserved. This material is protected under all copyright laws as they currently exist. No portion of this material may be reproduced, in any form or by any means, without permission in writing from the publisher.

***1.47. Set Up:** We know that the two force vectors, $\vec{A}$ and $\vec{B}$, have the same magnitude ($A = B$) and form a right angle; thus, the two forces and their resultant form an isosceles right triangle. Use coordinates for which the resultant force is parallel to the +*y*-direction and find the magnitude of *A* and *B* by setting the *y*-component of the resultant equal to 620 N.

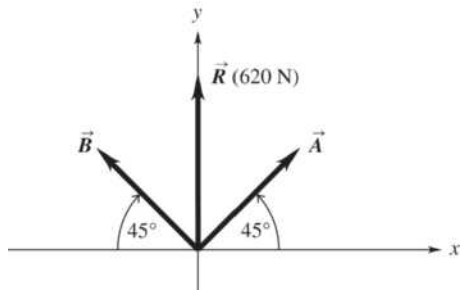

Solve: (a) The two forces and their resultant are shown below.

(b) $R_y = A_y + B_y = A\sin 45^\circ + B\sin 135^\circ = 2A\sin 45^\circ = 620$ N. Thus, $A = \dfrac{620\text{ N}}{2\sin 45^\circ} = 440$ N.

Reflect: Note that $R_x = A_x + B_x = A\cos 45^\circ + B\cos 135^\circ = 0$.

1.48.

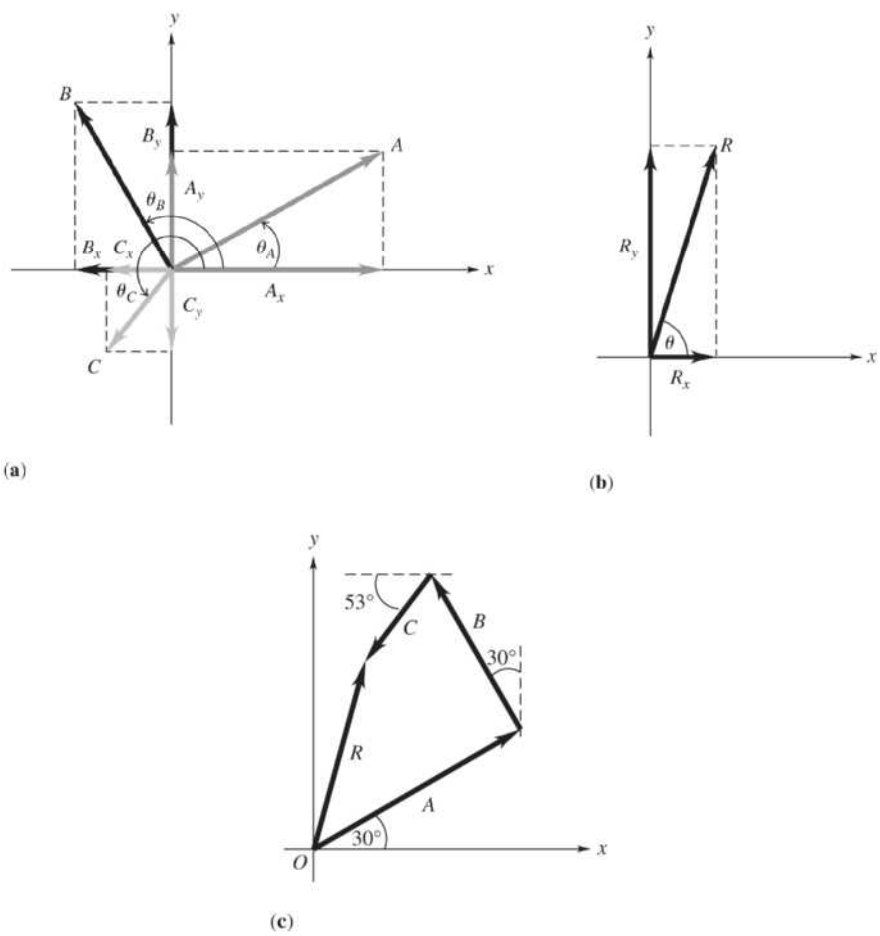

Set Up: The counterclockwise angles each vector makes with the +*x* axis are: $\theta_A = 30^\circ$, $\theta_B = 120^\circ$, and $\theta_C = 233^\circ$. The components of each vector are shown in Figure (a) below.

© Copyright 2012 Pearson Education, Inc. All rights reserved. This material is protected under all copyright laws as they currently exist. No portion of this material may be reproduced, in any form or by any means, without permission in writing from the publisher.

Solve: (a) $A_x = A\cos 30^\circ = 87$ N; $A_y = A\sin 30^\circ = 50$ N; $B_x = B\cos 120^\circ = -40$ N; $B_y = B\sin 120^\circ = 69$ N; $C_x = C\cos 233^\circ = -24$ N; $C_y = C\sin 233^\circ = -32$ N.

(b) $\vec{R} = \vec{A} + \vec{B} + \vec{C}$ is the resultant pull.

$$R_x = A_x + B_x + C_x = 87\text{ N} + (-40\text{ N}) + (-24\text{ N}) = +23\text{ N}$$
$$R_y = A_y + B_y + C_y = 50\text{ N} + 69\text{ N} + (-32\text{ N}) = +87\text{ N}$$

(c) R_x, R_y, and $\vec{R}$ are shown in Figure (b) above.

$$R = \sqrt{R_x^{\,2} + R_y^{\,2}} = 90\text{ N} \text{ and } \tan\theta = \frac{87\text{ N}}{23\text{ N}} \text{ so } \theta = 75^\circ$$

(d) The vector addition diagram is given in Figure (c) above. Careful measurement gives an $\vec{R}$ value that agrees with our results using components.

***1.49. Set Up:** Use coordinates for which $+x$ is east and $+y$ is north. Each of the professor's displacement vectors make an angle of 0º or 180º with one of these axes. The components of his total displacement can thus be calculated directly from $R_x = A_x + B_x + C_x$ and $R_y = A_y + B_y + C_y$.

Solve: (a) $R_x = A_x + B_x + C_x = 0 + (-4.75\text{ km}) + 0 = -4.75\text{ km} = 4.75\text{ km west}$; $R_y = A_y + B_y + C_y = 3.25\text{ km} + 0 + (-1.50\text{ km}) = 1.75\text{ km} = 1.75\text{ km north}$; $R = \sqrt{R_x^{\,2} + R_y^{\,2}} = 5.06\text{ km}$; $\theta = \tan^{-1}(R_y/R_x) = \tan^{-1}[(+1.75)/(-4.75)] = -20.2^\circ$; $\phi = 180^\circ - 20.2^\circ = 69.8^\circ$ west of north

(b)

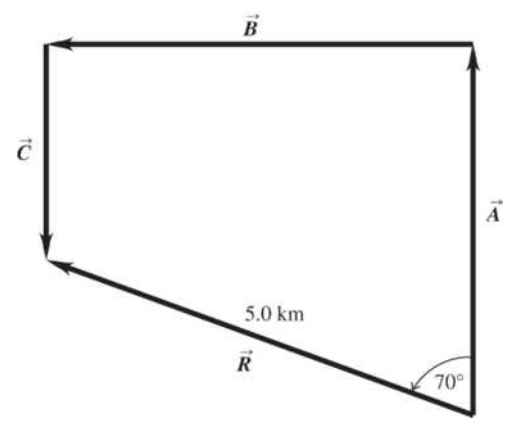

From the scaled sketch in the figure below, the graphical sum agrees with the calculated values.

Reflect: The magnitude of his resultant displacement is very different from the distance he traveled, which is 159.50 km.

1.50.

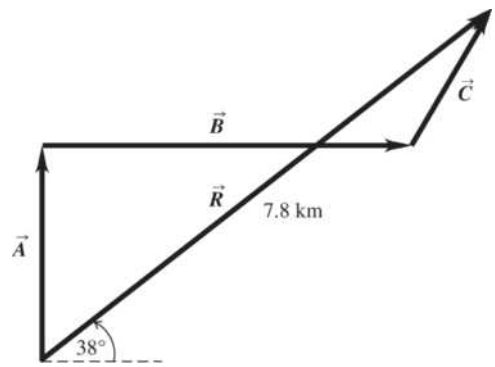

Set Up: Use coordinates for which $+x$ is east and $+y$ is north. The driver's vector displacements are: $\vec{A} = 2.6$ km, 0° of north; $\vec{B} = 4.0$ km, 0° of east; $\vec{C} = 3.1$ km, 45° north of east.

© Copyright 2012 Pearson Education, Inc. All rights reserved. This material is protected under all copyright laws as they currently exist. No portion of this material may be reproduced, in any form or by any means, without permission in writing from the publisher.

Solve: $R_x = A_x + B_x + C_x = 0 + 4.0 \text{ km} + (3.1 \text{ km}) \cos(45^\circ) = 6.2 \text{ km}$;

$R_y = A_y + B_y + C_y = 2.6 \text{ km} + 0 + (3.1 \text{ km})(\sin 45^\circ) = 4.8 \text{ km}$; $R = \sqrt{R_x^{\,2} + R_y^{\,2}} = 7.8 \text{ km}$;

$\theta = \tan^{-1}[(4.8 \text{ km}) / (6.2 \text{ km})] = 38^\circ$; $\vec{R} = 7.8 \text{ km}$, 38º north of east. This result is confirmed by the figure below.

1.51. Set Up: We know that an object of mass 1000 g weighs 2.205 lbs and $16 \text{ oz} = 1 \text{ lb}$.

Solve: $(5.00 \text{ oz})\left(\dfrac{1 \text{ lb}}{16 \text{ oz}}\right)\left(\dfrac{1000 \text{ g}}{2.205 \text{ lb}}\right) = 142 \text{ g}$ and $(5.25 \text{ oz})\left(\dfrac{1 \text{ lb}}{16 \text{ oz}}\right)\left(\dfrac{1000 \text{ g}}{2.205 \text{ lb}}\right) = 149 \text{ g}$

The acceptable limits are 142 g to 149 g.

Reflect: The range in acceptable weight is $\frac{1}{4}$ oz. Since $\frac{1}{4} \text{ oz} = 7 \text{ g}$, the range in mass of 7 g is consistent. As we will see in a later chapter, mass has units of kg or g and is a different physical quantity than weight, which can have units of ounces. But for objects close to the surface of the earth, mass and weight are proportional; we can therefore say that a certain weight is equivalent to a certain mass.

1.52. Set Up: The cookies are roughly cylindrical in shape: the volume of a cylinder with a radius r (or diameter d) and a height h is $V = \pi r^2 h = \dfrac{1}{4}\pi d^2 h$.

Solve: (a) $V = \dfrac{1}{4}\pi(8.50 \text{ cm})^2(0.050 \text{ cm}) = 2.8 \text{ cm}^3$

(b) $\dfrac{d}{h} = \dfrac{8.50 \text{ cm}}{0.050 \text{ cm}} = 1.7 \times 10^2$

Reflect: The accuracy of our answer is limited by the thickness of the cookie, which is only known to two significant figures. Also, the answer to (b) is dimensionless. Why is it better to write the answer to (b) as 1.7×10^2 rather than 170?

***1.53. Set Up:** Estimate 12 breaths per minute. We know $1 \text{ day} = 24 \text{ h}$, $1 \text{ h} = 60 \text{ min}$, and $1000 \text{ L} = 1 \text{ m}^3$.

Solve: (a) $(12 \text{ breaths/min})\left(\dfrac{60 \text{ min}}{1 \text{ h}}\right)\left(\dfrac{24 \text{ h}}{1 \text{ day}}\right) = 17{,}280 \text{ breaths/day}$. The volume of air breathed in one day is

$\left(\frac{1}{2} \text{ L/breath}\right)(17{,}280 \text{ breaths/day}) = 8640 \text{ L} = 8.64 \text{ m}^3$.

The mass of air breathed in one day is the density of air times the volume of air breathed: $m = (1.29 \text{ kg/m}^3)(8.64 \text{ m}^3) =$ 11.1 kg. As 20% of this quantity is oxygen, the mass of oxygen breathed in 1 day is $(0.20)(11.1 \text{ kg}) = 2.2 \text{ kg} = 2200 \text{ g}$.

(b) 8.64 m^3 and $V = l^3$, so $l = V^{1/3} = 2.1 \text{ m}$.

© Copyright 2012 Pearson Education, Inc. All rights reserved. This material is protected under all copyright laws as they currently exist. No portion of this material may be reproduced, in any form or by any means, without permission in writing from the publisher.

Reflect: A person could not survive one day in a closed tank of this size because the exhaled air is breathed back into the tank and thus reduces the percent of oxygen in the air in the tank. That is, a person cannot extract all of the oxygen from the air in an enclosed space.

1.54. Set Up: To determine the number of breaths in the atmosphere we can divide the mass of the atmosphere by the mass of a single breath. The mass of a single breath is equal to the density of air times the volume of a single breath.

Solve: The mass of a single breath is $\left(\frac{1}{3}\text{ L}\right)\left(\frac{10^{-3}\text{ m}^3}{\text{L}}\right)\left(\frac{1.2\text{ kg}}{\text{m}^3}\right)=4\times10^{-4}\text{ kg}$. Thus, the approximate number of breaths in the atmosphere is $(5\times10^{15}\text{ metric tonnes})\left(\frac{1000\text{ kg}}{\text{metric tonne}}\right)\left(\frac{1\text{ breath}}{4\times10^{-4}\text{ kg}}\right)=1\times10^{22}\text{ breaths}$

Since this number is roughly the same as the number of atoms in a single breath, there is a good chance that each breath we take contains at least one molecule that was previously inhaled by any given person.
Reflect: The answer is only accurate to one significant figure—but that is good enough to show a rather surprising result!

***1.55. Set Up:** The volume V of blood pumped during each heartbeat is the total volume of blood in the body divided by the number of heartbeats in 1.0 min. We will need to apply $1\text{ L}=1000\text{ cm}^3$.
Solve: The number of heartbeats in 1.0 min is 75. The volume of blood is thus:

$$V=\frac{5.0\text{ L}}{75\text{ heartbeats}}=6.7\times10^{-2}\text{ L}=67\text{ cm}^3.$$

1.56. Set Up: The x axis is shown to lie along the axis of the bone. Let $F=2.75\text{ N}$ be the magnitude of the force applied by each tendon. The angles that the tendons make with the x axis are 20.0°, 30.0°, 40.0°, 50.0°, and 60.0°.

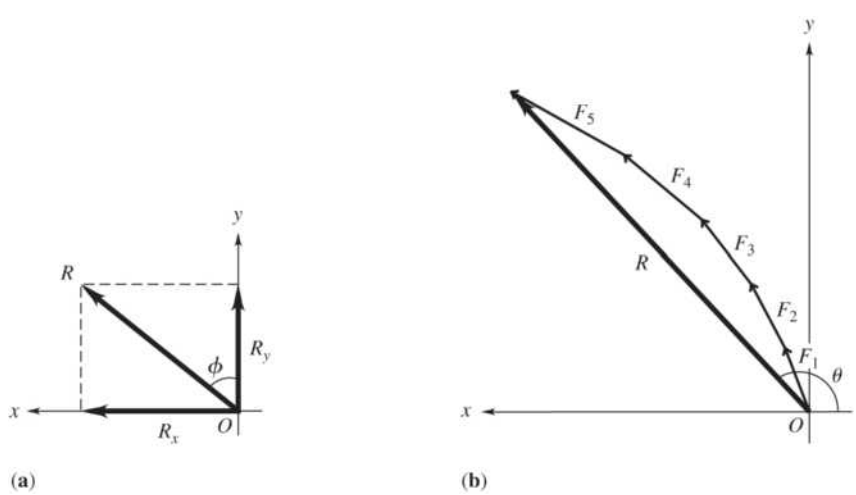

Solve: (a) $R_x=F_{1x}+F_{2x}+F_{3x}+F_{4x}+F_{5x}$

$$R_x=(2.75\text{ N})(\cos 20.0^\circ+\cos 30.0^\circ+\cos 40.0^\circ+\cos 50.0^\circ+\cos 60.0^\circ)=10.2\text{ N}$$

$$R_y=F_{1y}+F_{2y}+F_{3y}+F_{4y}+F_{5y}$$

$$R_y=(2.75\text{ N})(\sin 20.0^\circ+\sin 30.0^\circ+\sin 40.0^\circ+\sin 50.0^\circ+\sin 60.0^\circ)=8.57\text{ N}$$

$$R=\sqrt{R_x^2+R_y^2}=13.3\text{ N};\quad \tan\phi=\frac{8.57\text{ N}}{10.2\text{ N}}\quad\text{so}\quad \phi=40.0^\circ$$

The resultant $\vec{R}$ and its components are shown in Figure (a) below.

© Copyright 2012 Pearson Education, Inc. All rights reserved. This material is protected under all copyright laws as they currently exist. No portion of this material may be reproduced, in any form or by any means, without permission in writing from the publisher.

(b) The vector addition diagram is shown in Figure (b) above. Careful measurements in the diagram give results that agree with what we calculated using components.

1.57. Set Up: Estimate 2 ft per step and 100 steps per minute. Use: 1 mi = 5280 ft.

Solve: (a) The distance is $(2160 \text{ mi})(5280 \text{ ft/mi}) = 1.14\times10^7 \text{ ft}$. The number of steps is calculated as this distance divided by the distance per step:

$$\frac{1.14\times10^7 \text{ ft}}{2 \text{ ft/step}} = 5.7\times10^6 \text{ steps.}$$

(b) The time in minutes is the number of steps required divided by the number of steps per minute

$$\frac{5.7\times10^6 \text{ steps}}{100 \text{ steps/min}} = 5.7\times10^4 \text{ min} = 950 \text{ h.}$$

At 8 h per day it takes about 120 days.

1.58. Set Up: The number of atoms in your body is your mass divided by the mass of one atom. Assume a 70-kg person and that the human body is mostly water. Use the appendix to find the mass of one H_2O molecule (by adding the masses for two hydrogen atoms and one oxygen atom): $18.015 \text{ u}\times1.661\times10^{-27} \text{ kg/u} = 2.992\times10^{-26}$ kg/molecule.

Solve: $(70 \text{ kg})/(2.992\times10^{-26} \text{ kg/molecule}) = 2.34\times10^{27}$ molecules. Each H_2O molecule has 3 atoms, so there are about 6×10^{27} atoms.

Reflect: Assuming carbon to be the most common atom gives 3×10^{27} molecules, which is a result of the same order of magnitude.

***1.59. Set Up:** Estimate the volume of each object. The mass, m, of an object is equal to its density times its volume: the volume of a sphere of radius r is $V = \frac{4}{3}\pi r^3$. The volume of a cylinder of radius r and length l is $V = \pi r^2 l$. The density of water is 1000 kg/m^3.

Solve: (**a**) Estimate the volume as that of a sphere of diameter 10 cm: $V = 5.2\times10^{-4}\text{m}^3$.
$m = (0.98)(1000 \text{ kg/m}^3)(5.2\times10^{-4}\text{m}^3) = 0.5 \text{ kg}$.

(b) Approximate as a sphere of radius $r = 0.25\,\mu\text{m}$ (probably an overestimate): $V = 6.5\times10^{-20}\text{m}^3$. So $m = (0.98)(1000 \text{ kg/m}^3)(6.5\times10^{-20} \text{ m}^3) = 6\times10^{-17} \text{ kg} = 6\times10^{-14} \text{ g}$.

(c) Estimate the volume as that of a cylinder of length 1 cm and radius 3 mm: $V = \pi r^2 l = 2.8\times10^{-7}\text{m}^3$. So $m = (0.98)(1000 \text{ kg/m}^3)(2.8\times10^{-7} \text{ m}^3) = 3\times10^{-4} \text{ kg} = 0.3 \text{ g}$.

Reflect: The mass is directly proportional to the volume.

1.60. Set Up: Assume a weight of 190 lbs, which corresponds to a mass of 86 kg. I estimate the volume V of my body by approximating it as a rectangular solid with dimensions: 67 in.×12 in.×8 in.

Solve: (a) $V = (67 \text{ in.})(12 \text{ in.})(8 \text{ in.}) = (6.4\times10^3 \text{ in.}^3)\left(\frac{10^{-3}\text{ m}^3}{61.02 \text{ in.}^3}\right) = 0.10 \text{ m}^3$

$$\text{average density} = \frac{\text{mass}}{\text{volume}} = \frac{86 \text{ kg}}{0.10 \text{ m}^3} = 860 \text{ kg/m}^3$$

(b) According to this estimate, my average density is somewhat less than the density of water. This is sensible; I know I float in water because my body contains air cavities.

***1.61.**

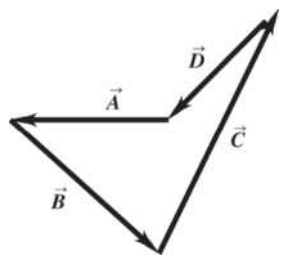

Set Up: Use coordinates for which $+x$ is east and $+y$ is north. The spelunker's vector displacements are: $\vec{A} = 180$ m, 0º of west; $\vec{B} = 210$ m, 45º east of south; $\vec{C} = 280$ m, 30º east of north; and the unknown displacement $\vec{D}$. The vector sum of these four displacements is zero.

© Copyright 2012 Pearson Education, Inc. All rights reserved. This material is protected under all copyright laws as they currently exist. No portion of this material may be reproduced, in any form or by any means, without permission in writing from the publisher.

Solve: $A_x + B_x + C_x + D_x = -180 \text{ m} + (210 \text{ m})(\sin 45^\circ) + (280 \text{ m})(\sin 30^\circ) + D_x = 0$ and $D_x = -108$ m.

$A_y + B_y + C_y + D_y = (-210 \text{ m})(\cos 45^\circ) + (280 \text{ m})(\cos 30^\circ) + D_y = 0$ and $D_y = -94$ m.

$$D = \sqrt{D_x{}^2 + D_y{}^2} = 143 \text{ m};\ \theta = \tan^{-1}[(-94 \text{ m})/(-108)] = 41^\circ;\ \vec{\boldsymbol{D}} = 143 \text{ m},\ 41^\circ \text{ south of west.}$$

This result is confirmed by the figure below.

Reflect: We always add vectors by separately adding their x and y components.

1.62.

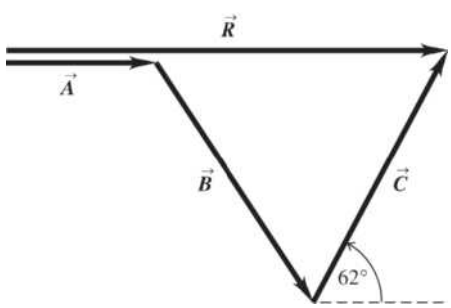

Set Up: Use coordinates for which $+x$ is east and $+y$ is north. The vector displacements are: $\vec{A} = 2.00$ km, 0º of east; $\vec{B} = 3.50$ m, 45º south of east; and $\vec{R} = 5.80$ m, 0º east

Solve: $C_x = R_x - A_x - B_x = 5.80 \text{ km} - (2.00 \text{ km}) - (3.50 \text{ km})(\cos 45^\circ) = 1.33$ km; $C_y = R_y - A_y - B_y = 0 \text{ km} - 0 \text{ km} - (-3.50 \text{ km})(\sin 45^\circ) = 2.47$ km;

$$C = \sqrt{(1.33 \text{ km})^2 + (2.47 \text{ km})^2} = 2.81 \text{ km};\ \theta = \tan^{-1}[(2.47 \text{ km})/(1.33 \text{ km})] = 61.7^\circ \text{ north of east.}$$

The vector addition diagram in the figure below shows good qualitative agreement with these values.

1.63. Set Up: Use coordinates having a horizontal $+x$ axis and an upward $+y$ axis. Then $R_x = 5.60$ N.

Solve: $A_x + B_x = R_x$ and $A \cos 32^\circ + B \sin 32^\circ = R_x$. Since $A = B$, $2A \cos 32^\circ = R_x$ and $A = R_x/[(2)(\cos 32^\circ)] = 3.30$ N.

1.64. Set Up: The four displacements return her to her starting point, so $\vec{\boldsymbol{D}} = -(\vec{\boldsymbol{A}} + \vec{\boldsymbol{B}} + \vec{\boldsymbol{C}})$, where $\vec{\boldsymbol{A}}$, $\vec{\boldsymbol{B}}$, and $\vec{\boldsymbol{C}}$ are in the three given displacements and $\vec{\boldsymbol{D}}$ is the displacement for her return. Let $+x$ be east and $+y$ be north.

Solve: (**a**) $D_x = -[(147 \text{ km})\sin 85^\circ + (106 \text{ km})\sin 167^\circ + (166 \text{ km})\sin 235^\circ] = -34.3$ km.

$D_y = -[(147 \text{ km})\cos 85^\circ + (106 \text{ km})\cos 167^\circ + (166 \text{ km})\cos 235^\circ] = +185.7$ km.

$D = \sqrt{(-34.3 \text{ km})^2 + (185.7 \text{ km})^2} = 189$ km.

© Copyright 2012 Pearson Education, Inc. All rights reserved. This material is protected under all copyright laws as they currently exist. No portion of this material may be reproduced, in any form or by any means, without permission in writing from the publisher.

(b) The direction relative to north is $\phi = \arctan\left(\frac{34.3 \text{ km}}{185.7 \text{ km}}\right) = 10.5°$. Since $D_x < 0$ and $D_y > 0$, the direction of $\vec{D}$ is 10.5° west of north.
Reflect: The four displacements add to zero.

***1.65.**

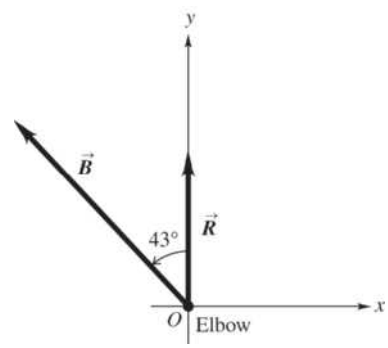

Set Up: Referring to the vector diagram in the figure below, the resultant weight of the forearm and the weight, $\vec{R}$, is 132.5 N upward while the biceps' force, $\vec{B}$, acts at 43º from the $+y$ axis. The force of the elbow is thus found as $\vec{E} = \vec{R} - \vec{B}$.

Solve: The components are: $E_x = R_x - B_x = 0 - (-232 \text{ N})(\sin 43^\circ) = 158 \text{ N}$;
$E_y = R_y - B_y = 132.5 \text{ N} - (232 \text{ N})(\cos 43^\circ) = -37 \text{ N}$. The elbow force is thus

$$E = \sqrt{(158 \text{ N})^2 + (-37 \text{ N})^2} = 162 \text{ N}$$

and acts at $\theta = \tan^{-1}[(-37)/158] = -13^\circ$ or 13º below the horizontal.
Reflect: The force exerted by the elbow is larger than the total weight of the arm and the object it is carrying.

1.66. Set Up: Approximate the mass of an atom by the mass m_p of a proton, where $m_p = 1.67 \times 10^{-27}$ kg. The mass of the sun is 1.99×10^{30} kg.
Solve: **(a)** 10^{100} represents the numeral "1" followed by one hundred zeroes.
(b) The number of atoms in the sun is about $\frac{1.99 \times 10^{30} \text{ kg}}{1.67 \times 10^{-27} \text{ kg}} = 1 \times 10^{57}$ atoms.

$$1 \times 10^{57}\left(\frac{1 \text{ googol}}{10^{100}}\right) = 1 \times 10^{-43} \text{ googol}$$

(c) $1.0 \times 10^{1....0}$, where 1....0 is the numeral "1" followed by one hundred zeroes. In standard notation, a googolplex is "1" followed by a googol of zeroes.

Solutions to Passage Problems

***1.67. Set Up:** The total volume is equal to the number of alveoli times the average volume of a single alveolus. Note that $1\,\mu\text{m} = 10^{-6}$ m and $1 \text{ m}^3 = 10^3$ L.

Solve: $(480 \times 10^6 \text{ alveoli})\left(\frac{4.2 \times 10^6\ \mu\text{m}^3}{\text{alveolus}}\right)\left(\frac{10^{-6} \text{ m}}{1\,\mu\text{m}}\right)^3\left(\frac{10^3 \text{ L}}{1 \text{ m}^3}\right) = 2.0 \text{ L}$. The correct answer is C.

© Copyright 2012 Pearson Education, Inc. All rights reserved. This material is protected under all copyright laws as they currently exist. No portion of this material may be reproduced, in any form or by any means, without permission in writing from the publisher.

College Physics 9th Edition Young Solutions Manual
Full Download: https://alibabadownload.com/product/college-physics-9th-edition-young-solutions-manual/

1.68. Set Up: The volume of a sphere is $V = \frac{4}{3}\pi r^3$. Note that $1\,\mu\text{m} = 10^{-6}\text{ m} = 10^{-3}\text{ mm}$.

Solve: Solve for r to obtain the diameter of a typical alveolus:

$$d = 2r = 2\left(\frac{3V}{4\pi}\right)^{1/3} = 2\left(\frac{3(4.2\times10^6\ \mu\text{m}^3)}{4\pi}\right)^{1/3}\left(\frac{10^{-3}\text{ mm}}{1\,\mu\text{m}}\right) = 0.20\text{ mm}.$$

The correct answer is A.

***1.69. Set Up:** The graph shows a nearly horizontal line, with no systematic upward or downward trend. Thus, the average volume of the alveoli is not dependent on the total lung volume.

Solve: The total lung volume must be equal to the average volume of the alveoli times the number of alveoli; thus, as the total volume of the lungs increases, the volume of the individual alveoli remains constant and the number of alveoli increases. The correct answer is C.

© Copyright 2012 Pearson Education, Inc. All rights reserved. This material is protected under all copyright laws as they currently exist. No portion of this material may be reproduced, in any form or by any means, without permission in writing from the publisher.

This sample only, Download all chapters at: AlibabaDownload.com